Count and Write

Name:_____ Date:_____

Count how many of vehicles in the box below and fill the tally chart and write the number.

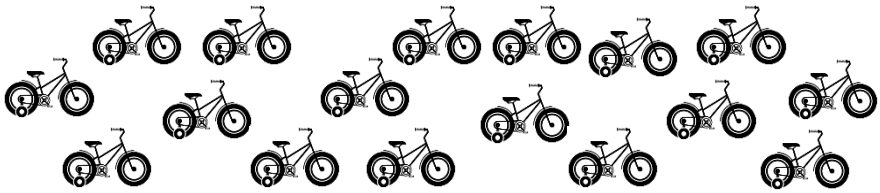		17
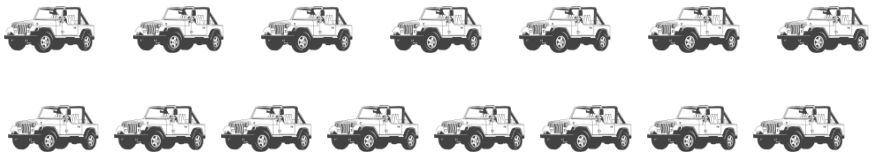		15
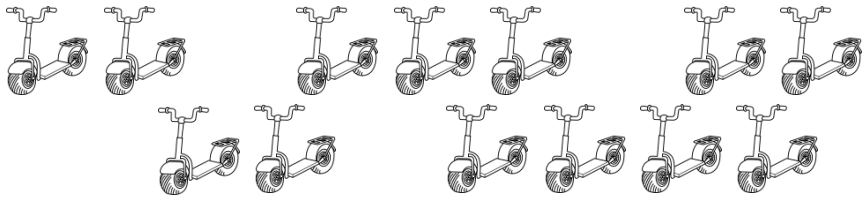		13
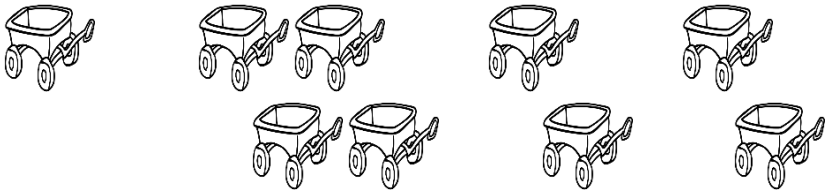		9
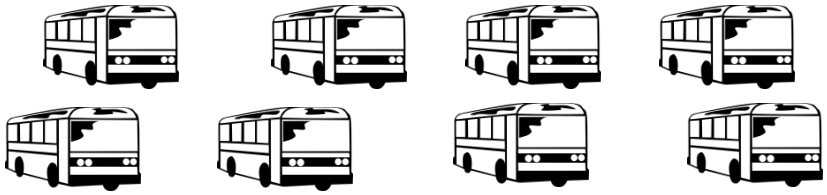		8
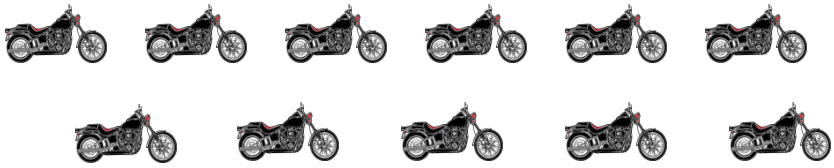		11
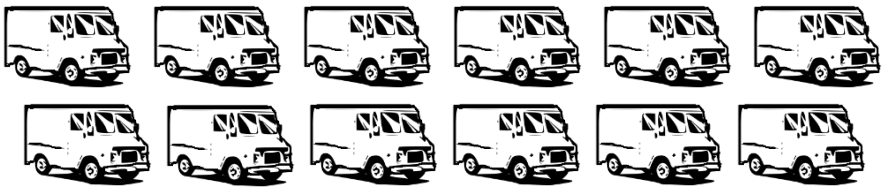		12
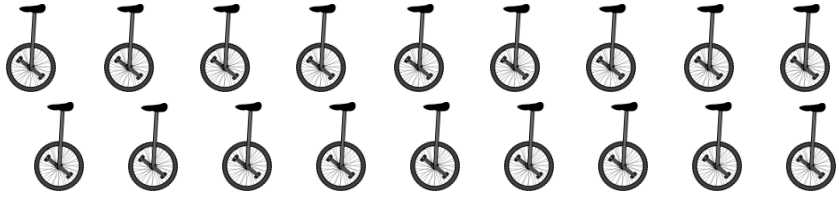		18

Count and Write

Name:_____ Date:_____

Count how many of vehicles in the box below and fill the tally chart and write the number.

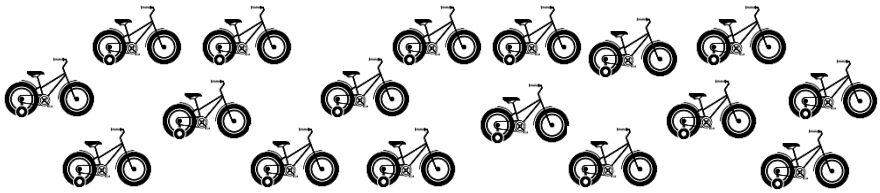	𝍸 𝍸 𝍸 ||	17
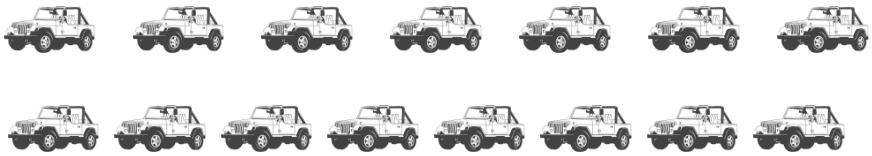	𝍸 𝍸 𝍸	15
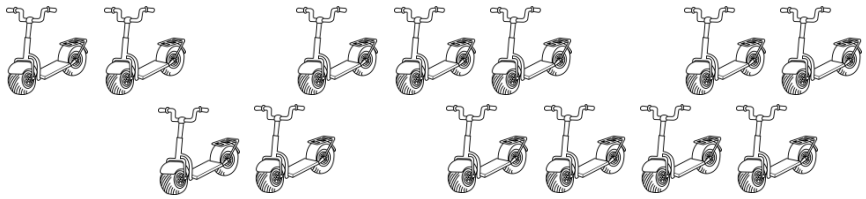	𝍸 𝍸 |||	13
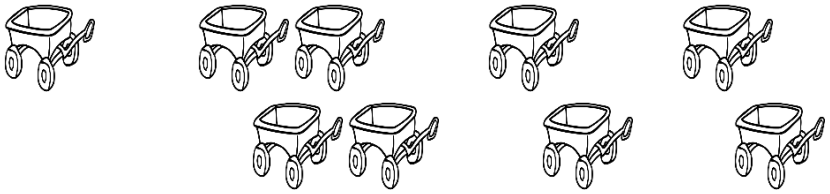	𝍸 ||||	9
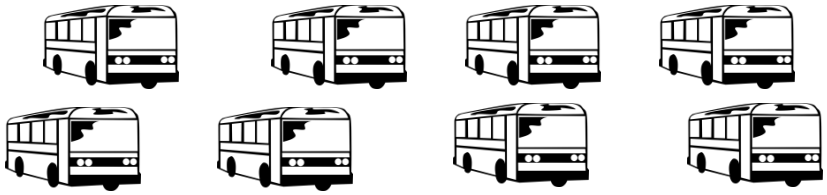	𝍸 |||	8
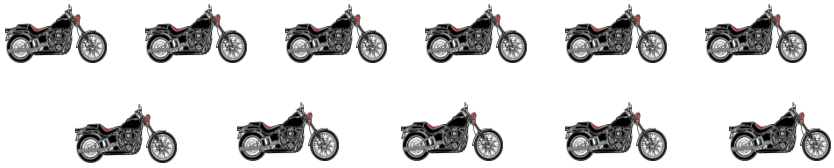	𝍸 𝍸 |	11
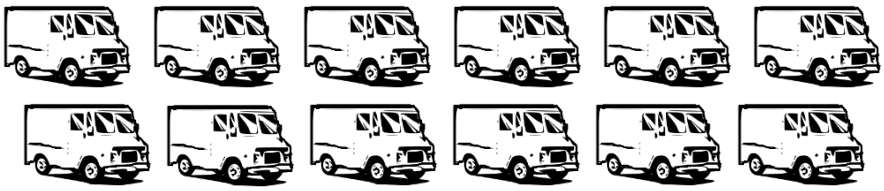	𝍸 𝍸 ||	12
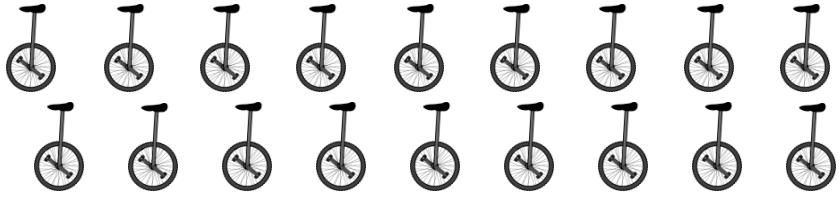	𝍸 𝍸 𝍸 |||	18