# Tally Chart – Flowers

Name:_____ Date:_____

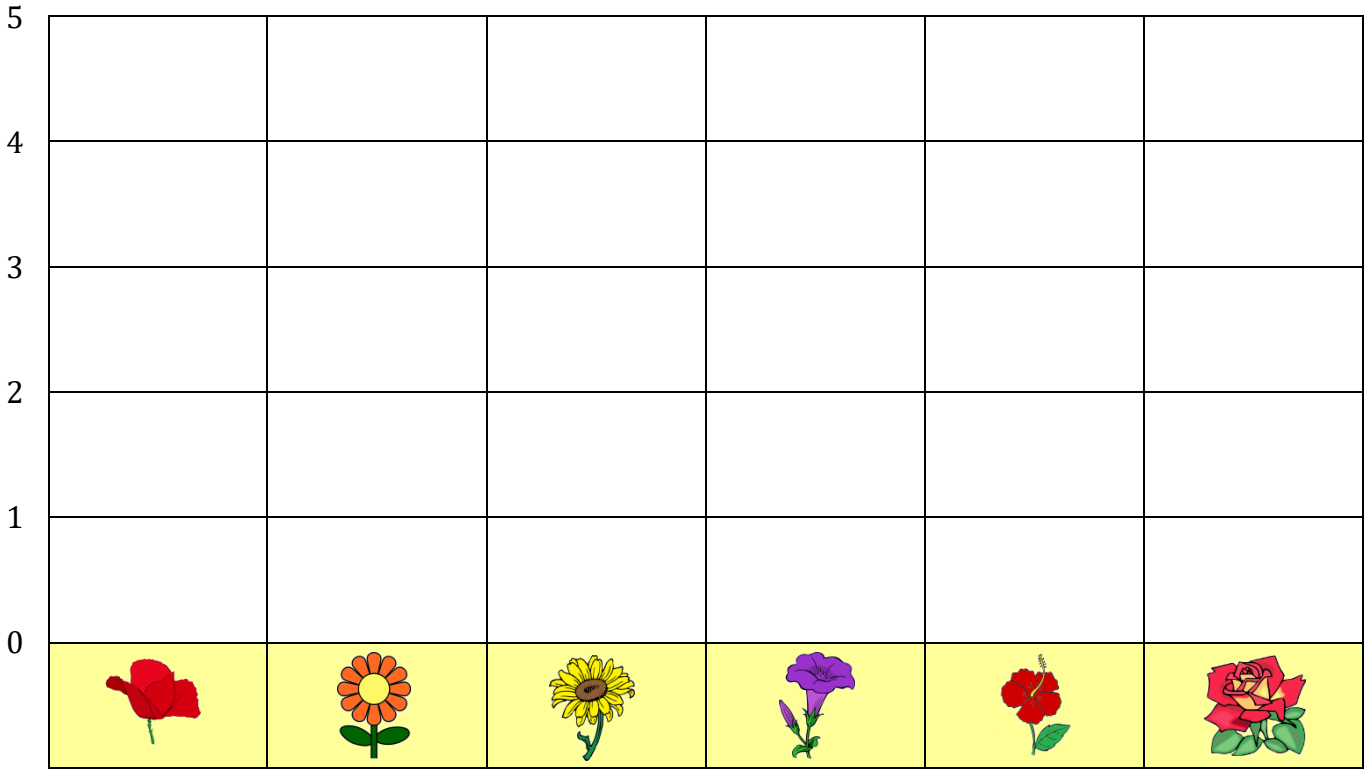

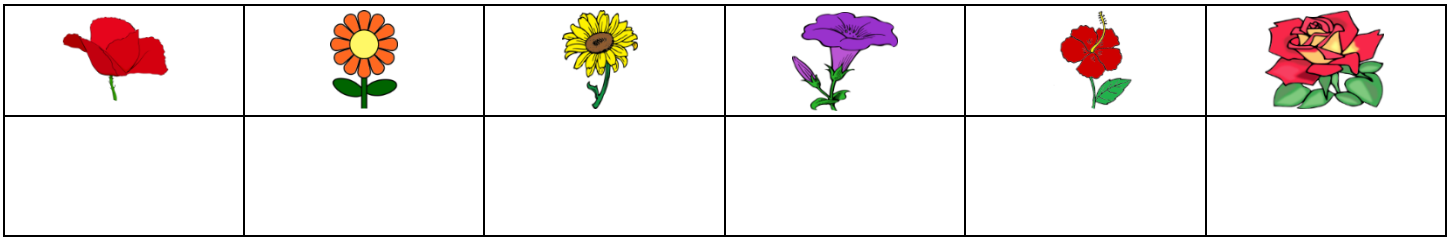

**Cut out each flower and paste it on the graph above the same kind. Based on the graph, make tally chart and answer the questions.**

1) How many 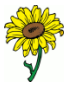 are there? _____

2) How many more 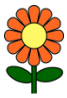 than 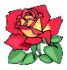 ? _____

3) How many 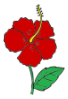 are there? _____

4) Which has the least? 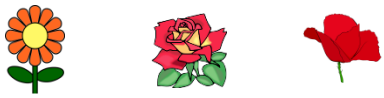

5)

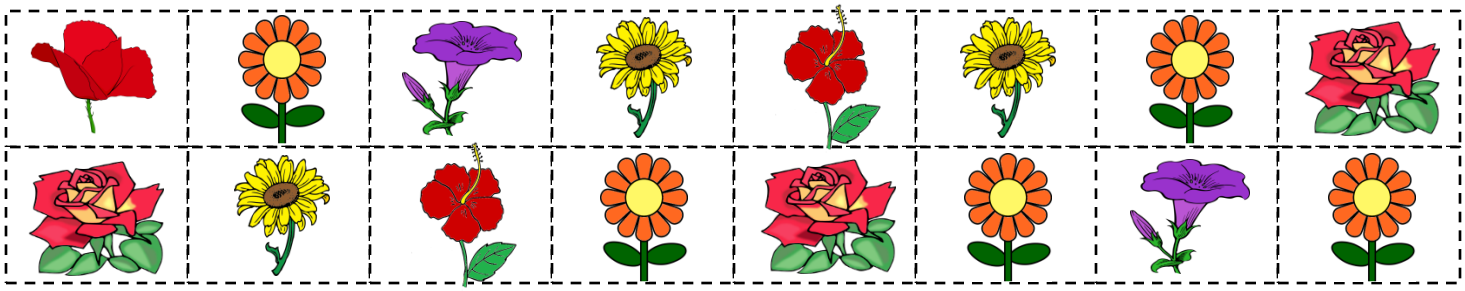

Which two flowers are equal in number? _____

# Tally Chart – Flowers

Name:_____ Date:_____

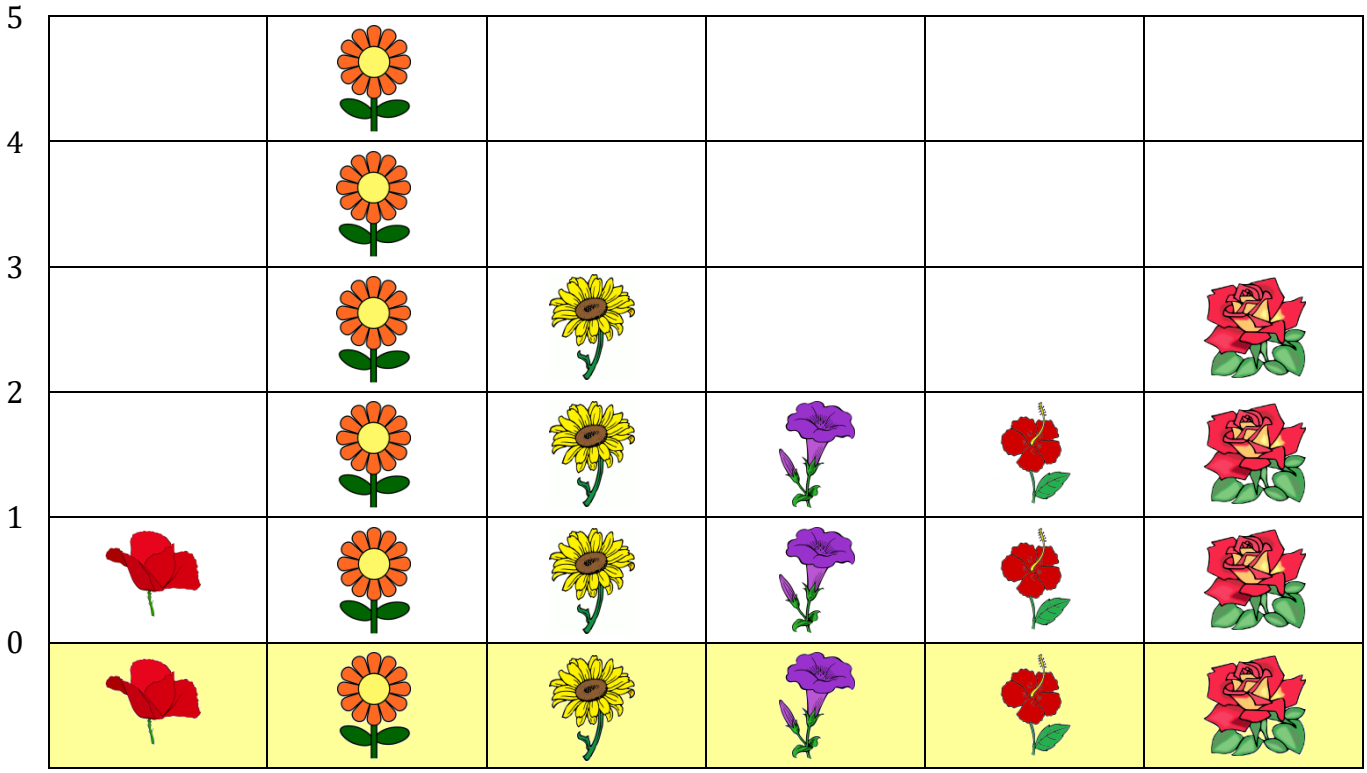

**Cut out each flower and paste it on the graph above the same kind. Based on the graph, make tally chart and answer the questions.**

| 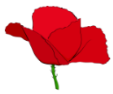 | 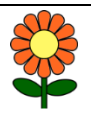 | 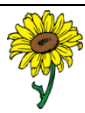 | 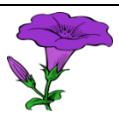 | 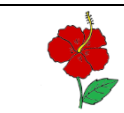 | 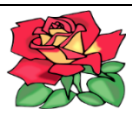 |
|---|---|---|---|---|---|
| \| | ~~\|\|\|\|~~ | \|\|\| | \|\| | \|\| | \|\|\| |

1) How many 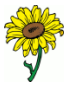 are there? 3

2) How many more 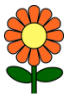 than 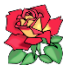 ? 2

3) How many 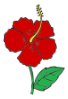 are there? 2

4) Which has the least? 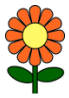 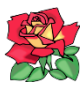 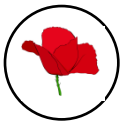

5) Which two flowers are equal in number? Hibiscus and Morning Glory