Tally Chart – Vegetables

Name:_____ Date:_____

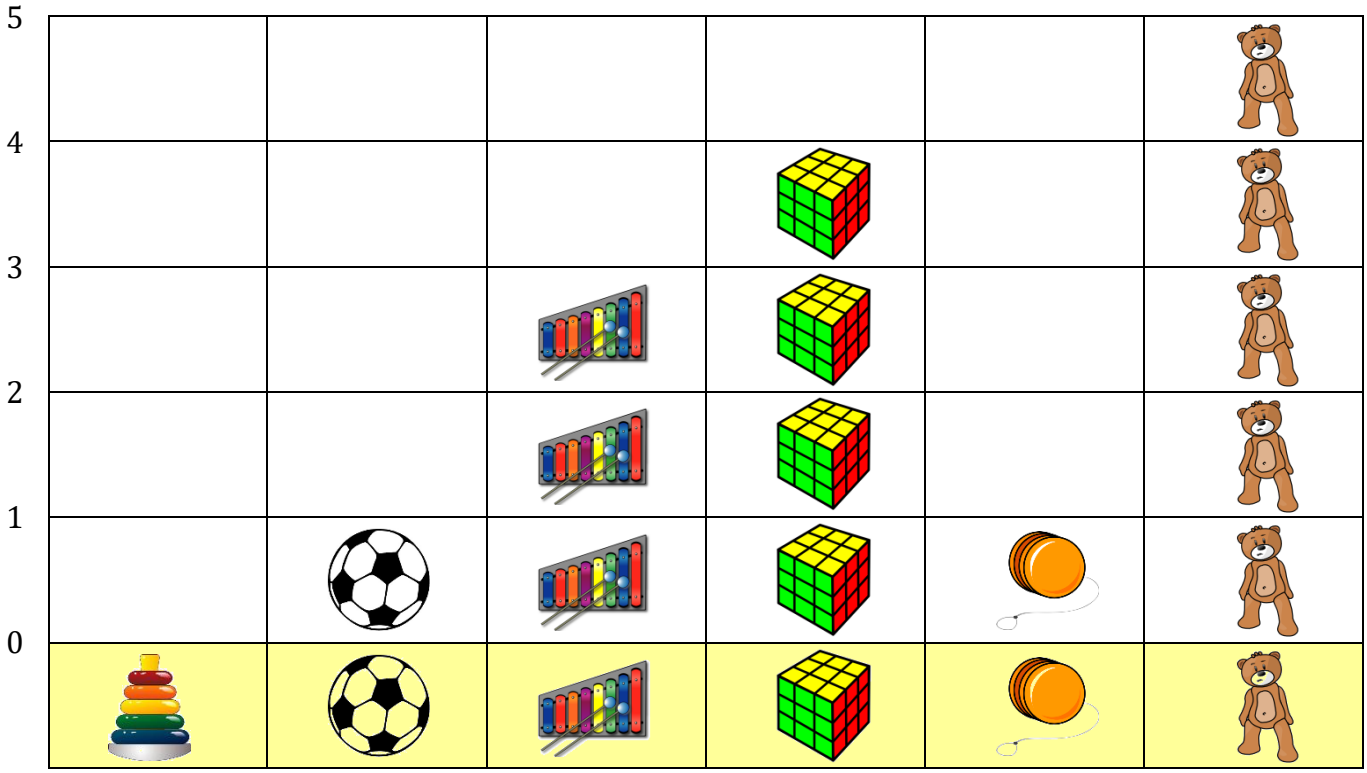

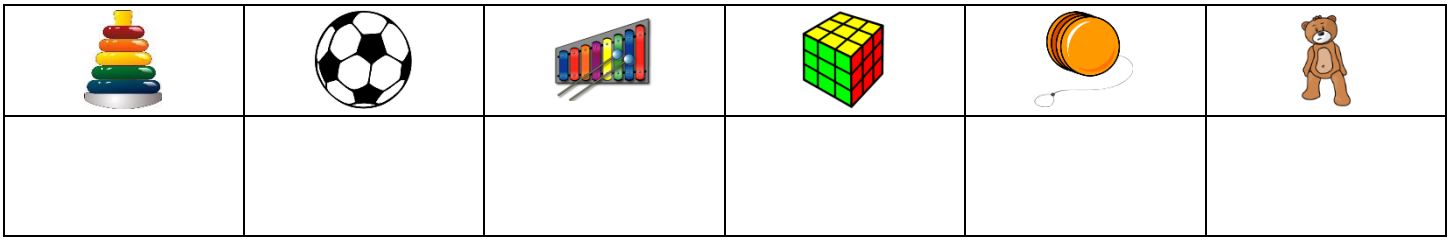

Cut out each toy and paste it on the graph above the same kind. Based on the graph, make tally chart and answer the questions.

1) How many 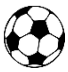 are there? _____

2) How many 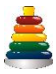 and 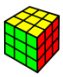 are there in all? _____

3) How many toys were there in all? 12 10 16

4) How many 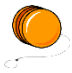 are there? 2 1 3

5)

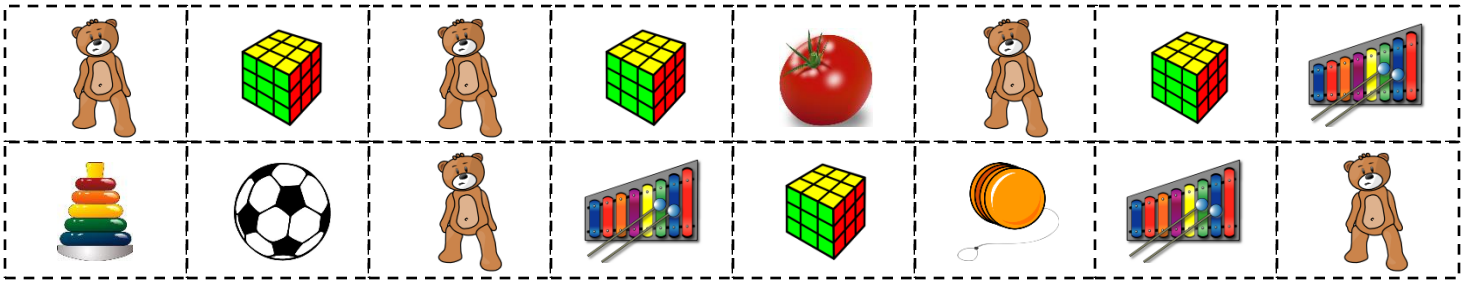

Which toy has more colors? _____

Tally Chart – Vegetables

Name:_____ Date:_____

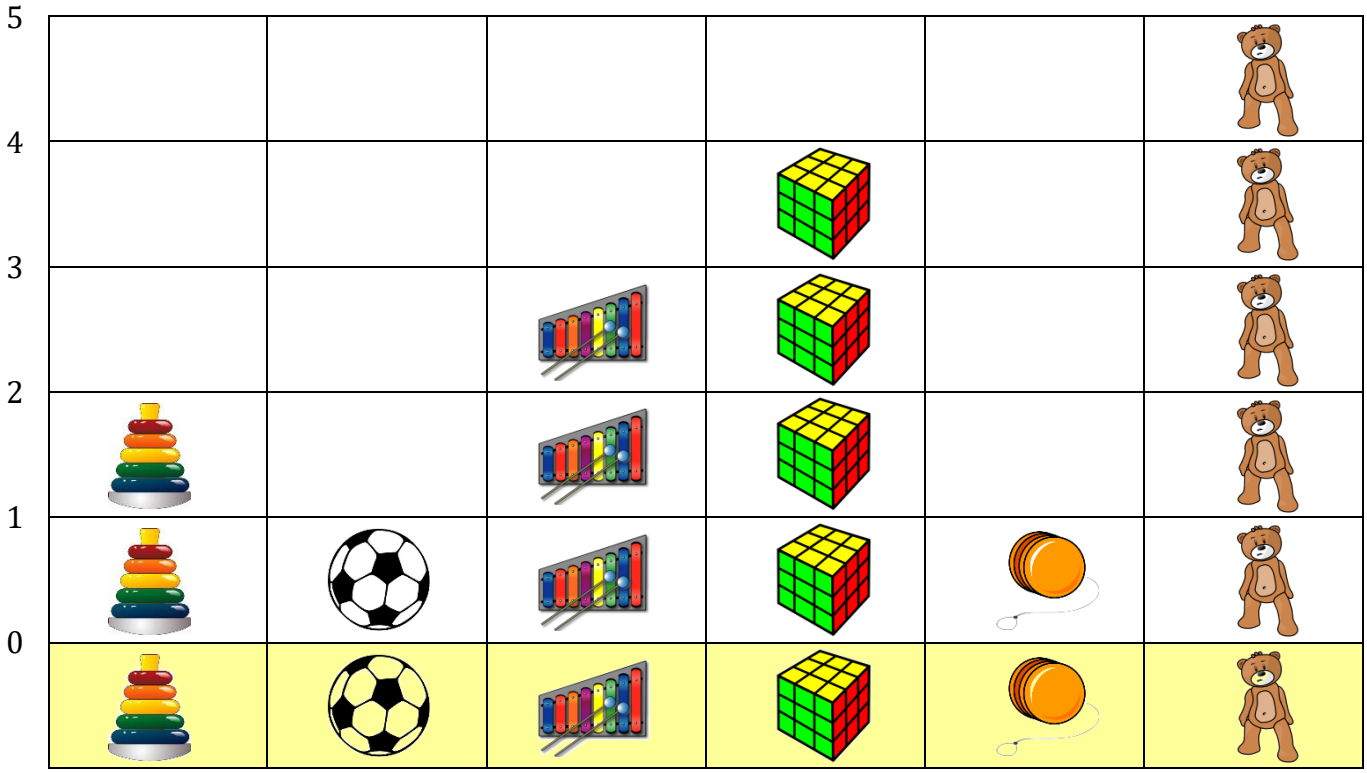

Cut out each toy and paste it on the graph above the same kind. Based on the graph, make tally chart and answer the questions.

1) How many ⚽ are there? 1

2) How many 🧱 and 🎲 are there in all? 6

3) How many toys were there in all? 12 10 (16)

4) How many 🪀 are there? 2 (1) 3

5) Which toy has more colors? Xylophone