Tally Chart

Name:_____ Date:_____

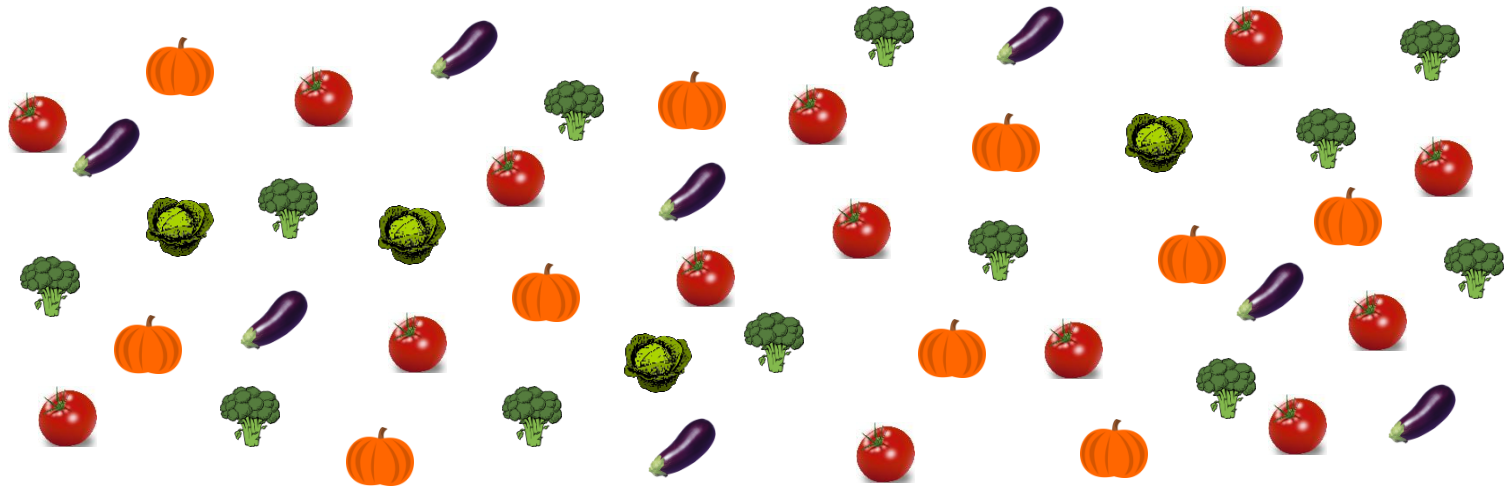

Mr. Benn counted how many of each type of vegetables that grow in the backyard. Make the tally chart and write the number to answer the questions.

Types of vegetables	Tally marks	Numbers
broccoli		
tomato		
eggplant		
cabbage		
pumpkin		

16					
14					
12					
10					
8					
6					
4					
2					

1) How many vegetables were there in all?

_____

2) How many pumpkin and broccoli are there?

_____

3) Which vegetable counts to 14?

_____

4) Name the vegetable that grow less in the Mr. Benn's backyard?

_____

5) If 10 more pumpkins are grown in the backyard then what will be the count of the pumpkins?

_____

Tally Chart

Name:_____ Date:_____

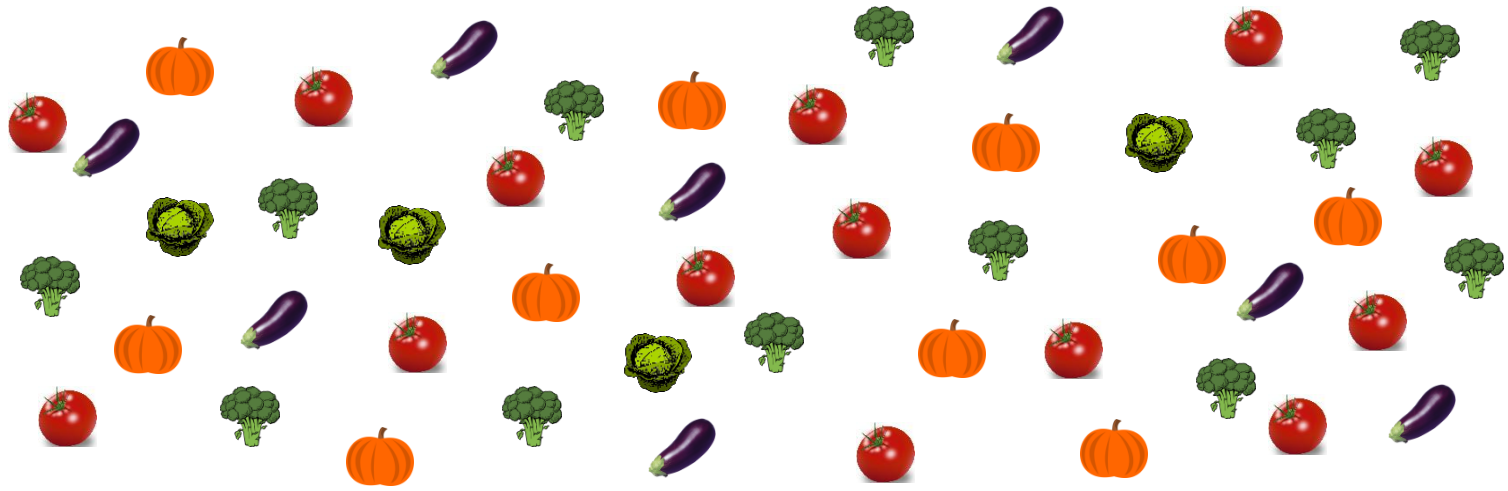

Mr. Benn counted how many of each type of vegetables that grow in the backyard. Make the tally chart and write the number to answer the questions.

Types of vegetables	Tally marks	Numbers
broccoli	𝍸 𝍸 ||	12
tomato	𝍸 𝍸 ||||	14
eggplant	𝍸 |||	8
cabbage	||||	4
pumpkin	𝍸 𝍸	10

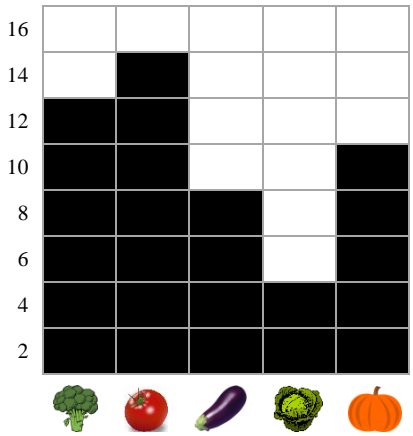

1) How many vegetables were there in all?

48

2) How many pumpkin and broccoli are there?

22

3) Which vegetable counts to 14?

Tomato

4) Name the vegetable that grow less in the Mr. Benn's backyard?

Cabbage

5) If 10 more pumpkins are grown in the backyard then what will be the count of the pumpkins?

20