# Tally Chart – Vegetables

Name:_____ Date:_____

**Cut out each vegetable and paste it on the graph above the same kind. Based on the graph, make tally chart and answer the questions.**

| | | | | | | |
|---|---|---|---|---|---|---|
| 5 | | | | | | |
| 4 | | | | | | |
| 3 | | | | | | |
| 2 | | | | | | |
| 1 | | | | | | |
| 0 | 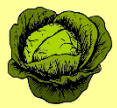 | 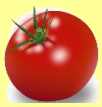 | 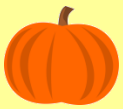 | 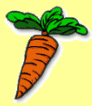 | 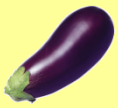 | 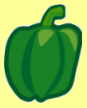 |

| | | | | | |
|---|---|---|---|---|---|
| 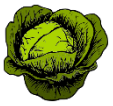 | 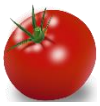 | 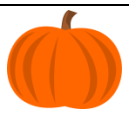 | 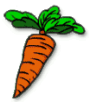 | 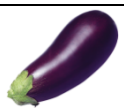 | 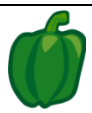 |
| | | | | | |

1) How many 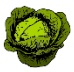 are there? _____

2) How many 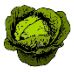 and 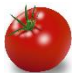 are there? _____

3) How many vegetables were there in all? _____

4) Which has the most? 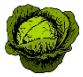 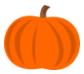 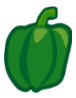

5) Which vegetable is purple in color? _____

| | | | | | | | |
|---|---|---|---|---|---|---|---|
| 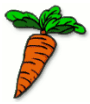 | 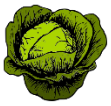 | 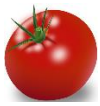 | 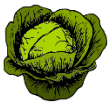 | 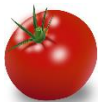 | 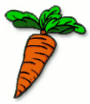 | 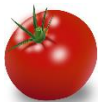 | 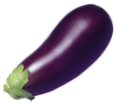 |
| 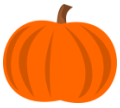 | 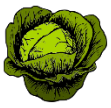 | 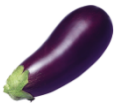 | 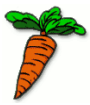 | 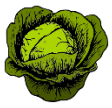 | 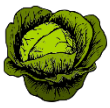 | 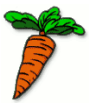 | 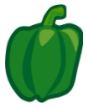 |

# Tally Chart – Vegetables

Name:_____ Date:_____

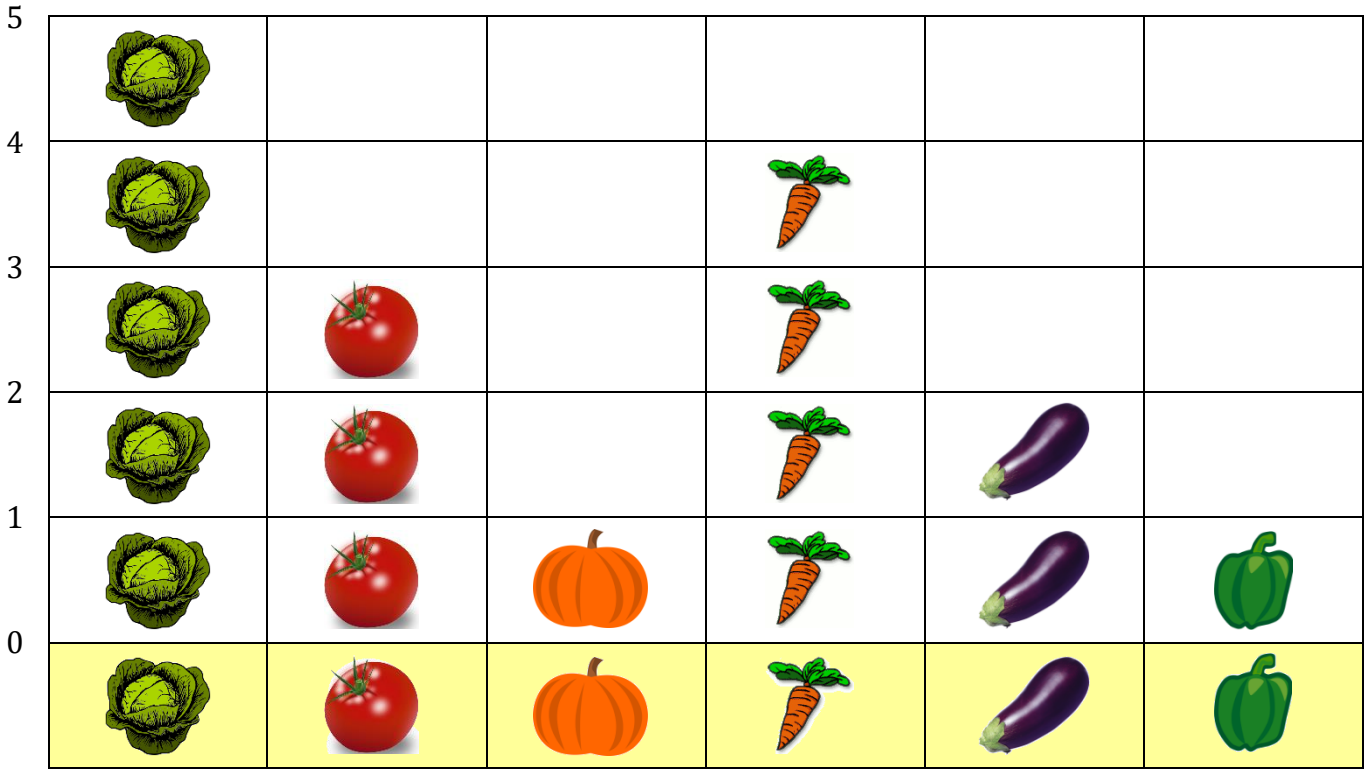

**Cut out each vegetable and paste it on the graph above the same kind. Based on the graph, make tally chart and answer the questions.**

| | | | | | |
|---|---|---|---|---|---|
| 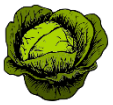 | 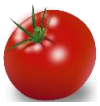 | 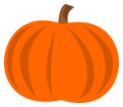 | 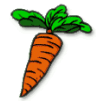 | 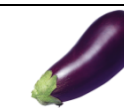 | 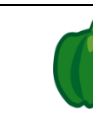 |
| ~~||||~~ | ||| | | |||| | || | |

1) How many 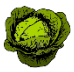 are there? 5

2) How many 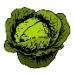 and 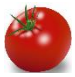 are there? 8

3) How many vegetables were there in all? 16

4) Which has the most? 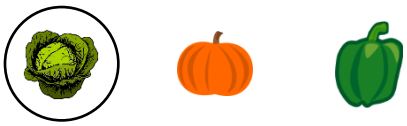

5) Which vegetable is purple in color? Eggplant