# Estimation

Name:_____ Date:_____

| Activity | My Estimate | Actual Time |
|---|---|---|
| To count the chain links. 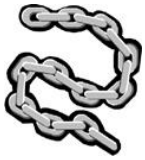 | | |
| To type all the letters in a keyboard. 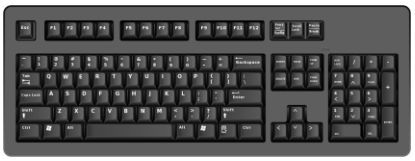 | | |
| To watch a movie in TV. 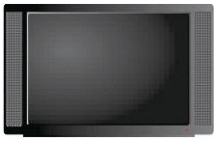 | | |
| To cook a beef. 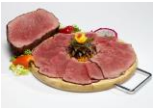 | | |
| To count the number of balloons. 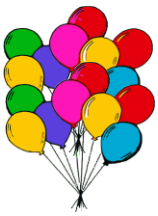 | | |

# Estimation

Name:_____ Date:_____

| Activity | My Estimate | Actual Time |
|---|---|---|
| To count the chain links. 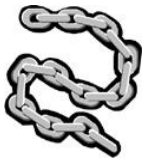 | 50 seconds | 15 seconds |
| To type all the letters in a keyboard. 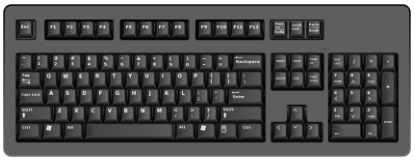 | 3 minutes | 1 minute |
| To watch a movie in TV. 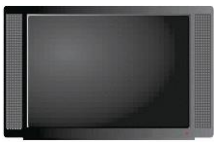 | 4 hours | 3 hours |
| To cook a beef. 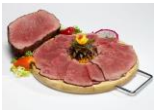 | 45 minutes | 25 minutes |
| To count the number of balloons. 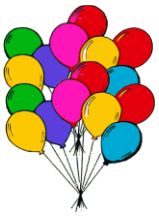 | 30 seconds | 15 seconds |