Name:_____ Date:_____

Estimate

How many images are in the box? Write the estimate value and actual value.

1

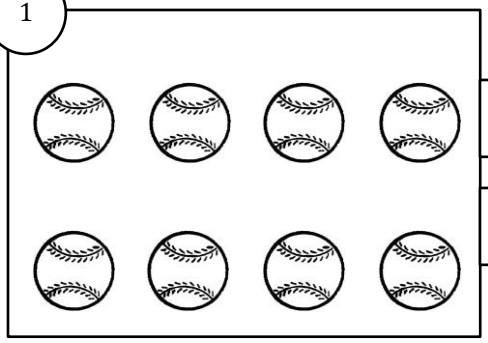

Estimate:	
Actual:	

2

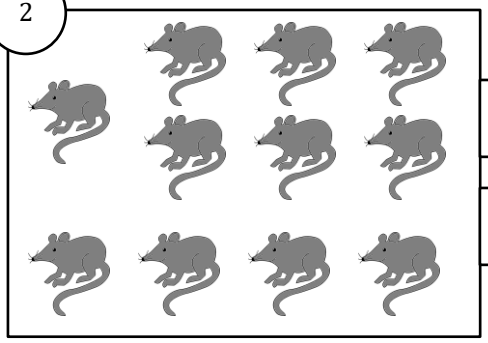

Estimate:	
Actual:	

3

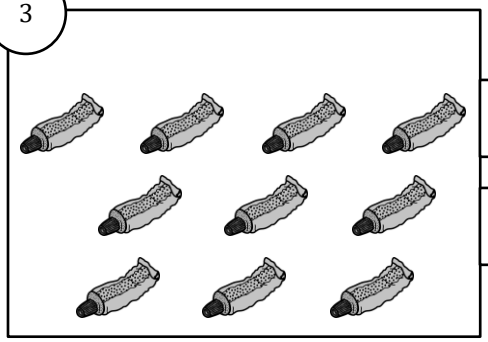

Estimate:	
Actual:	

4

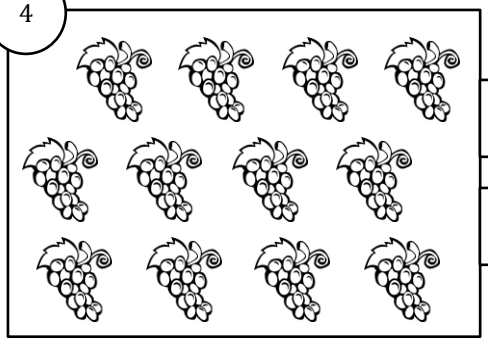

Estimate:	
Actual:	

5

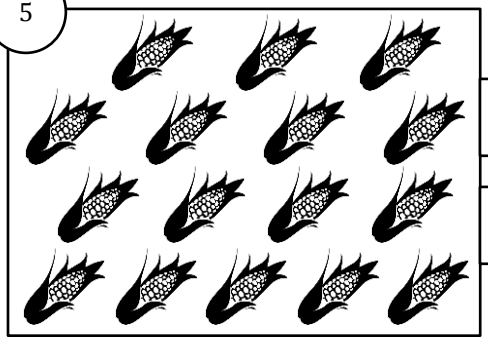

Estimate:	
Actual:	

6

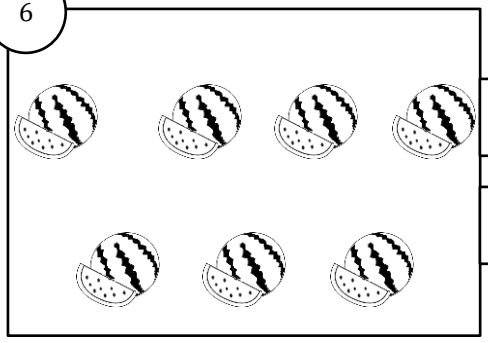

Estimate:	
Actual:	

7

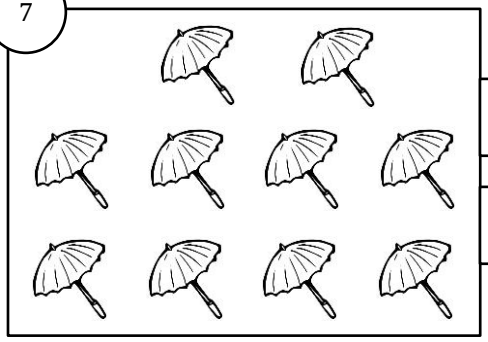

Estimate:	
Actual:	

8

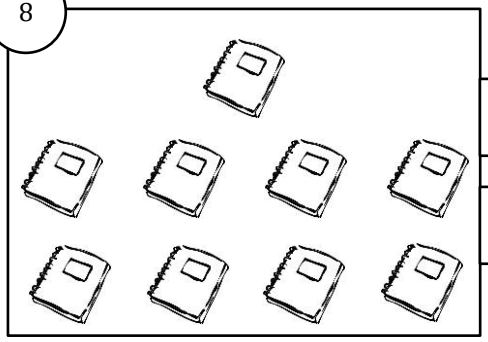

Estimate:	
Actual:	

Name:_____ Date:_____

Estimate

How many images are in the box? Write the estimate value and actual value.

1

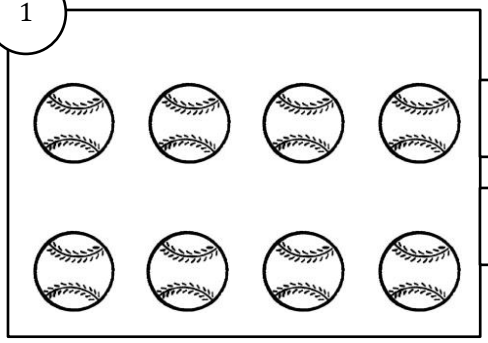

Estimate:	8
Actual:	8

2

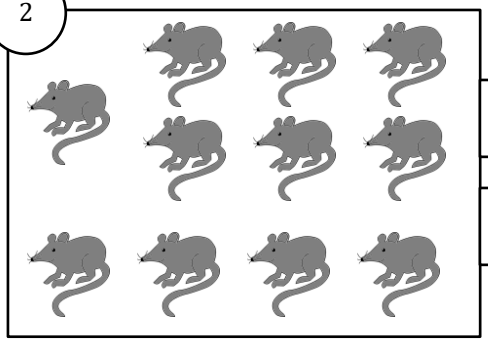

Estimate:	12
Actual:	11

3

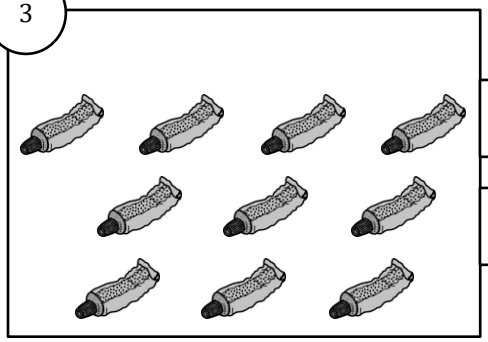

Estimate:	9
Actual:	10

4

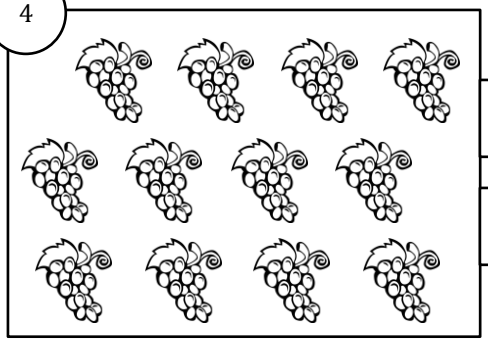

Estimate:	14
Actual:	12

5

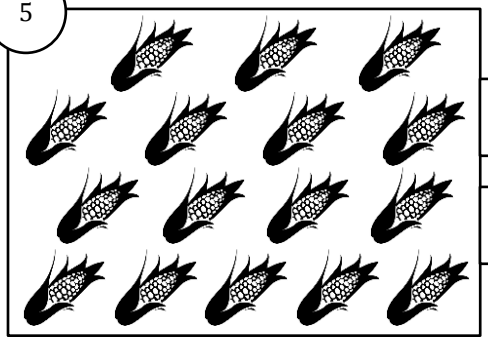

Estimate:	13
Actual:	16

6

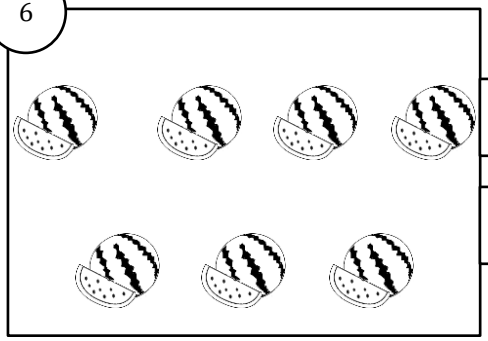

Estimate:	5
Actual:	7

7

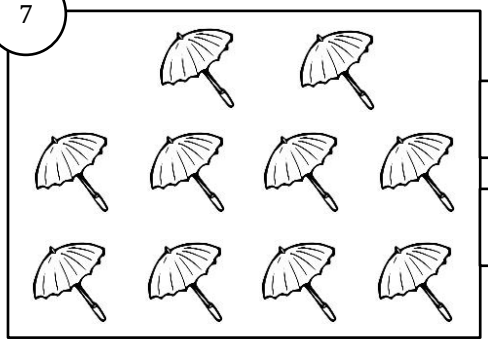

Estimate:	7
Actual:	10

8

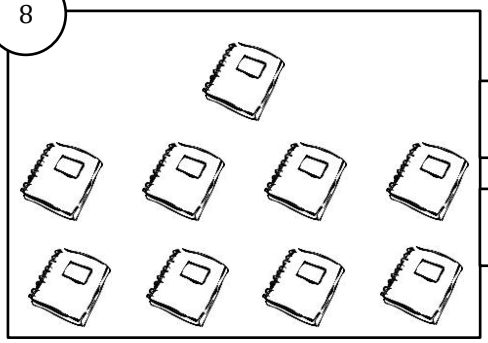

Estimate:	9
Actual:	9