Venn Diagram

Name:_____ Date:_____

Find the greatest common factor.

1)

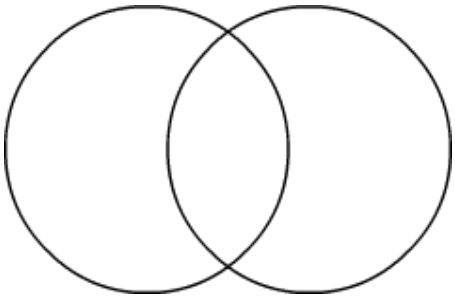

42, 60.

Factors of 42 Factors of 60

Common Factors are: _____

GCF: _____

2)

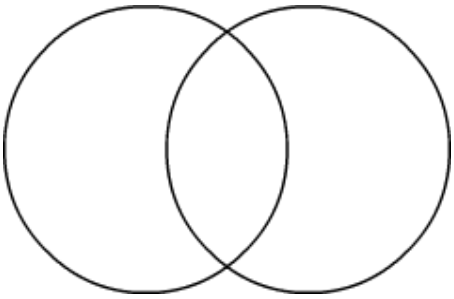

64, 80.

Factors of 64 Factors of 80

Common Factors are: _____

GCF: _____

3)

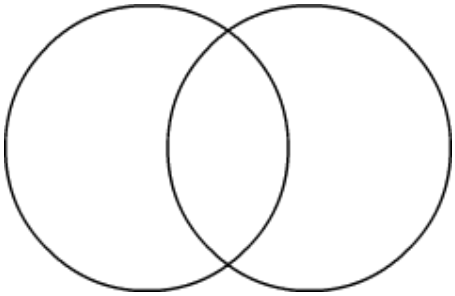

12, 30.

Factors of 12 Factors of 30

Common Factors are: _____

GCF: _____

4) 4, 6.

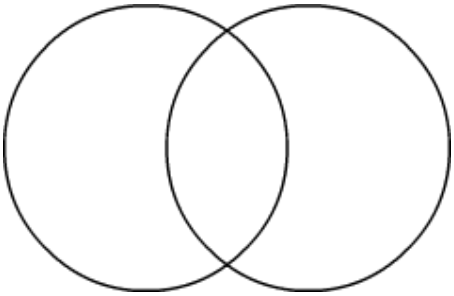

Factors of 4 Factors of 6

Common Factors are: _____

GCF: _____

5)

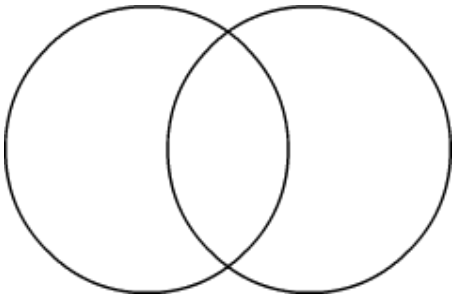

36, 42.

Factors of 36 Factors of 42

Common Factors are: _____

GCF: _____

6)

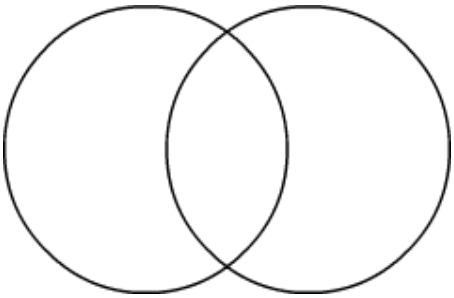

26, 14.

Factors of 26 Factors of 14

Common Factors are: _____

GCF: _____

Venn Diagram

Name:_____ Date:_____

Find the greatest common factor.

1)

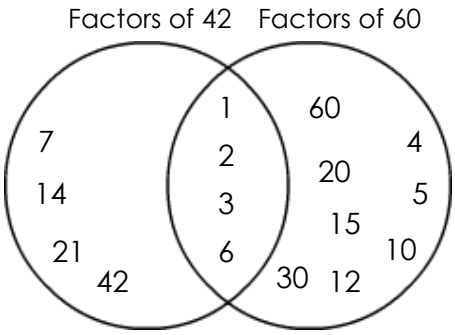

42, 60.

Common Factors are: 1, 2, 3, 6

GCF: 6

2)

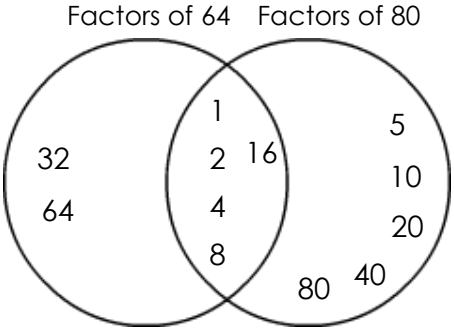

64, 80.

Common Factors are: 1, 2, 4, 8, 16

GCF: 16

3)

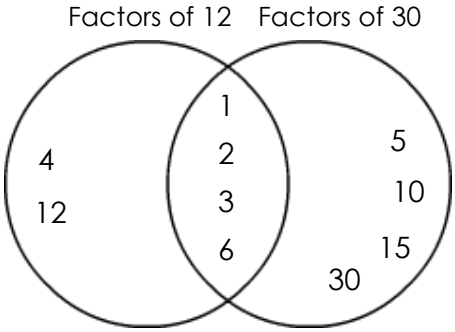

12, 30.

Common Factors are: 1, 2, 3, 6

GCF: 6

4) 4, 6.

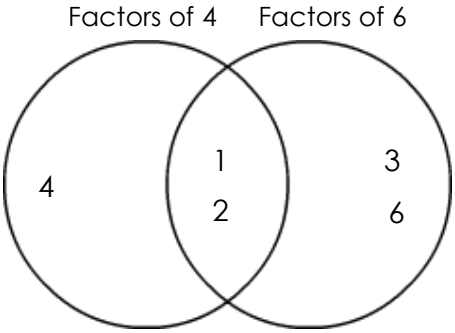

Common Factors are: 1, 2

GCF: 2

5)

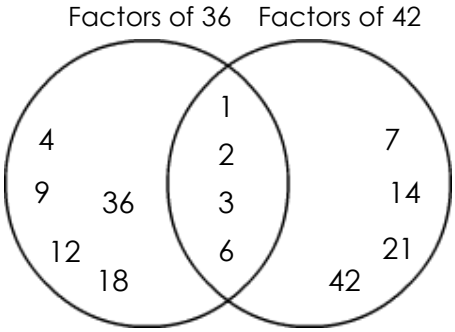

36, 42.

Common Factors are: 1, 2, 3, 6

GCF: 6

6)

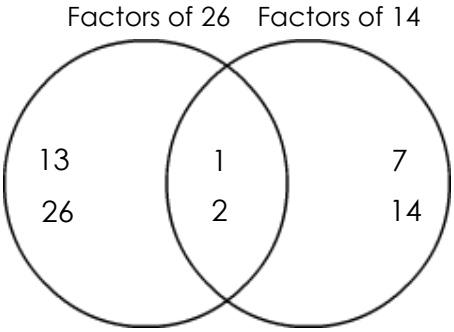

26, 14.

Common Factors are: 1, 2

GCF: 2