Name:_____ Date:_____

Find the angle between a pair of hands in each clock.

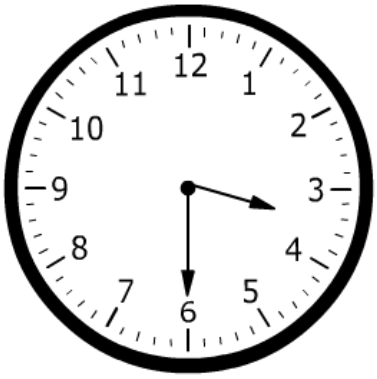

Angle: _____

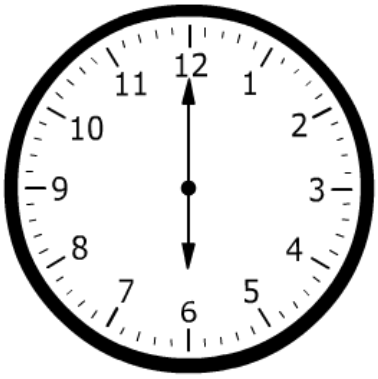

Angle: _____

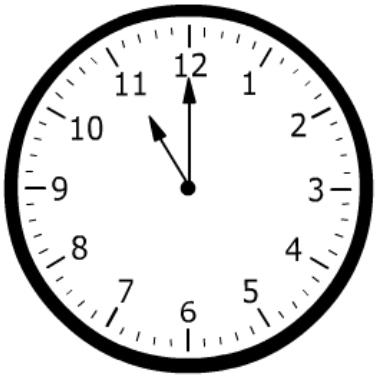

Angle: _____

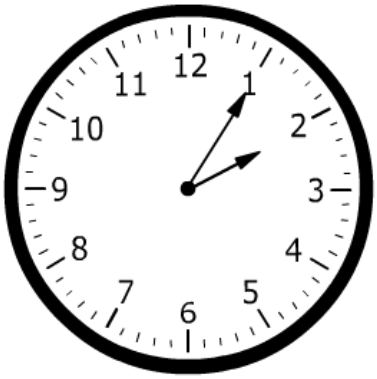

Angle: _____

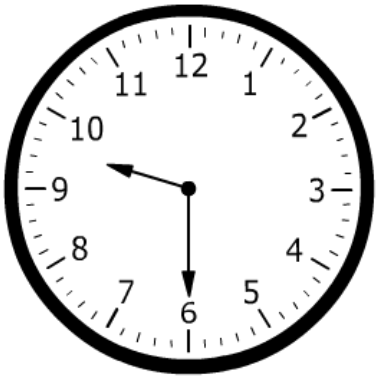

Angle: _____

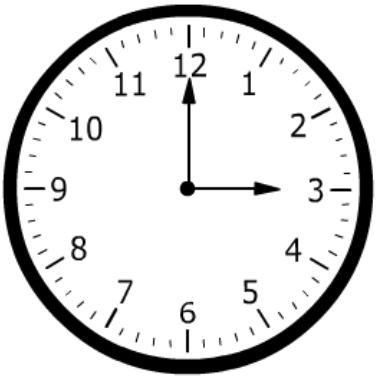

Angle: _____

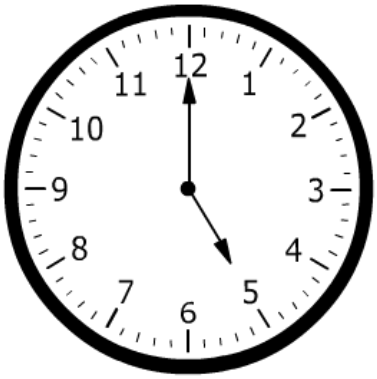

Angle: _____

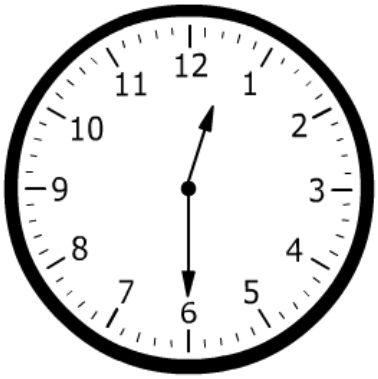

Angle: _____

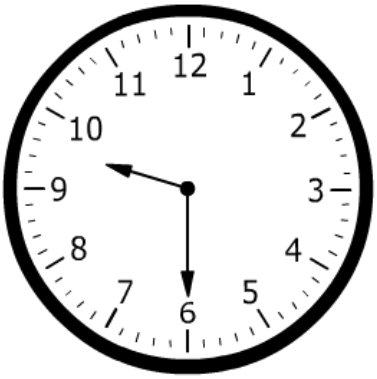

Angle: _____

Name:_____ Date:_____

Find the angle between a pair of hands in each clock.

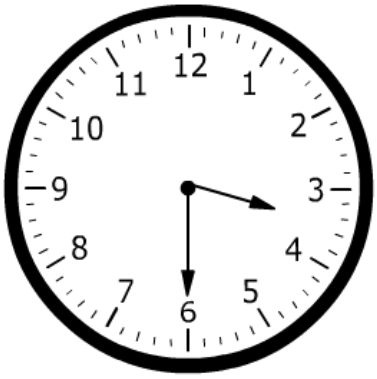

Angle: 75°

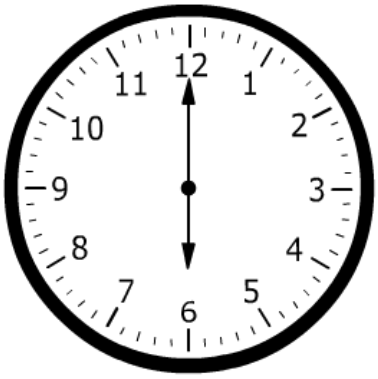

Angle: 180°

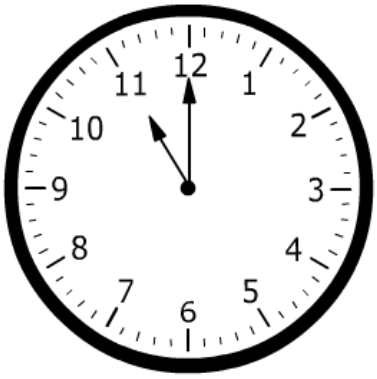

Angle: 30°

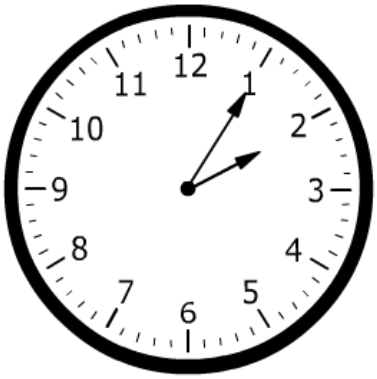

Angle: 30°

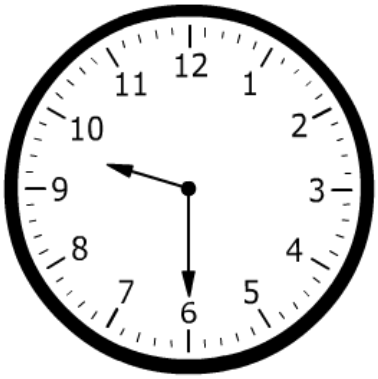

Angle: 105°

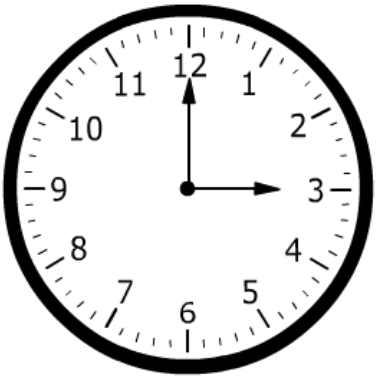

Angle: 90°

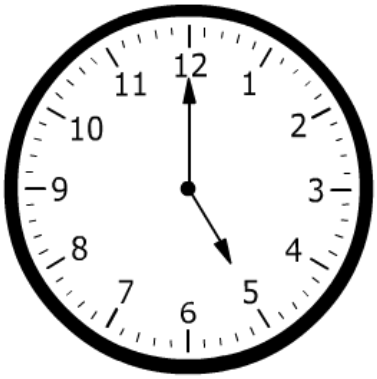

Angle: 150°

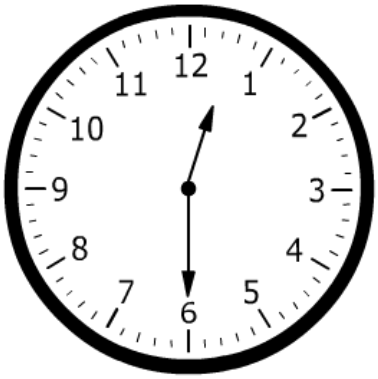

Angle: 165°

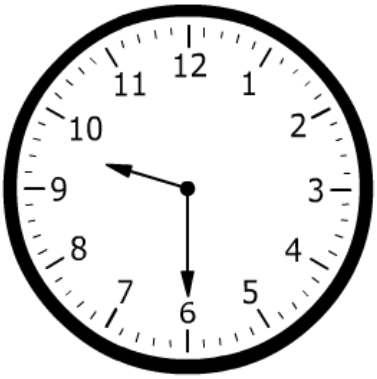

Angle: 105°