Name:_____ Date:_____

Find the angle between a pair of hands in each clock.

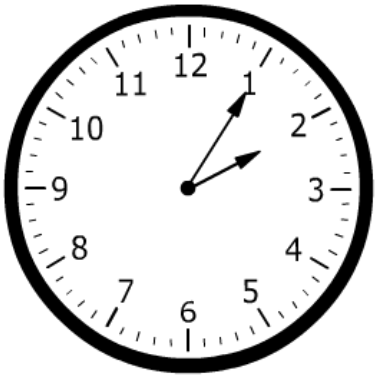

Angle: _____

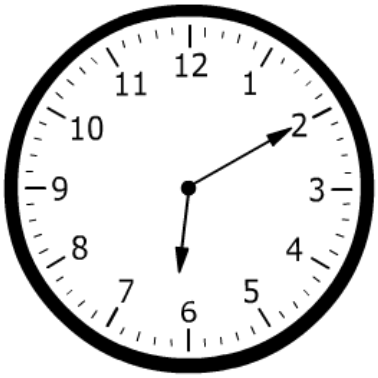

Angle: _____

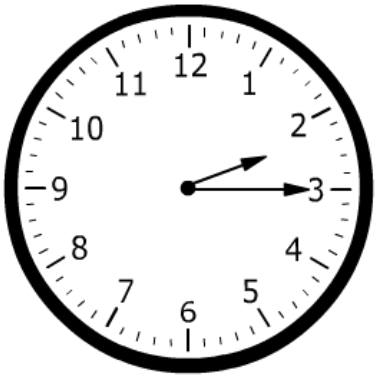

Angle: _____

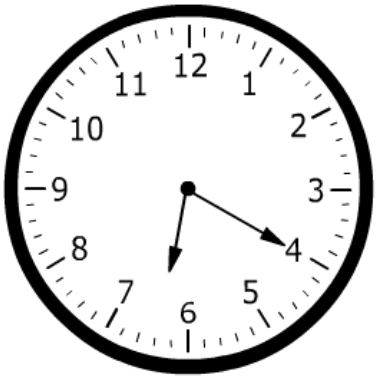

Angle: _____

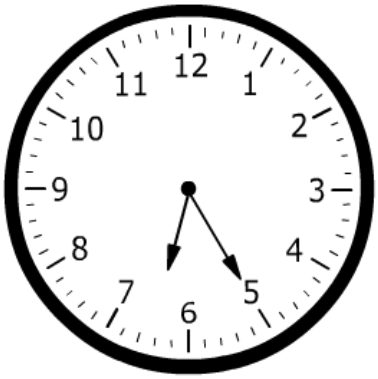

Angle: _____

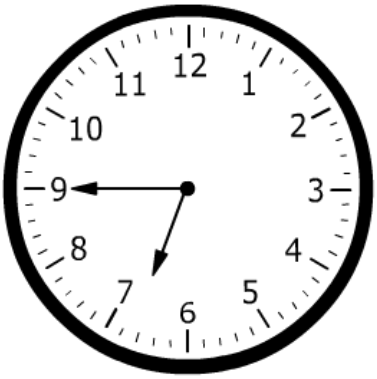

Angle: _____

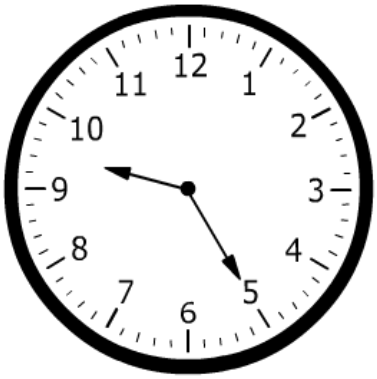

Angle: _____

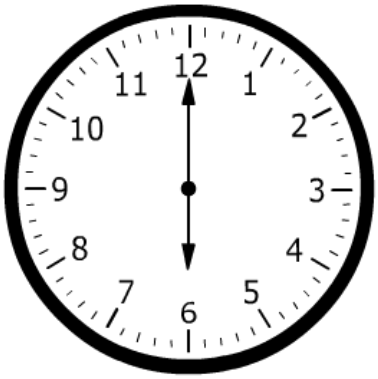

Angle: _____

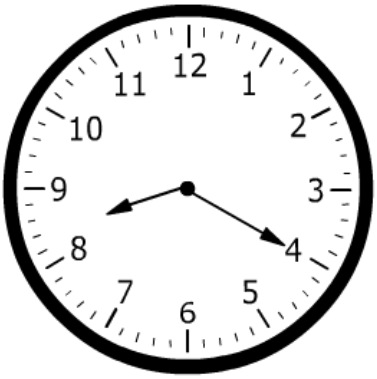

Angle: _____

Name:_____ Date:_____

Find the angle between a pair of hands in each clock.

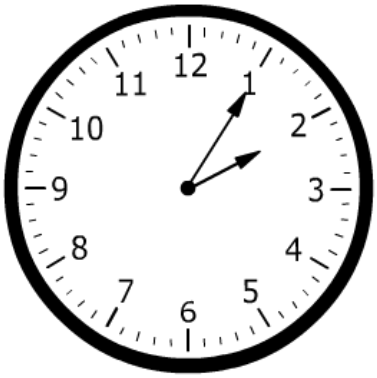

Angle: 30°

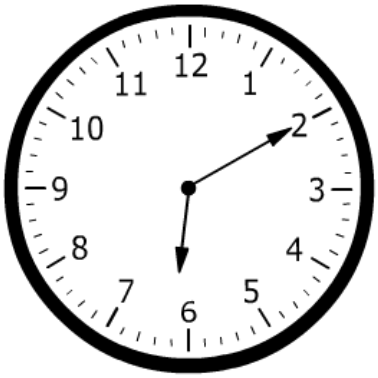

Angle: 125°

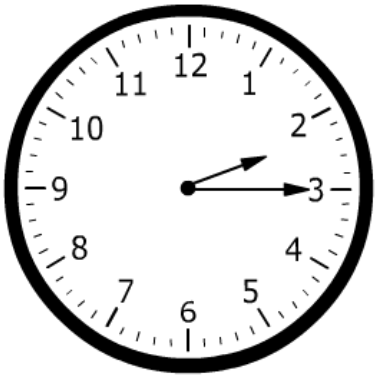

Angle: 25°

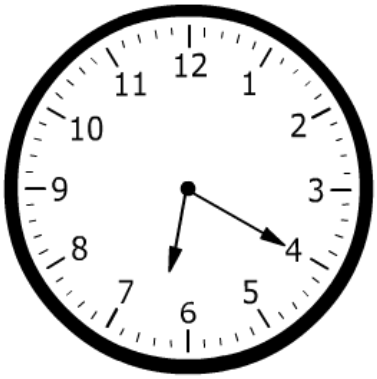

Angle: 70°

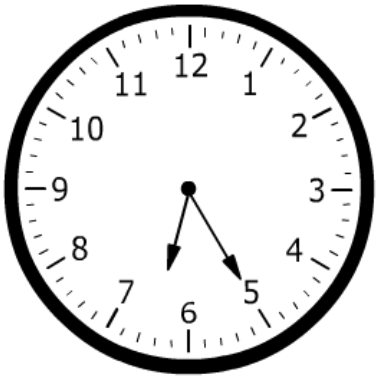

Angle: 45°

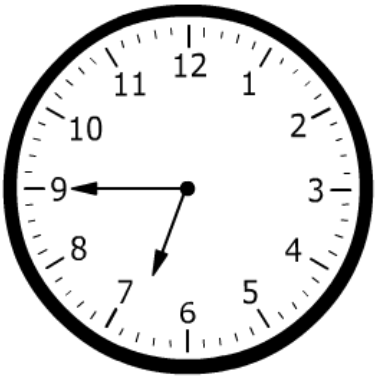

Angle: 70°

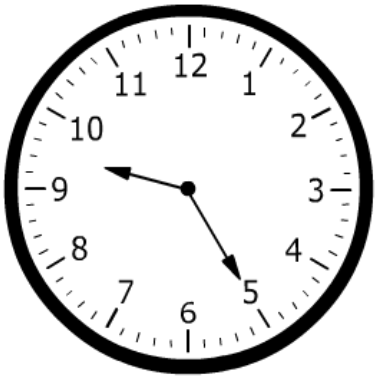

Angle: 135°

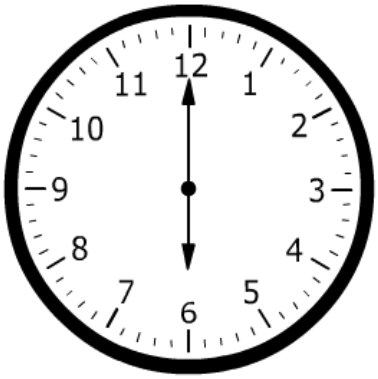

Angle: 180°

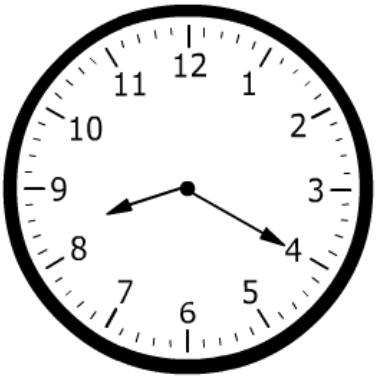

Angle: 125°