Money

Name:_____ Date:_____

Count the money and write the amount.

1)

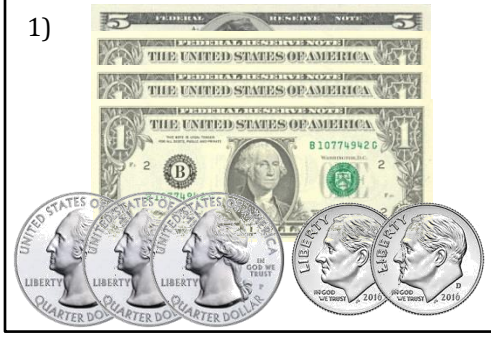

2)

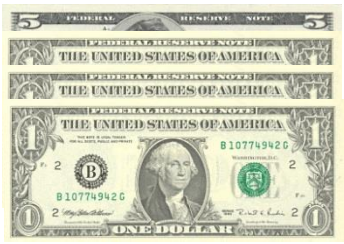

3)

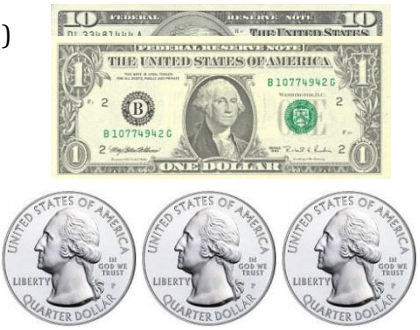

4)

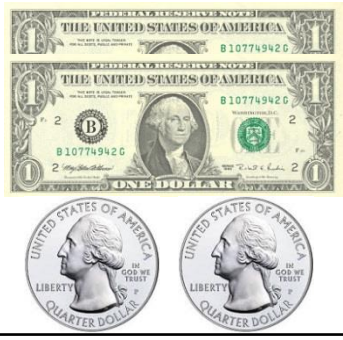

5)

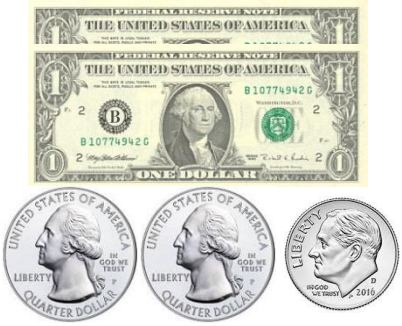

6)

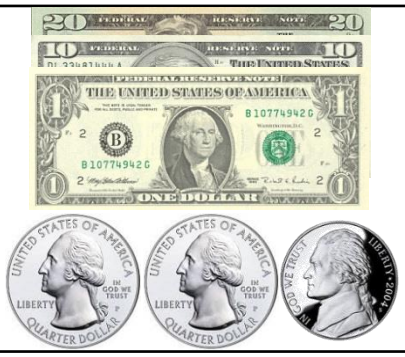

7)

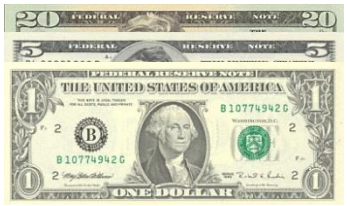

8)

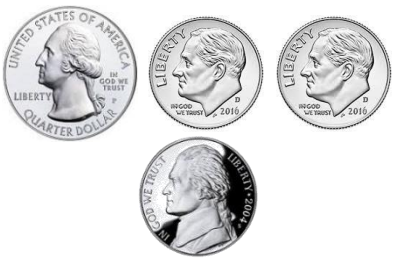

9)

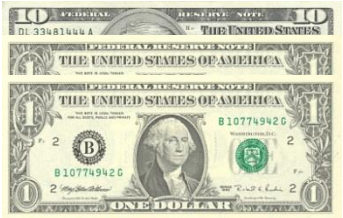

10)

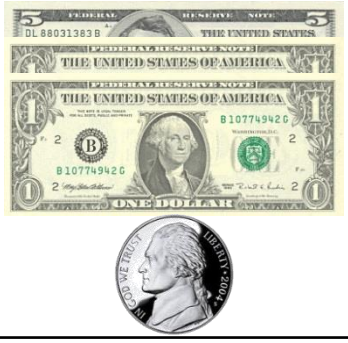

Money

Name:_____ Date:_____

Count the money and write the amount.

1)

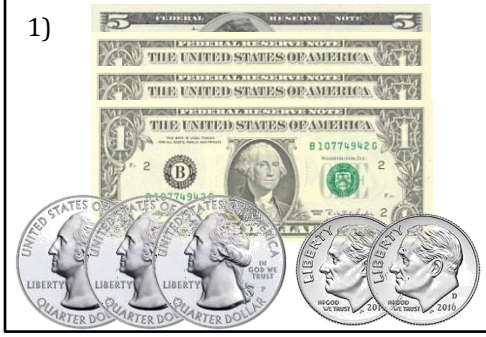

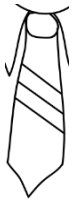

8.95$

2)

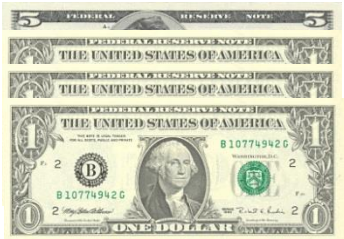

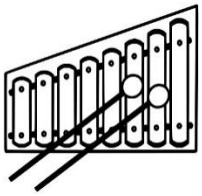

8$

3)

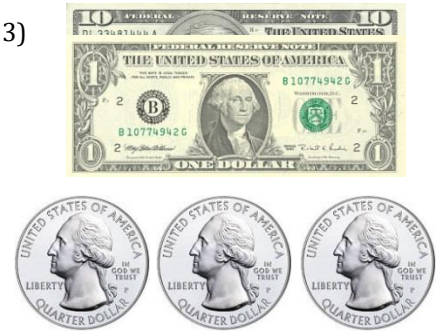

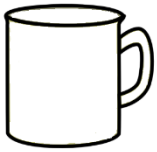

11.75 $

4)

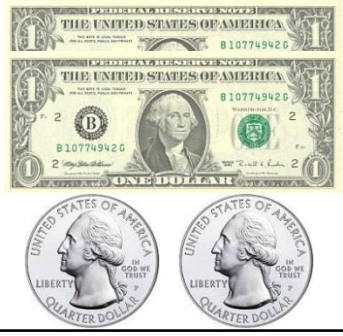

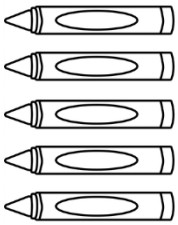

2.40$

5)

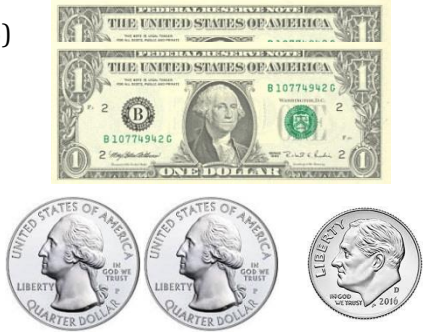

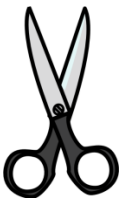

2.60 $

6)

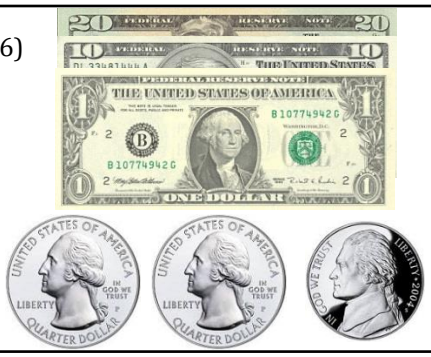

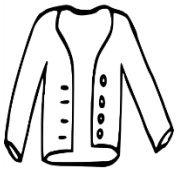

31.55 $

7)

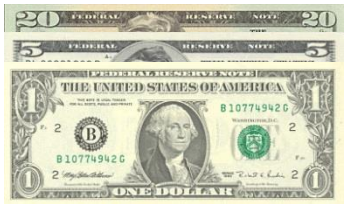

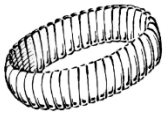

26 $

8)

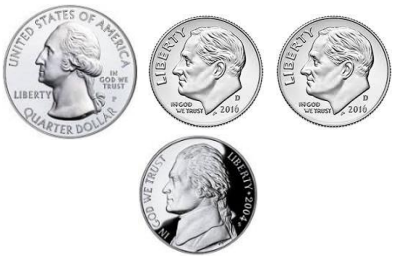

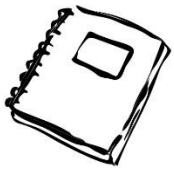

50 ¢

9)

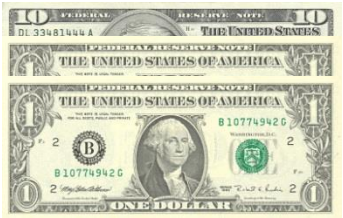

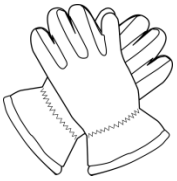

12 $

10)

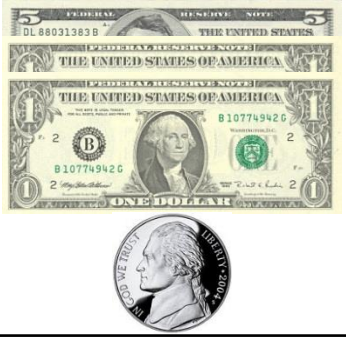

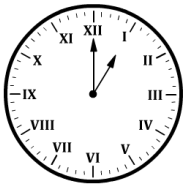

7.05 $