Money

Name:_____ Date:_____

Count the money and write the amount.

1)

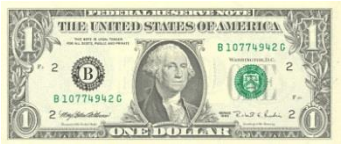

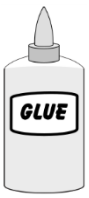

2)

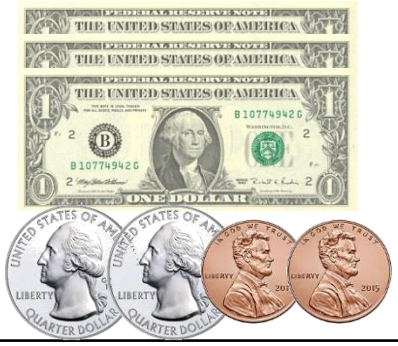

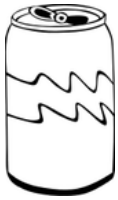

3)

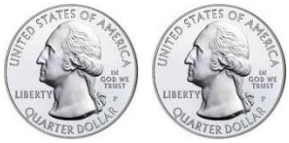

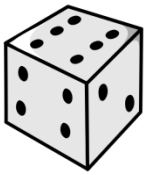

4)

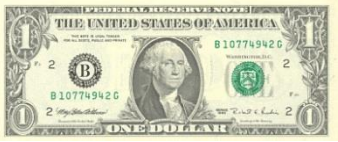

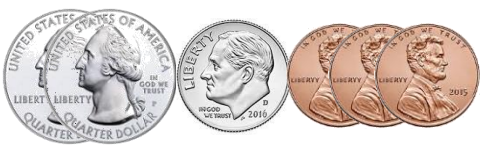

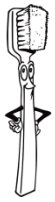

5)

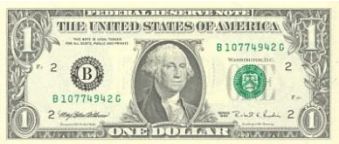

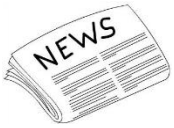

6)

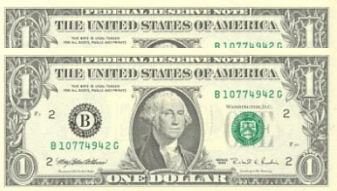

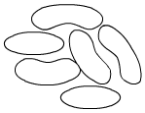

7)

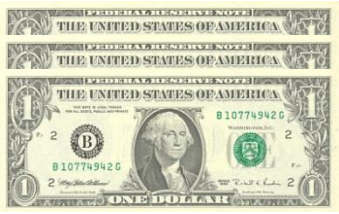

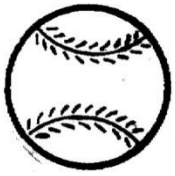

8)

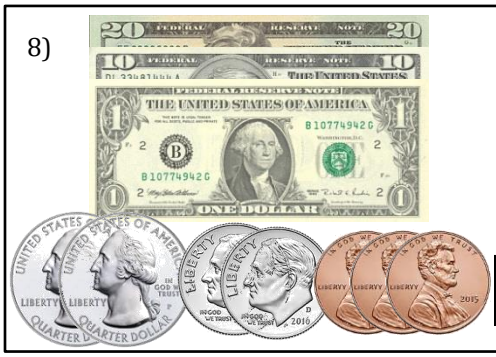

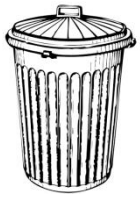

9)

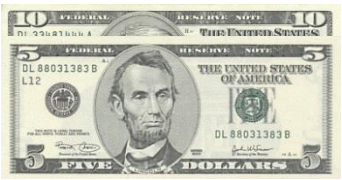

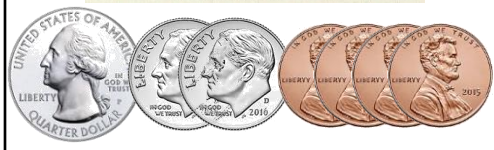

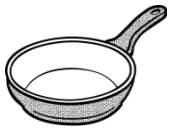

10)

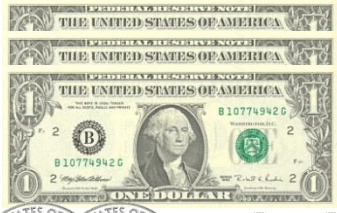

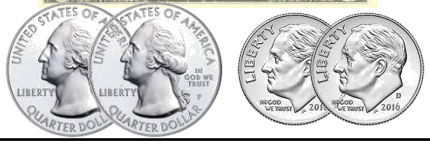

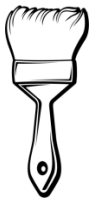

Money

Name:_____ Date:_____

Count the money and write the amount.

1)

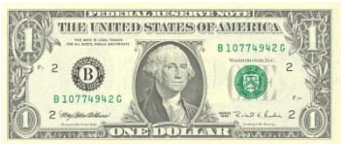

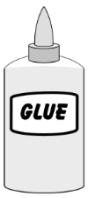

1 $

2)

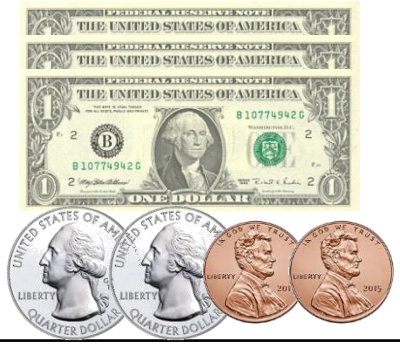

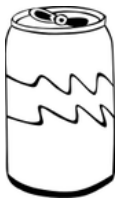

3.52 $

3)

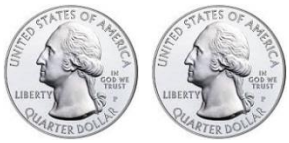

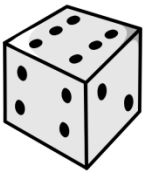

50 ¢

4)

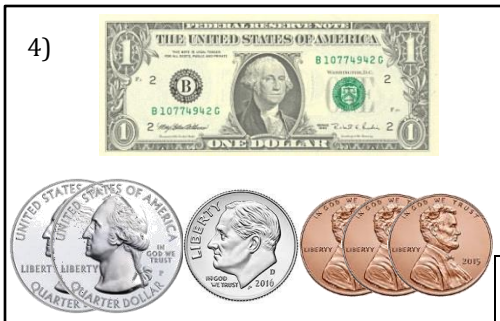

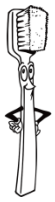

1.63 $

5)

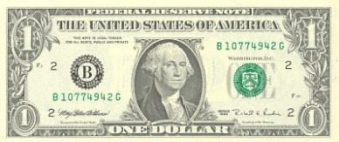

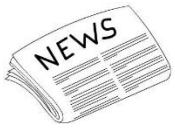

1 $

6)

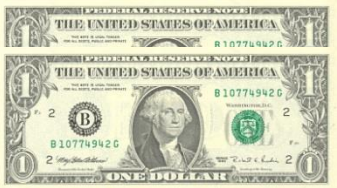

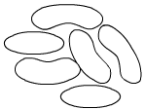

2 $

7)

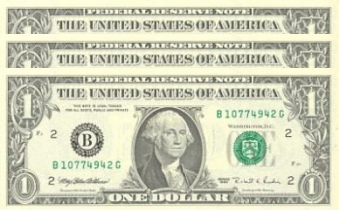

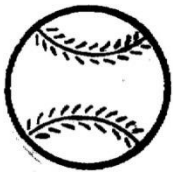

3 $

8)

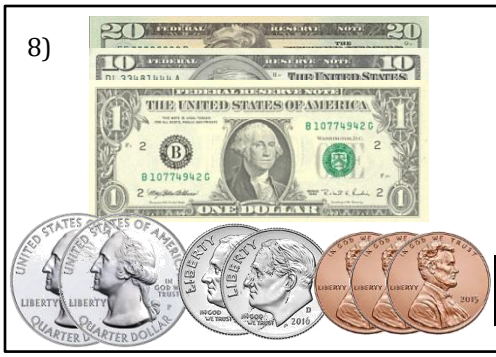

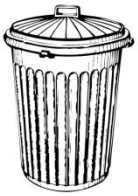

31.73 $

9)

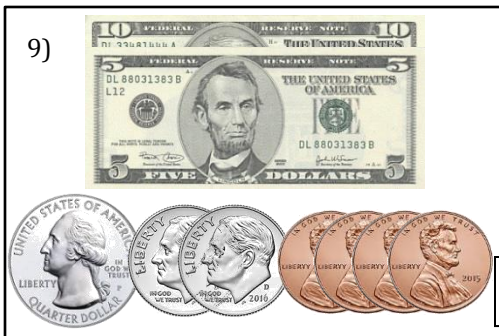

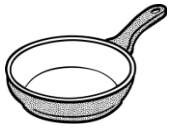

15.49 $

10)

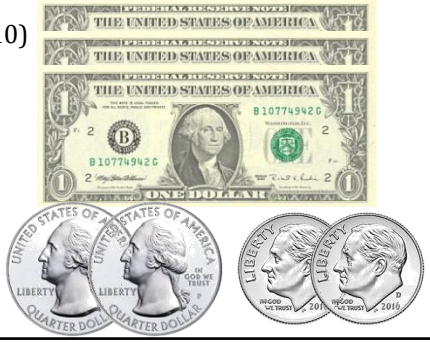

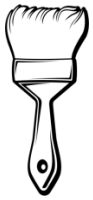

3.70 $