Money

Name:_____ Date:_____

Count the money and write the amount.

1)

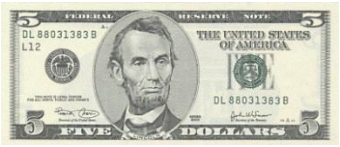

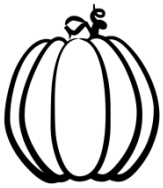

2)

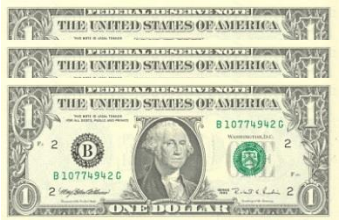

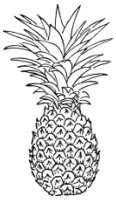

3)

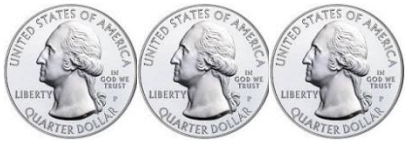

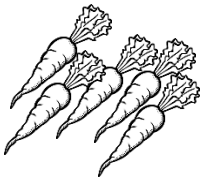

4)

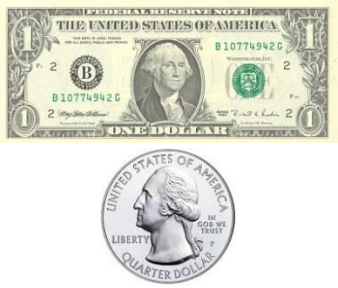

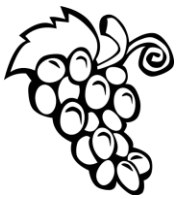

5)

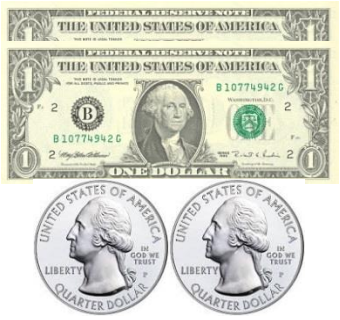

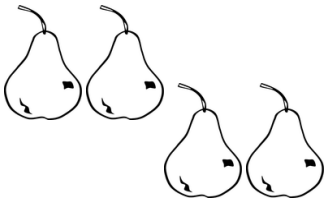

6)

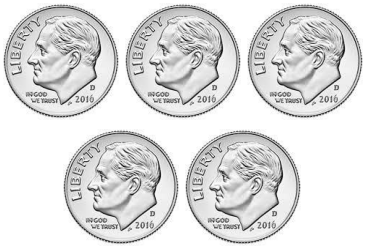

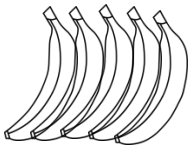

7)

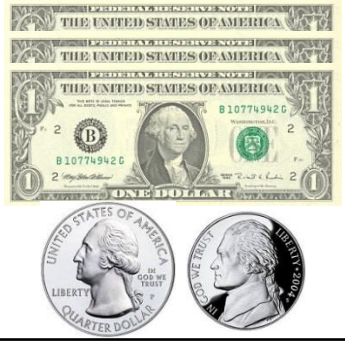

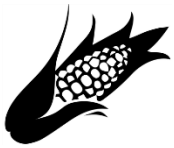

8)

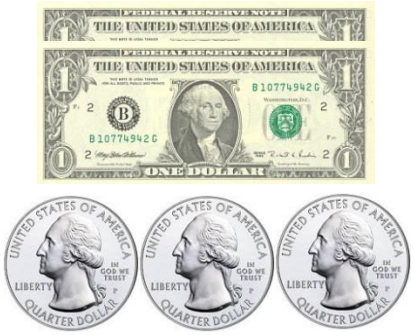

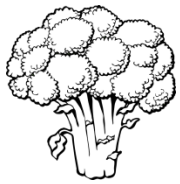

9)

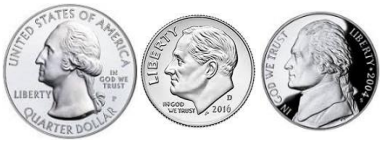

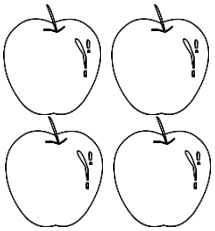

10)

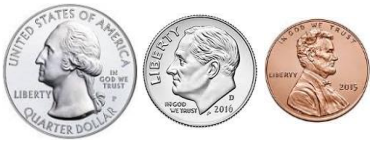

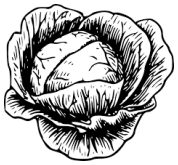

Money

Name:_____ Date:_____

Count the money and write the amount.

1)

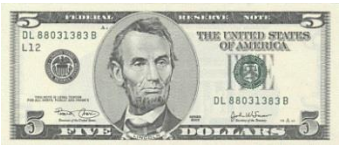

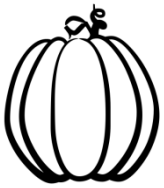

5 $

2)

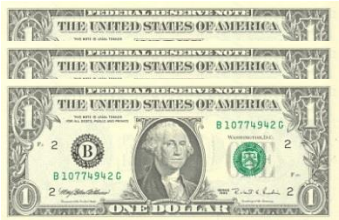

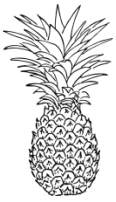

3 $

3)

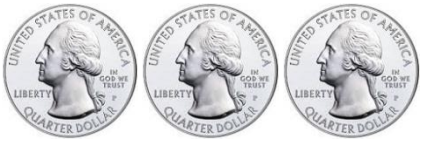

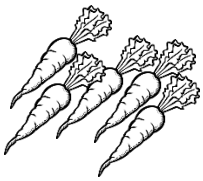

75 ¢

4)

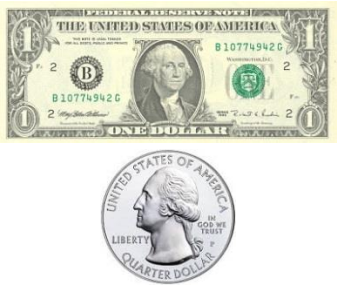

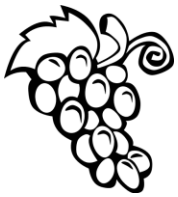

1.25 $

5)

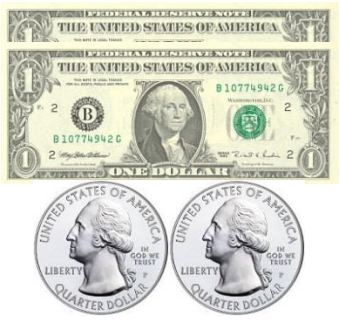

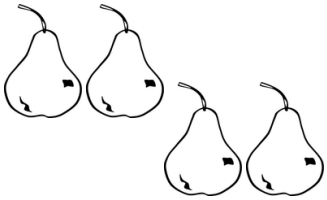

2.50 $

6)

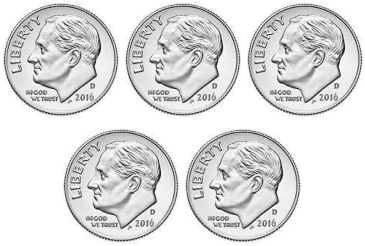

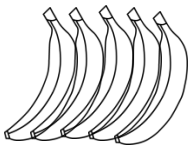

50 ¢

7)

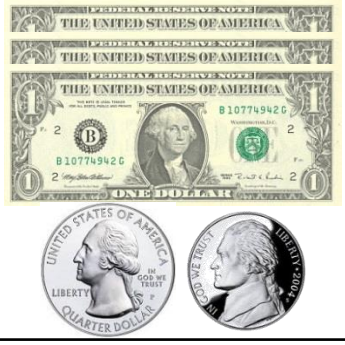

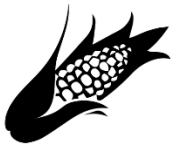

3.30 $

8)

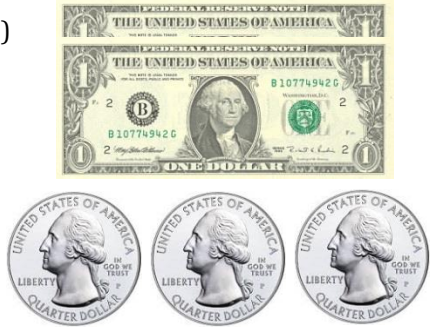

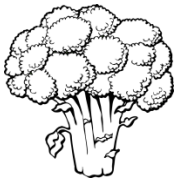

2.75 $

9)

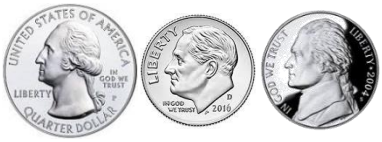

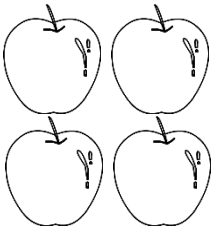

40 ¢

10)

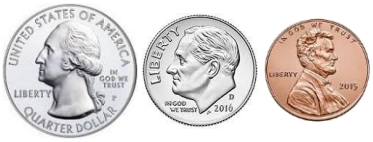

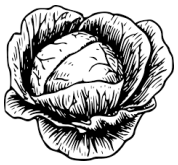

36 ¢