Money

Name:_____ Date:_____

Count the money and write the amount.

1)

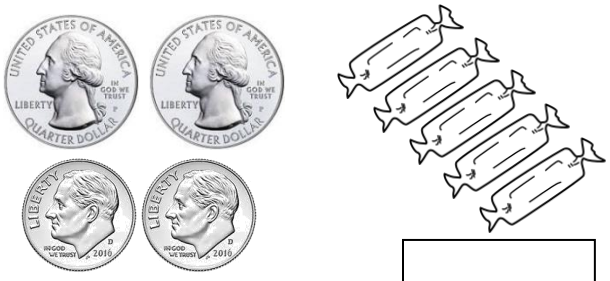

2)

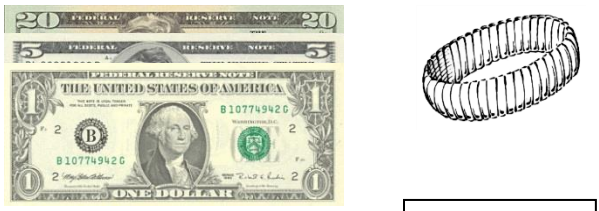

3)

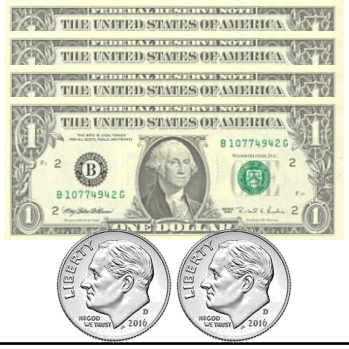

4)

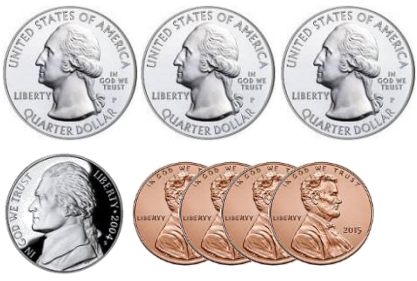

5)

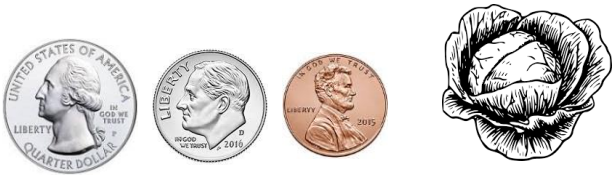

6)

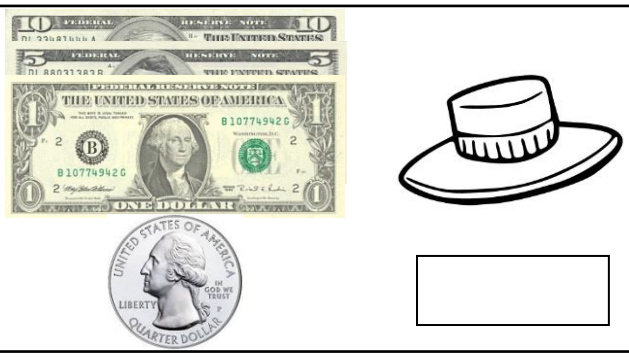

7)

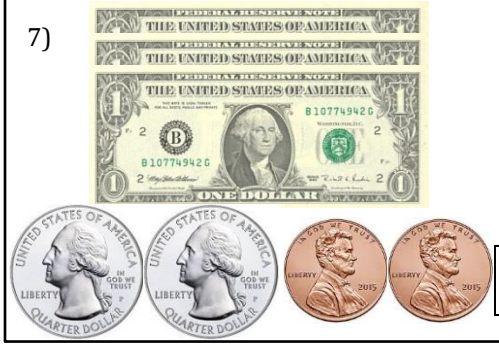

8)

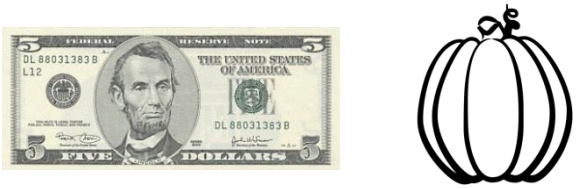

9)

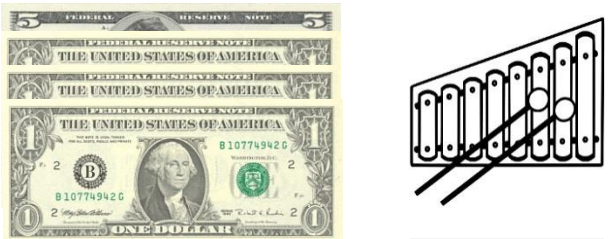

10)

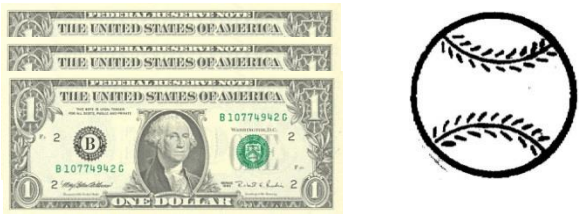

Money

Name:_____ Date:_____

Count the money and write the amount.

1)

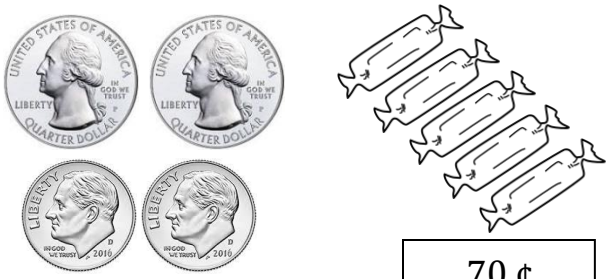

70 ¢

2)

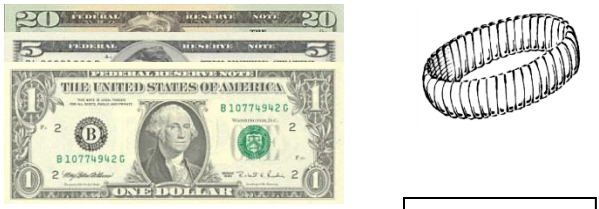

26 $

3)

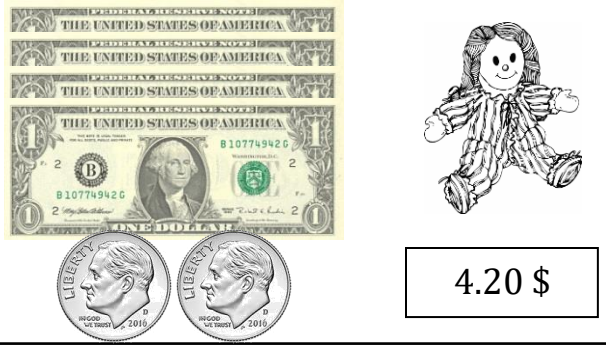

4.20 $

4)

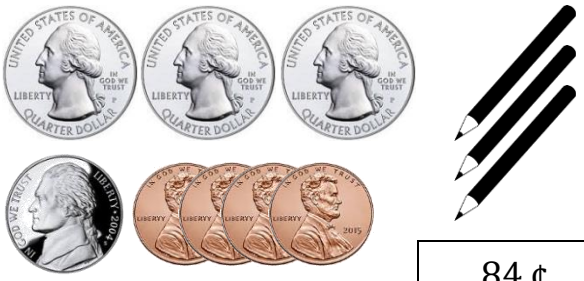

84 ¢

5)

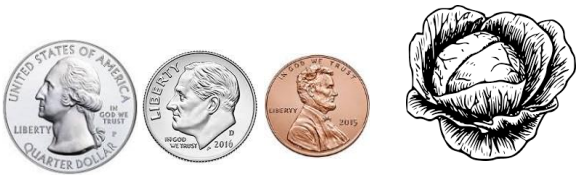

36 ¢

6)

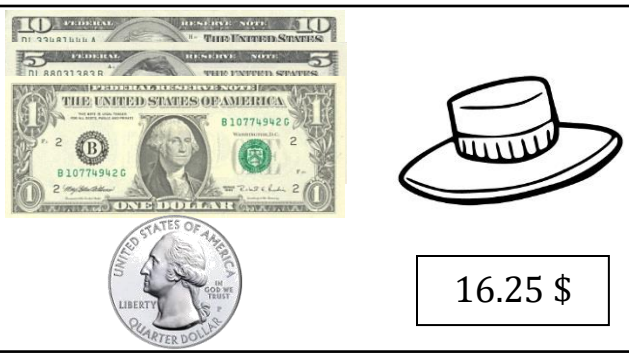

16.25 $

7)

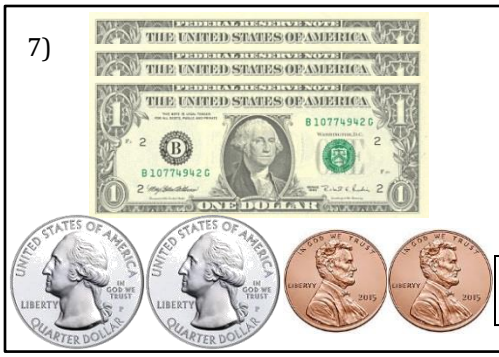

3.52 $

8)

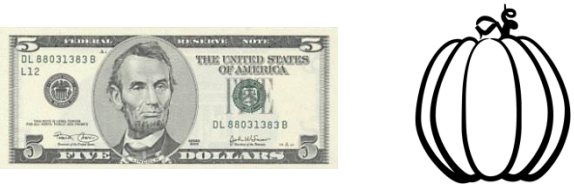

5 $

9)

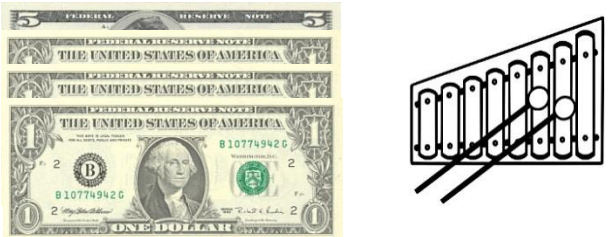

8 $

10)

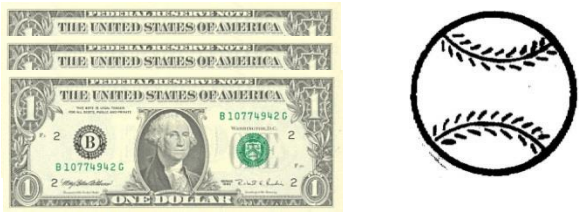

3 $