


Money

Name: _____

Date: _____


Count the money and write the amount.

1)




This panel shows a measuring tape and a collection of money: one \$10 bill, one \$5 bill, one \$1 bill, one quarter coin, one dime coin, and one nickel coin.

2)




This panel shows a shopping bag and a collection of money: one \$10 bill, one \$5 bill, one \$1 bill, one dime coin, one nickel coin, and one penny coin.

3)




This panel shows a hat and a collection of money: one \$10 bill, one \$5 bill, one \$1 bill, and one quarter coin.

4)




This panel shows an umbrella and a collection of money: one \$5 bill.

5)




This panel shows a teapot and a collection of money: one \$20 bill, one \$5 bill, and one \$1 bill.

6)



This panel shows a basket and a collection of money: one \$10 bill, one \$5 bill, and one \$1 bill.

7)




This panel shows a pair of glasses and a collection of money: two \$20 bills, one \$5 bill, and one \$1 bill.

8)




This panel shows a pair of shoes and a collection of money: one \$10 bill, one \$10 bill, one quarter coin, and one dime coin.

9)



This panel shows a set of cutlery (spoon, knife, fork) and a collection of money: one \$1 bill, one quarter coin, one dime coin, and one penny coin.

10)



This panel shows a doll and a collection of money: one \$5 bill, one \$1 bill, one quarter coin, one dime coin, and one penny coin.

Money

Name: _____

Date: _____


Count the money and write the amount.

1)




12.90 ¢

2)




16.12 \$

3)




16.25 \$

4)




5 \$

5)




25 \$

6)



12 \$

7)




45 \$

8)



10.50 \$

9)



2.07 \$

10)



6.51 \$