Name:_____ Date:_____

Money

Count the amount in each piggybank and write the answer.

1)

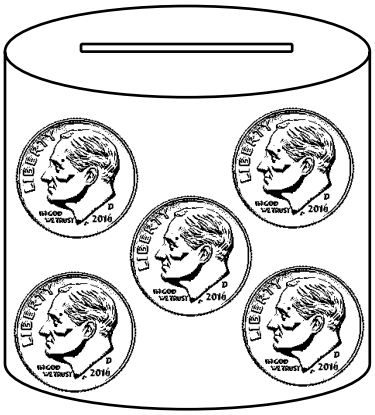

2)

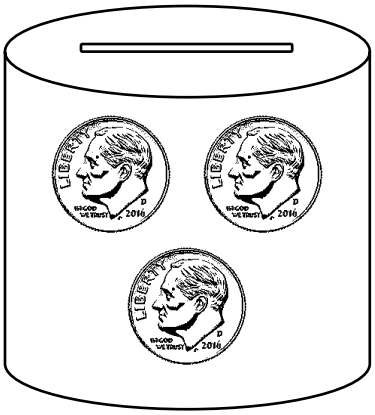

3)

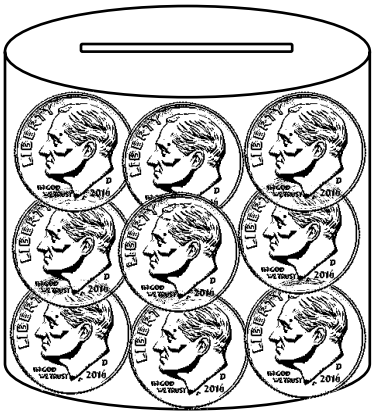

4)

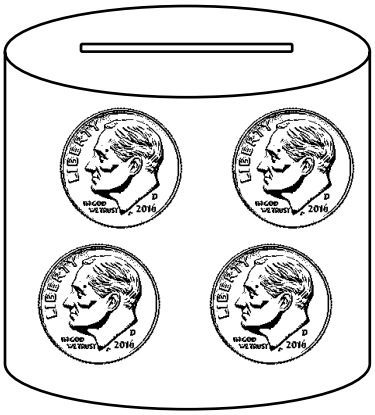

5)

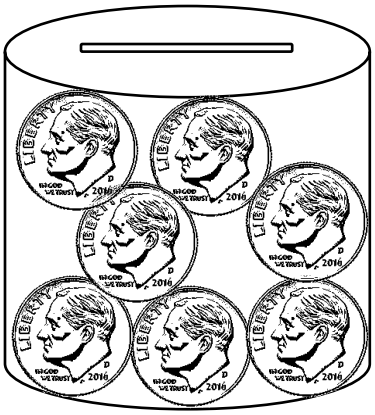

6)

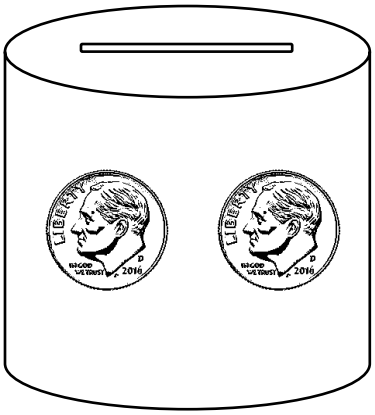

7)

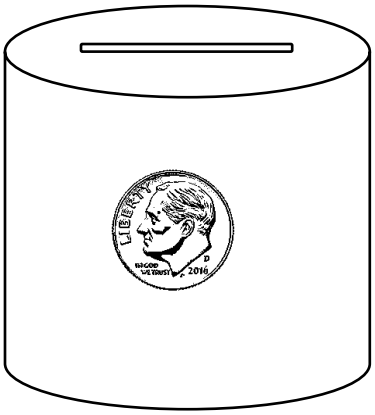

8)

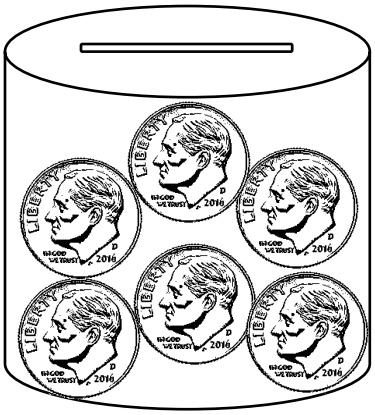

9)

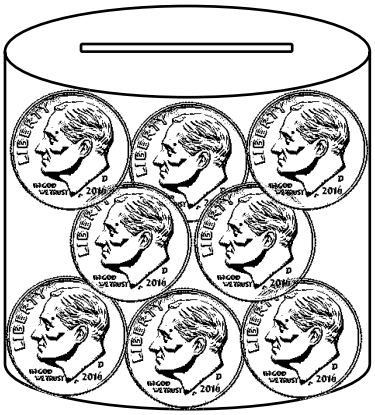

Name:_____ Date:_____

Money

Count the amount in each piggybank and write the answer.

1)

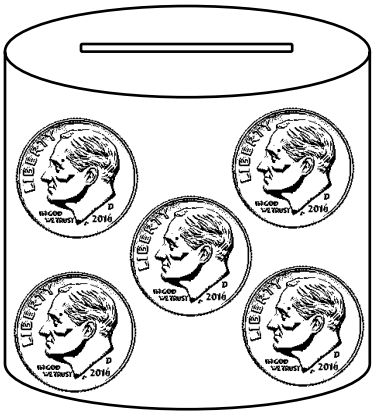

¢50

2)

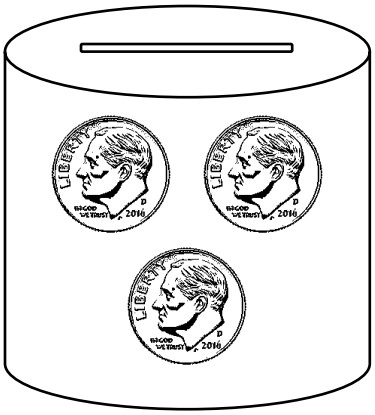

¢30

3)

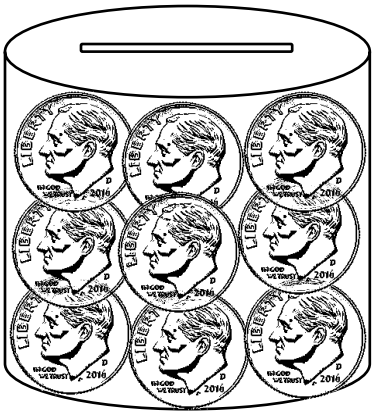

¢90

4)

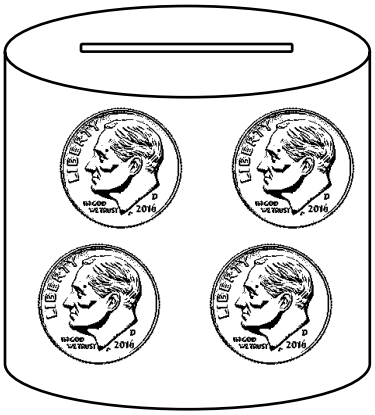

¢40

5)

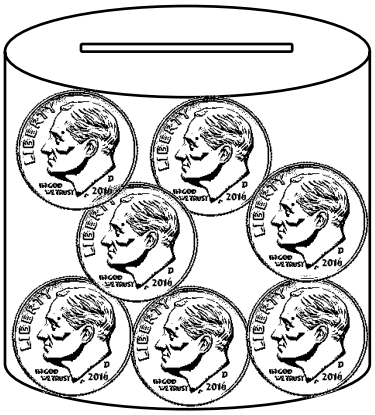

¢70

6)

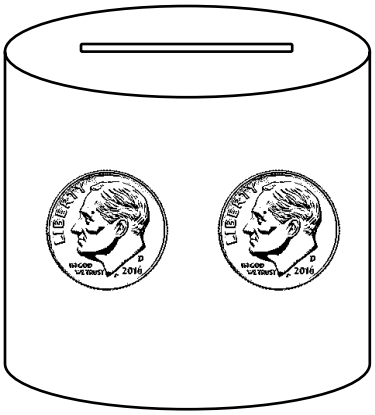

¢20

7)

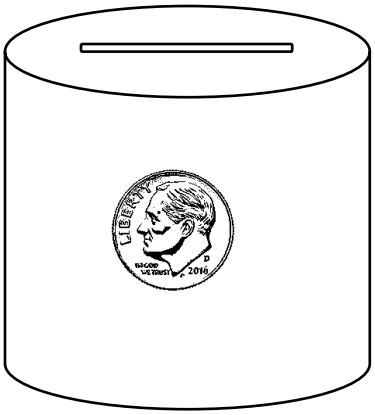

¢10

8)

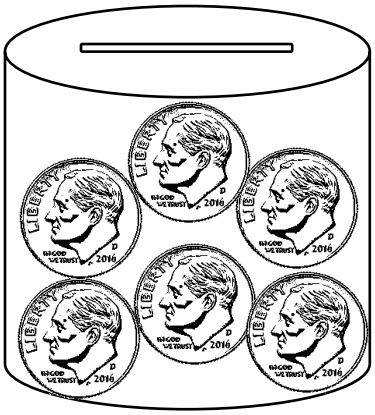

¢60

9)

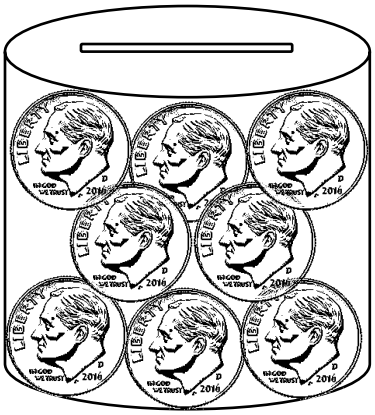

¢80