Name:_____ Date:_____

Money

Count the amount in each piggybank and write the answer.

1)

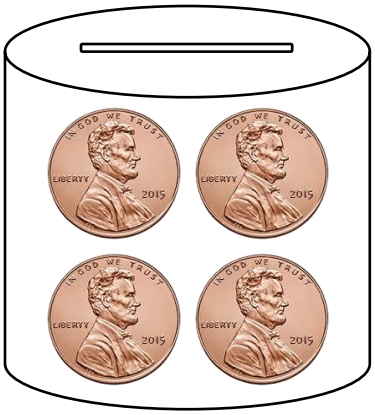

¢4

2)

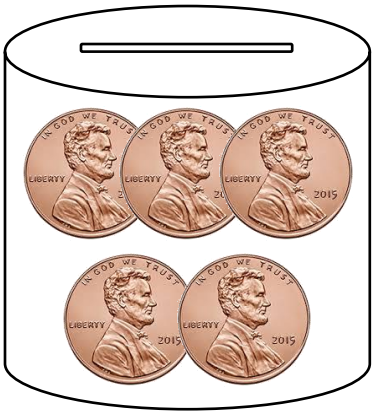

3)

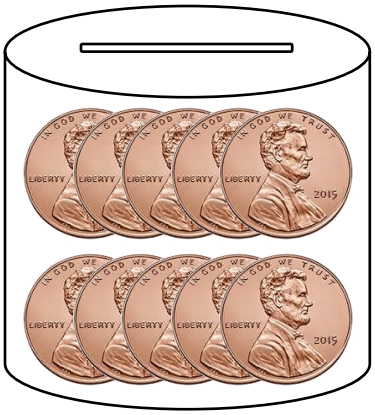

4)

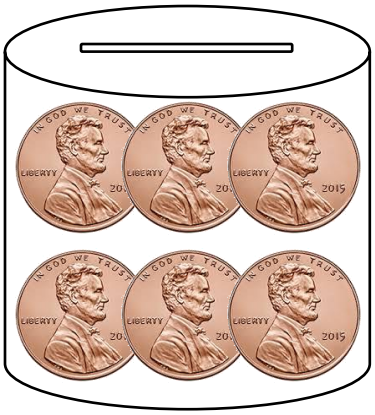

5)

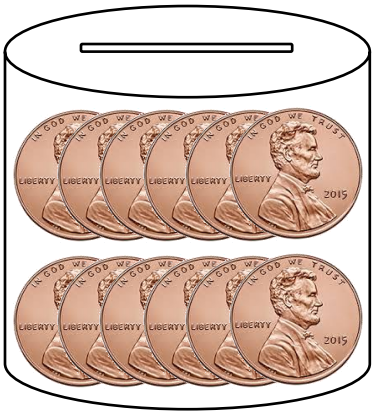

6)

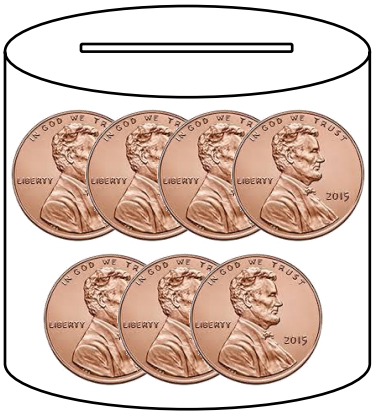

7)

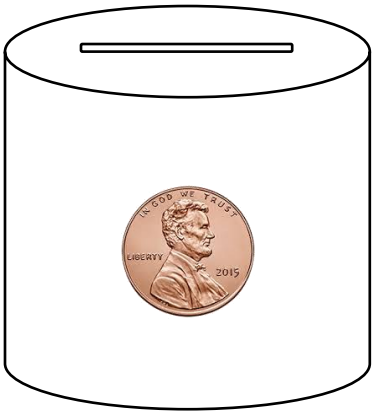

8)

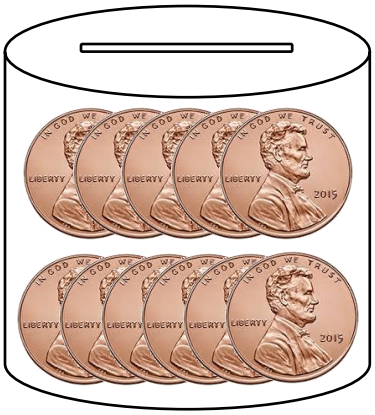

9)

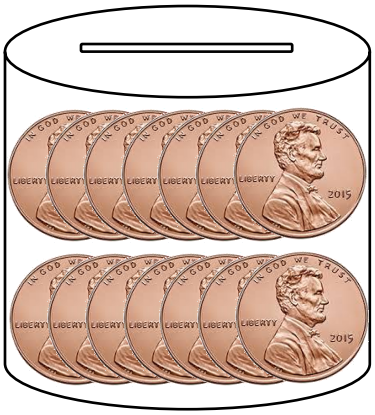

Name:_____ Date:_____

Money

Count the amount in each piggybank and write the answer.

1)

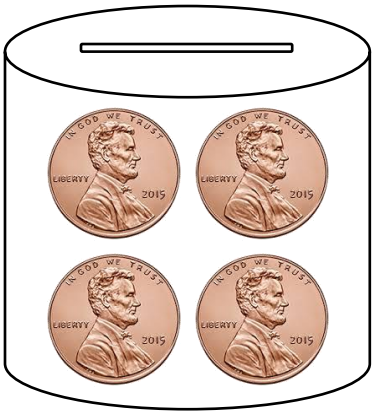

¢4

2)

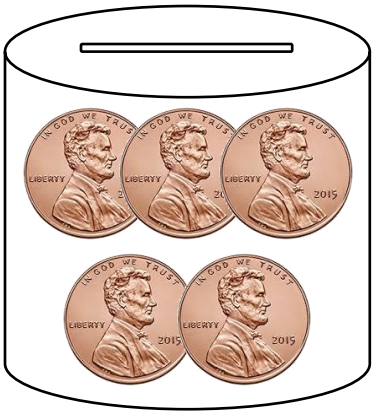

¢5

3)

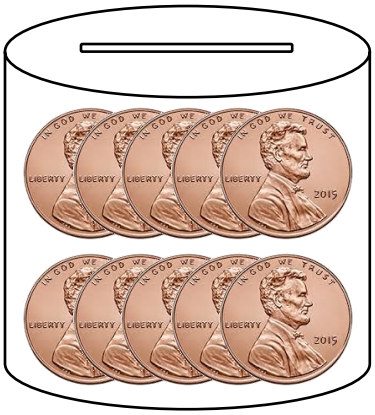

¢10

4)

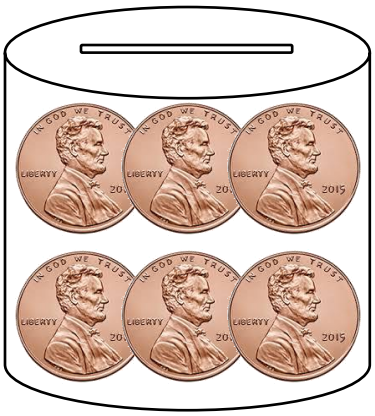

¢6

5)

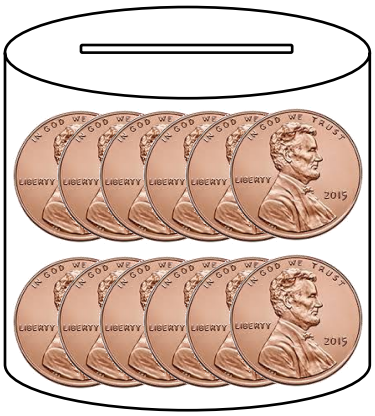

¢12

6)

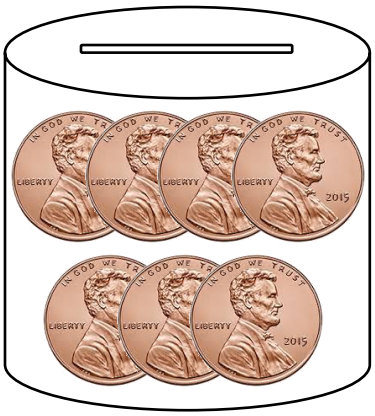

¢7

7)

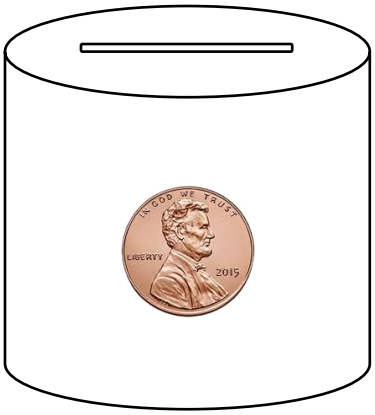

¢1

8)

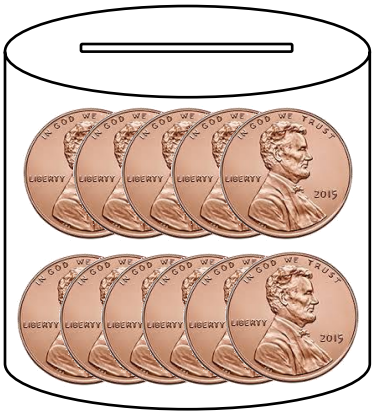

¢11

9)

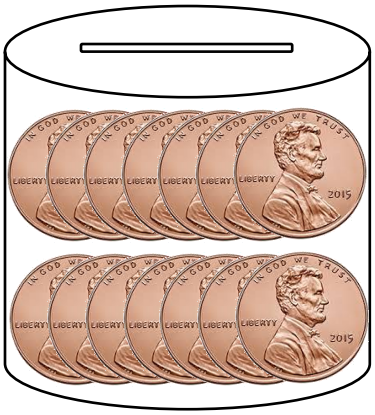

¢14