Name:_____ Date:_____

Money

Count the money and complete the table.

Coins	Value in Cents(¢)	Value in Dollars($)
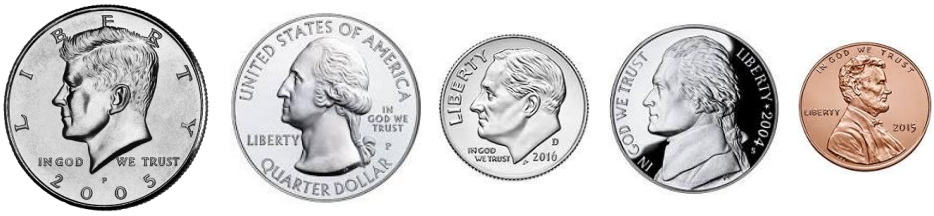	91	0.91
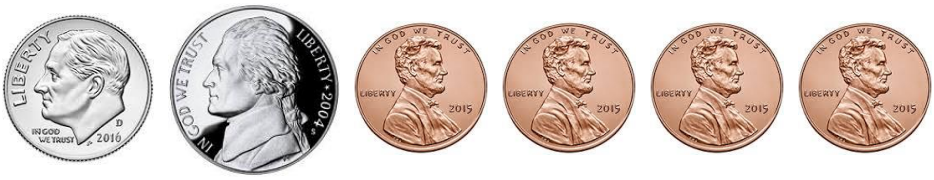		
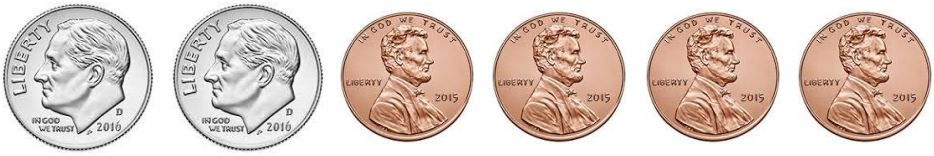		
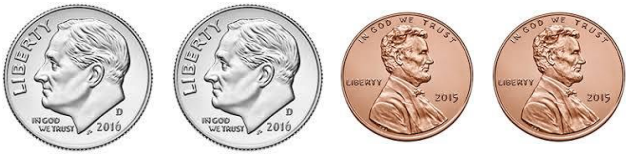		
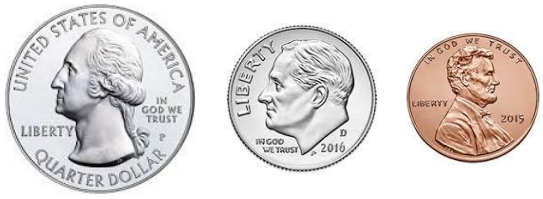		
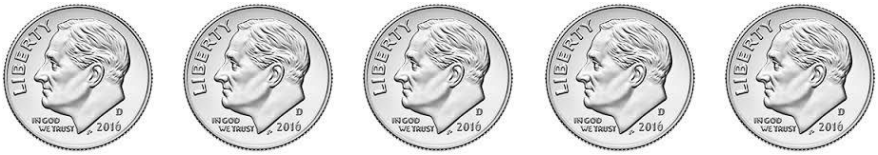		

Name:_____ Date:_____

Money

Count the money and complete the table.

Coins	Value in Cents(¢)	Value in Dollars($)
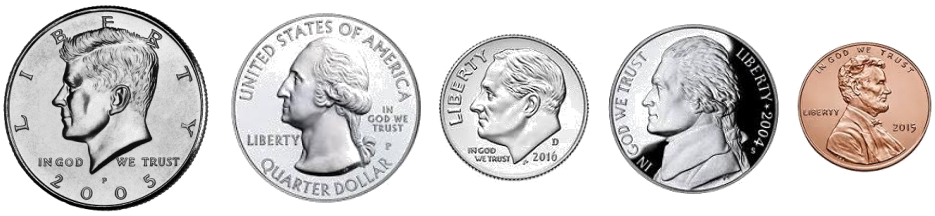	91	0.91
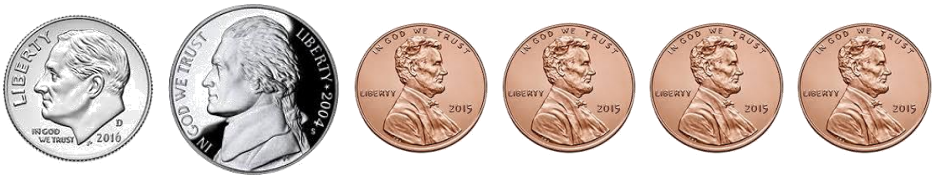	19	0.19
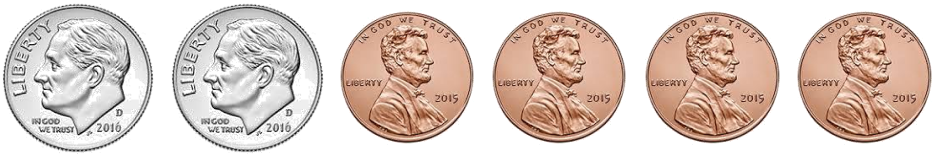	24	0.24
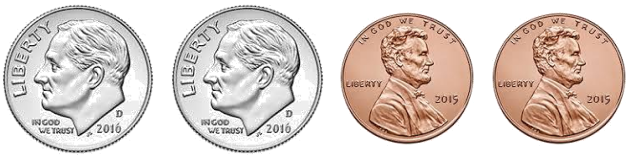	22	0.22
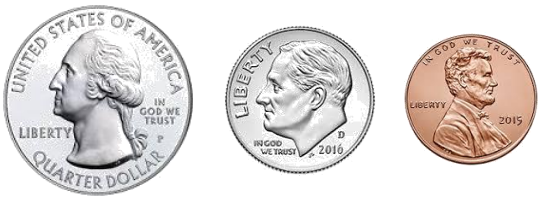	36	0.36
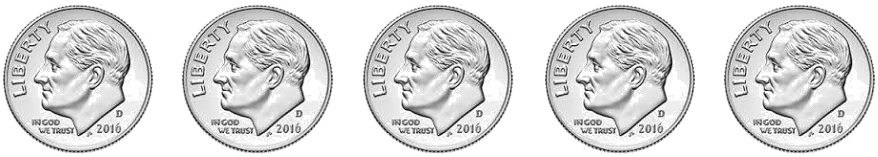	50	0.50