Name:_____ Date:_____

Money

Count the money and complete the table.

Coins	Value in Cents(¢)	Value in Dollars($)
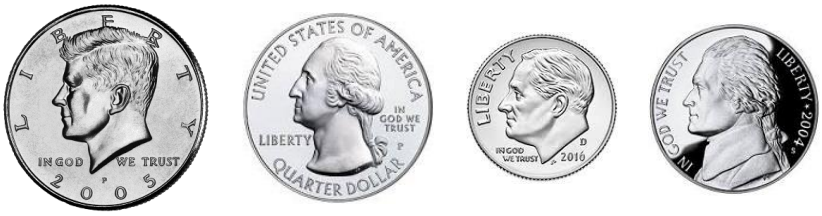		
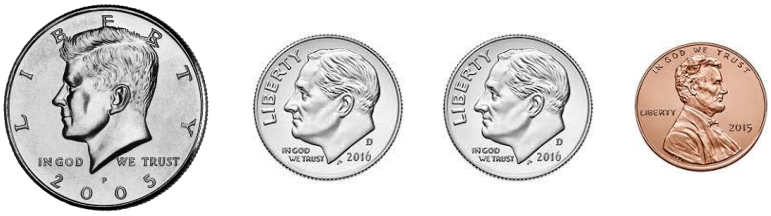		
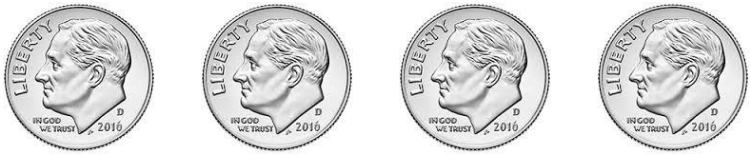		
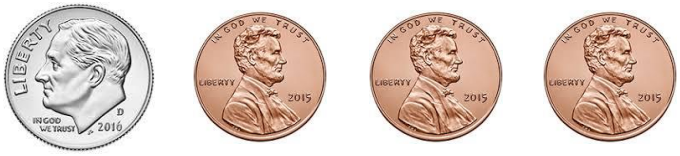		
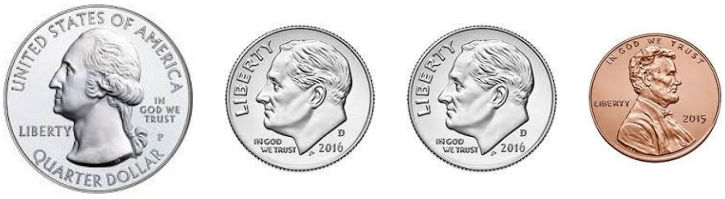		
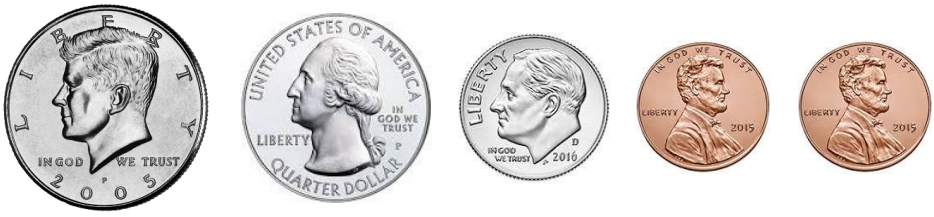		

Name:_____ Date:_____

Money

Count the money and complete the table.

Coins	Value in Cents(¢)	Value in Dollars($)
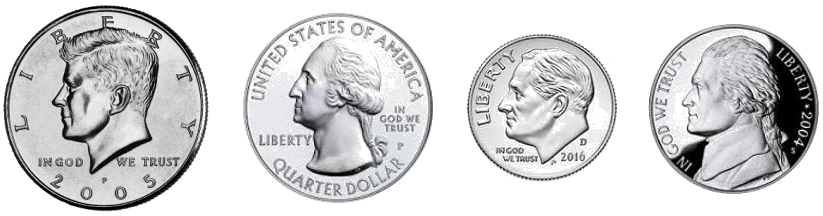	90	0.90
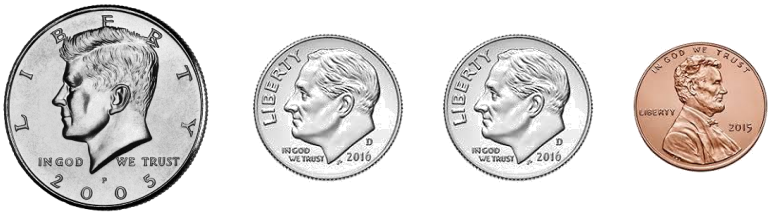	71	0.71
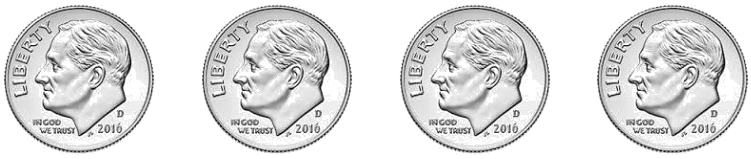	40	0.40
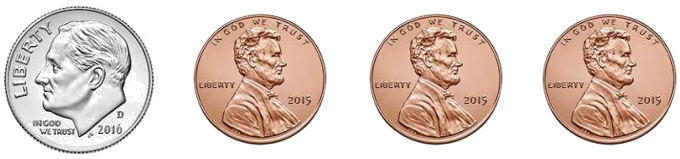	13	0.13
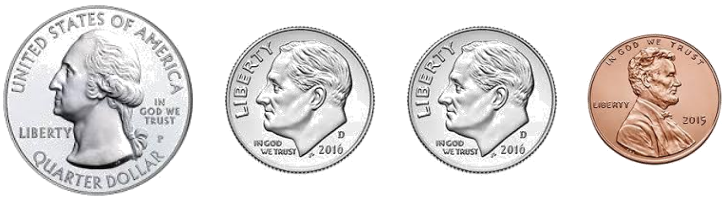	46	0.46
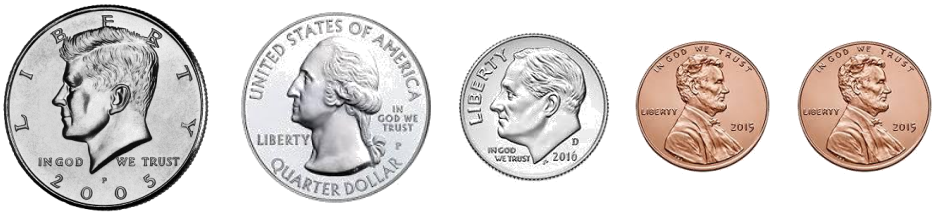	87	0.87