Name:_____ Date:_____

Money

Count the money and complete the table.

Coins	Value in Cents(¢)	Value in Dollars($)
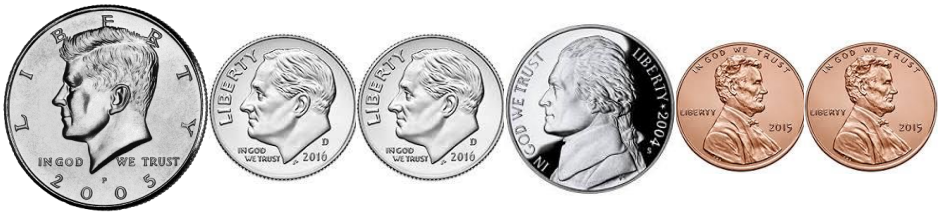		
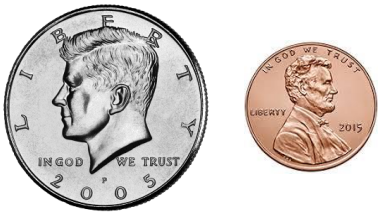		
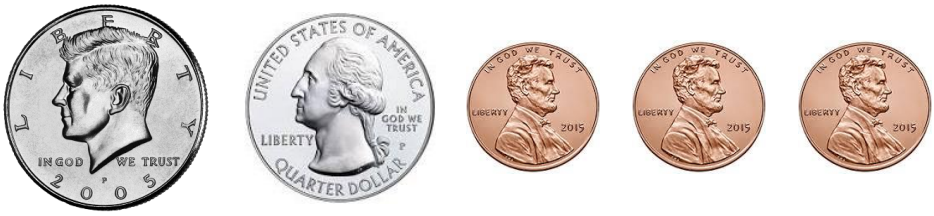		
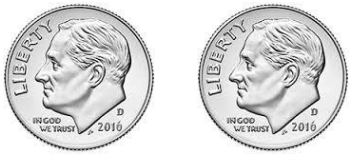		
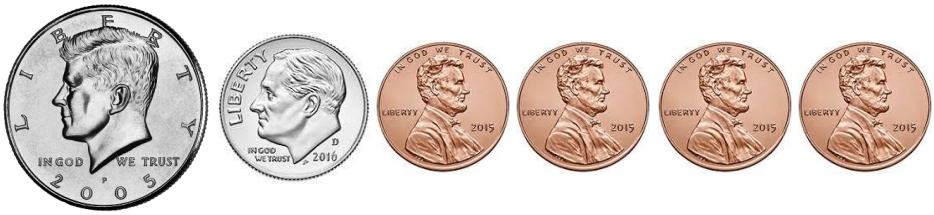		
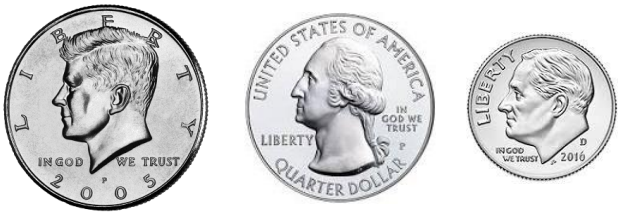		

Name:_____ Date:_____

Money

Count the money and complete the table.

Coins	Value in Cents(¢)	Value in Dollars($)
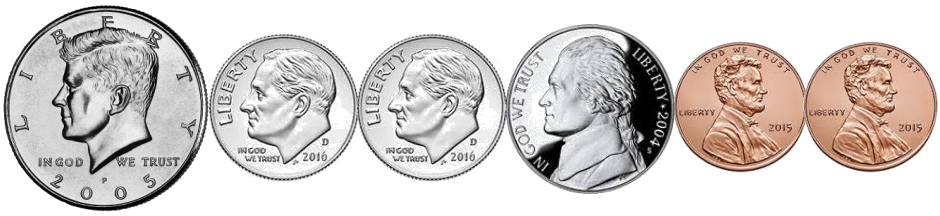	77	0.77
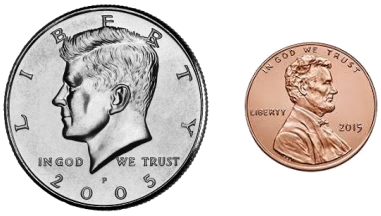	51	0.51
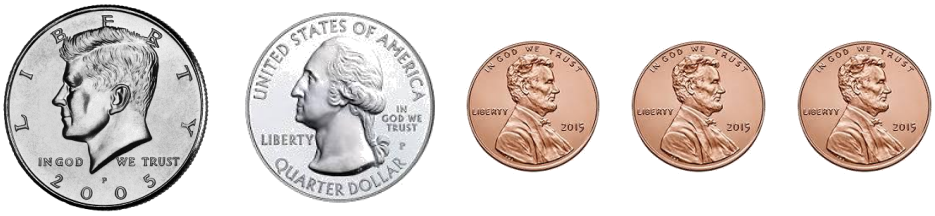	78	0.78
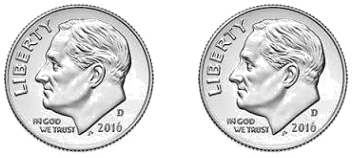	20	0.20
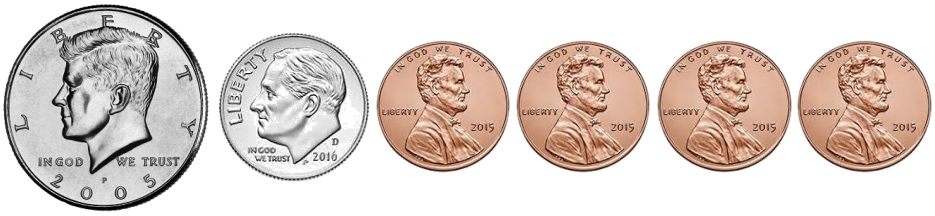	64	0.64
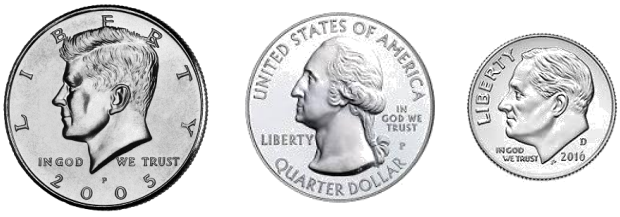	85	0.85