Name:_____ Date:_____

Money

Count the money and complete the table.

Coins	Value in Cents(¢)	Value in Dollars($)
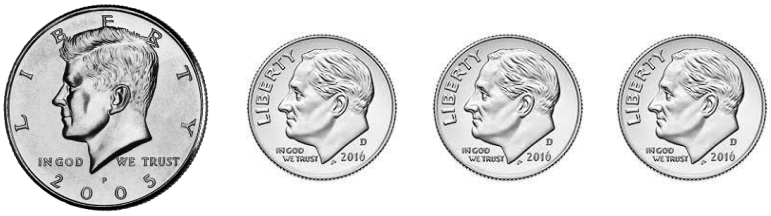		
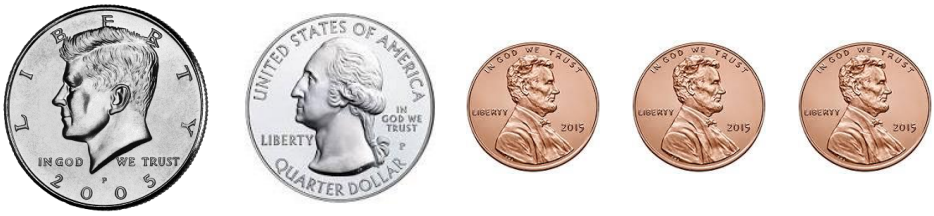		
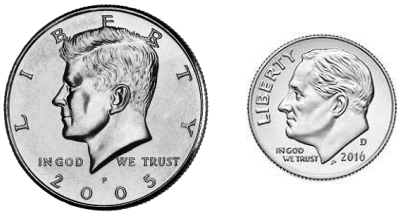		
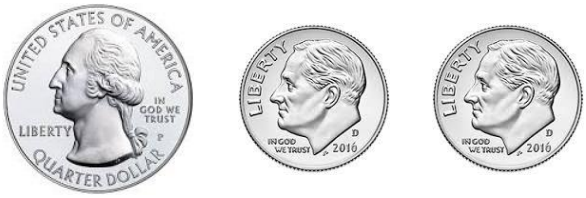		
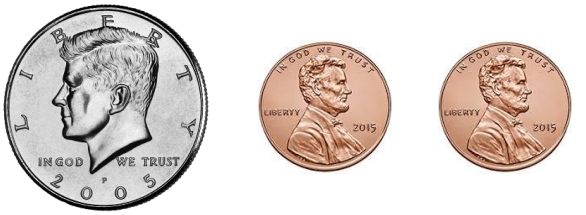		
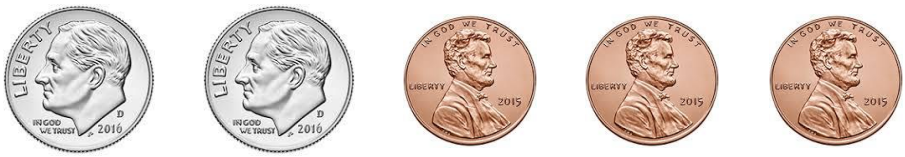		

Name:_____ Date:_____

Money

Count the money and complete the table.

Coins	Value in Cents(¢)	Value in Dollars($)
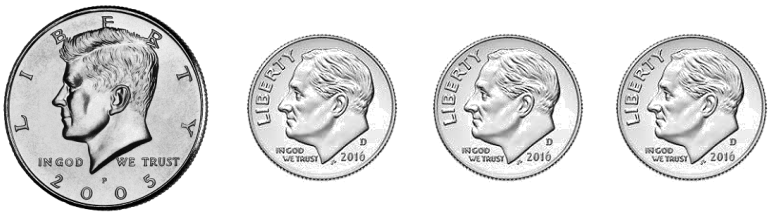	80	0.80
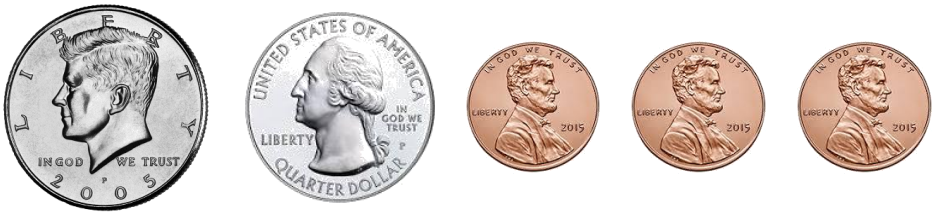	78	0.78
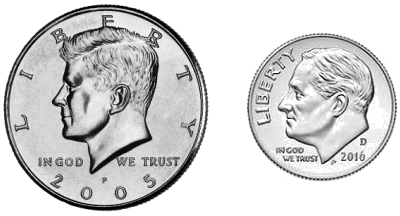	60	0.60
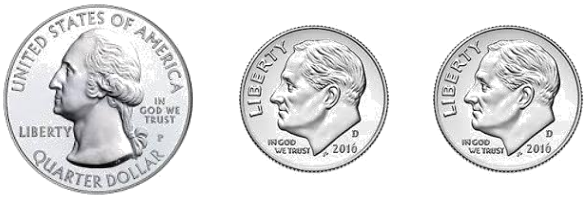	45	0.45
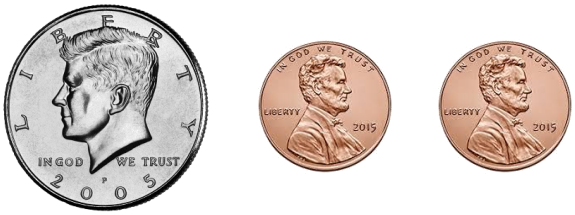	52	0.52
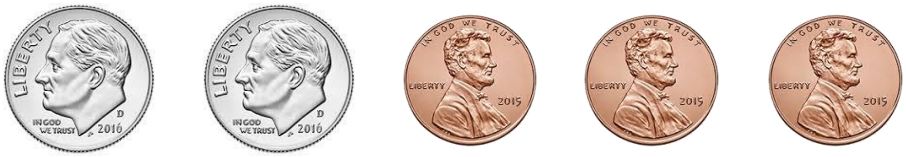	23	0.23