Probability

Name:_____ Date:_____

Spinning Probability

1)

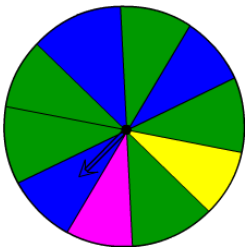

Which two colours is the spinner equally likely to land on?

_____

2)

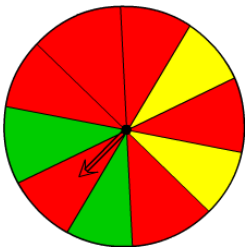

Which colour is the spinner most likely to land on?

_____

3)

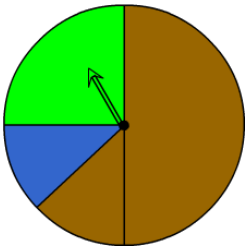

Which colour is the spinner least likely to land on?

_____

4)

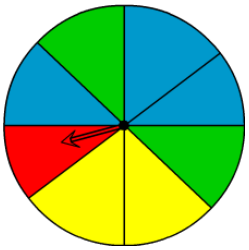

Which colour is the spinner most likely to land on?

_____

5)

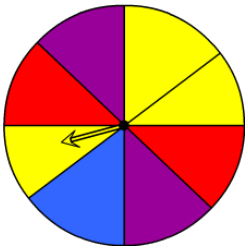

Which colour is the spinner most likely to land on?

_____

6)

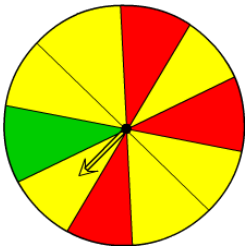

Which colour is the spinner least likely to land on?

_____

7)

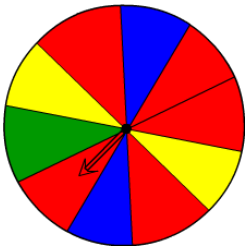

Which colour is the spinner least likely to land on?

_____

8)

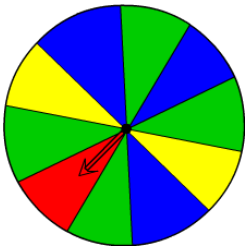

Which colour is the spinner most likely to land on?

_____

9)

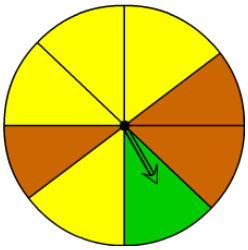

Which colour is the spinner most likely to land on?

_____

10)

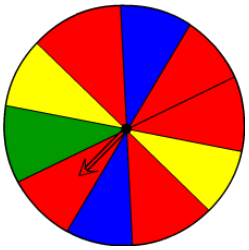

Which two colours is the spinner equally likely to land on?

_____

Probability

Name:_____ Date:_____

Spinning Probability

1)

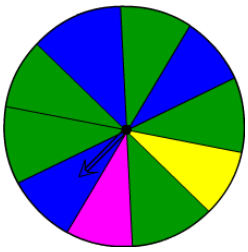

Which two colours is the spinner equally likely to land on?

Pink & Yellow

2)

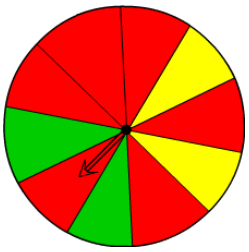

Which colour is the spinner most likely to land on?

Red

3)

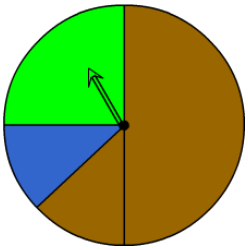

Which colour is the spinner least likely to land on?

Blue

4)

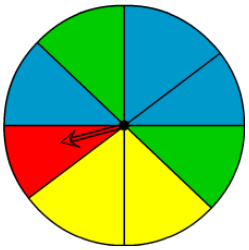

Which colour is the spinner most likely to land on?

Blue

5)

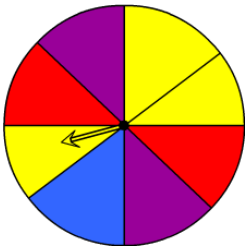

Which colour is the spinner most likely to land on?

Yellow

6)

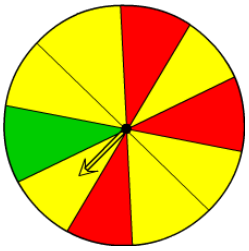

Which colour is the spinner least likely to land on?

Green

7)

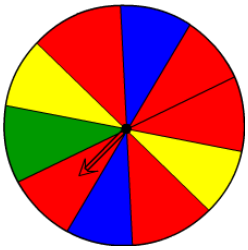

Which colour is the spinner least likely to land on?

Green

8)

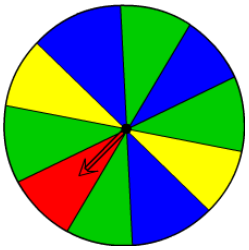

Which colour is the spinner most likely to land on?

Green

9)

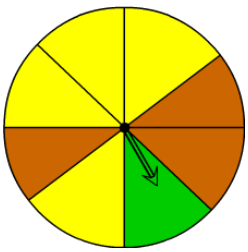

Which colour is the spinner most likely to land on?

Yellow

10)

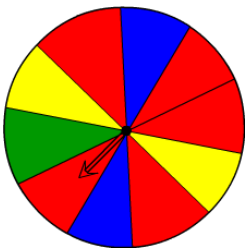

Which two colours is the spinner equally likely to land on?

Yellow & Blue