Name:_____ Date:_____

Ratio: Part to Part

Write the ratio of cans to ice creams.

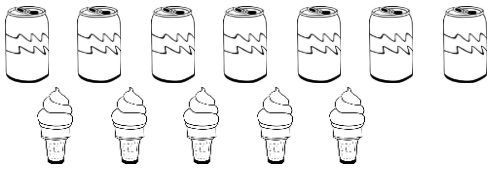
_____

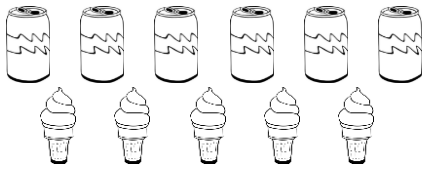
_____

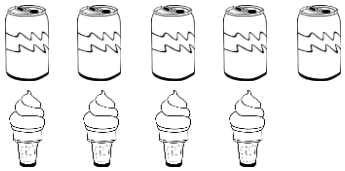
_____

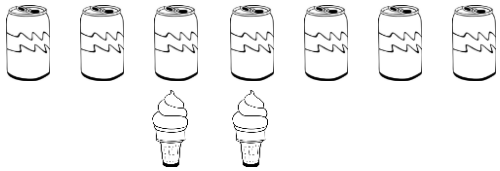
_____

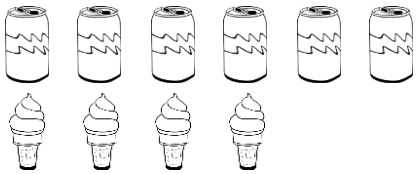
_____

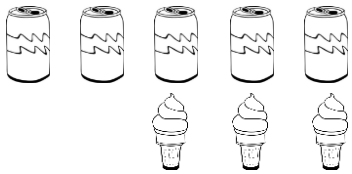
_____

Find each ratio and simplify, if necessary.

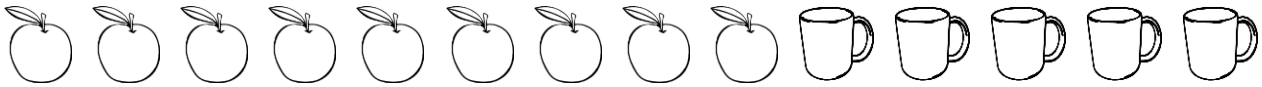

The Ratio of 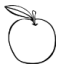 to 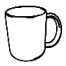 = _____ = _____

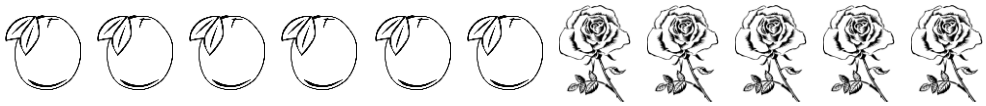

The Ratio of 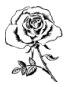 to 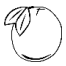 = _____ = _____

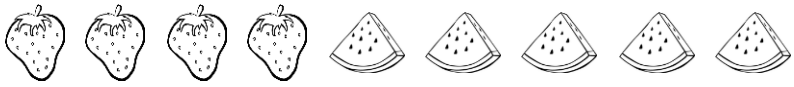

The Ratio of 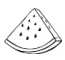 to 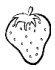 = _____ = _____

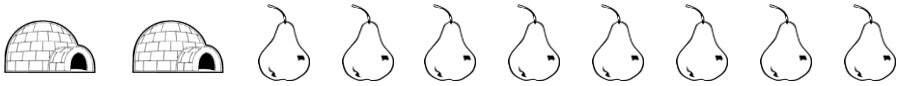

The Ratio of 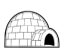 to 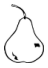 = _____ = _____

Name:_____ Date:_____

Ratio: Part to Part

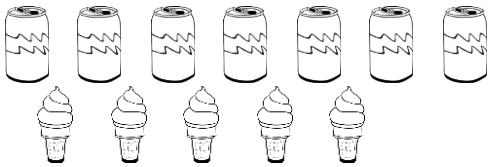

Write the ratio of cans to ice creams.

7 : 5

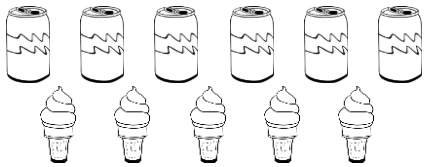

6 : 5

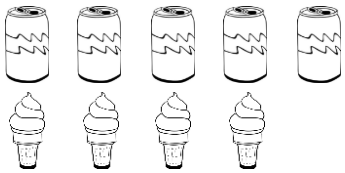

5 : 4

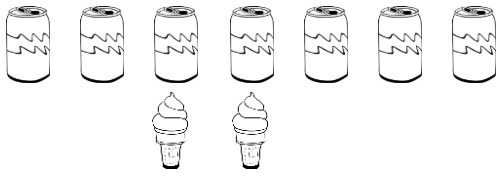

7 : 2

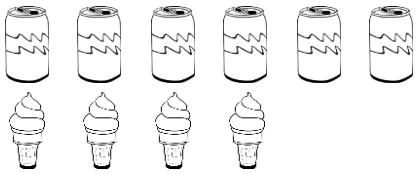

6 : 4

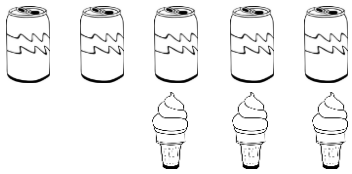

5 : 3

Find each ratio and simplify, if necessary.

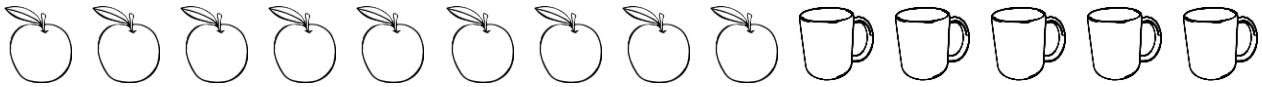

The Ratio of 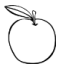 to 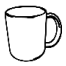 = **9 to 5**

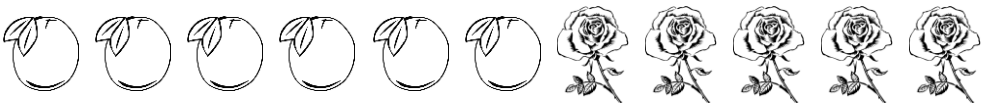

The Ratio of 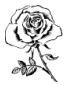 to 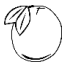 = **5 to 6**

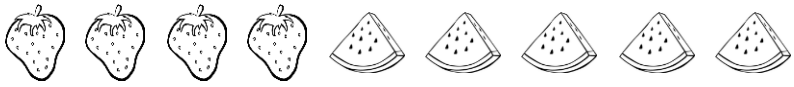

The Ratio of 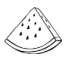 to 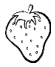 = **5 to 4**

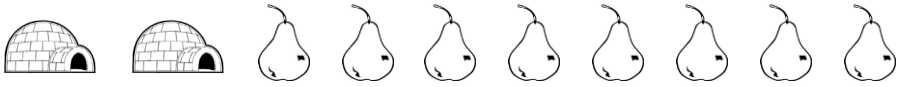

The Ratio of 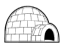 to 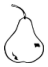 = **2 to 8** = **1 to 4**