Roman Numerals

Name:_____ Date:_____

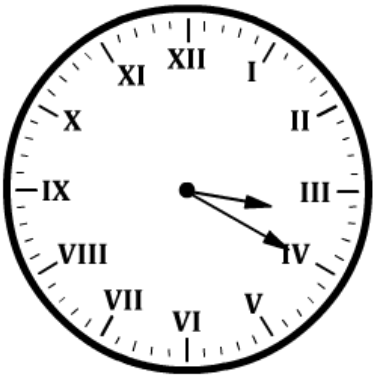

Write the time shown on each clock.

3:20

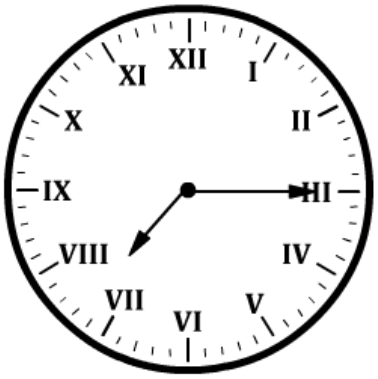

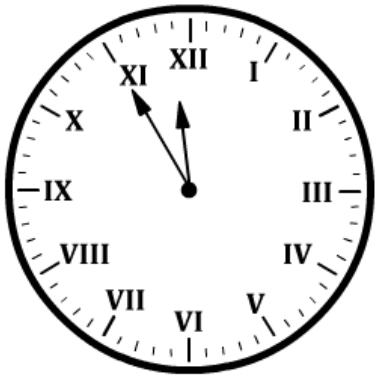

Draw the hours and minutes hand for the given time.

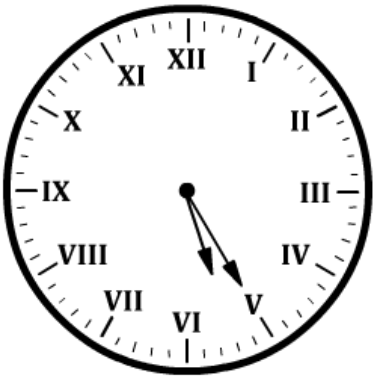

5:25

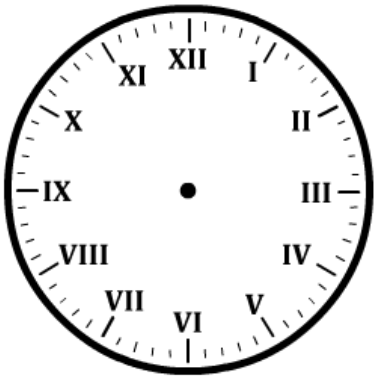

10:00

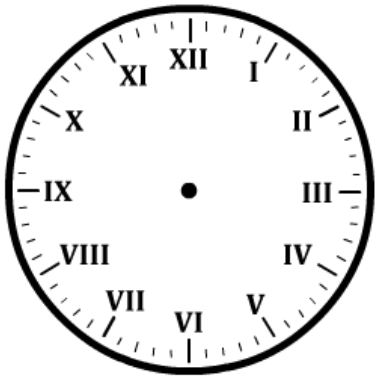

4:40

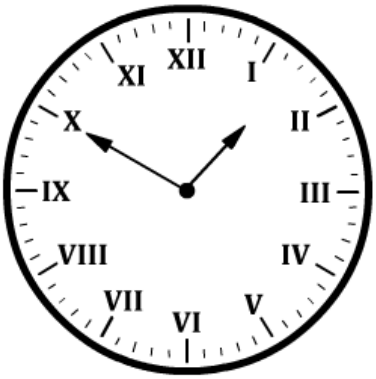

Draw the hand five minutes more than the given time.

1:45

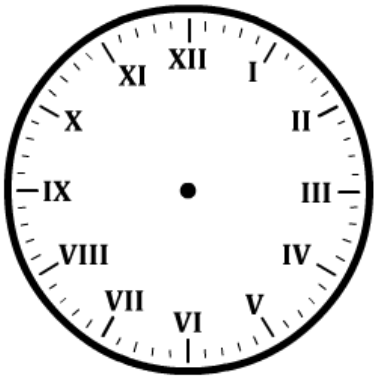

6:40

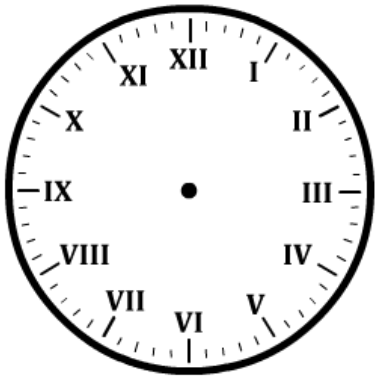

2:05

Roman Numerals

Name:_____ Date:_____

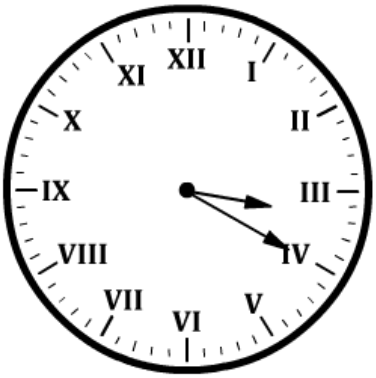

Write the time shown on each clock.

3:20

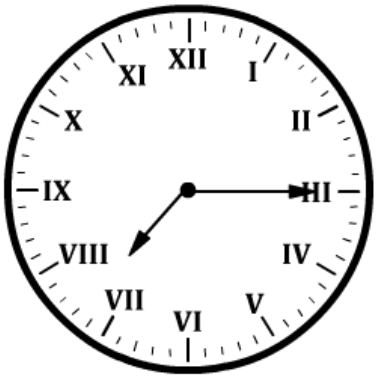

7:15

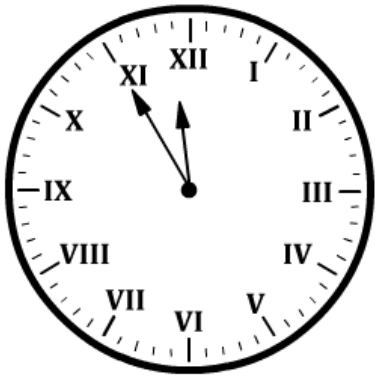

11:55

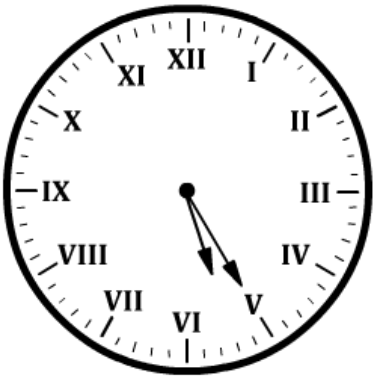

Draw the hours and minutes hand for the given time.

5:25

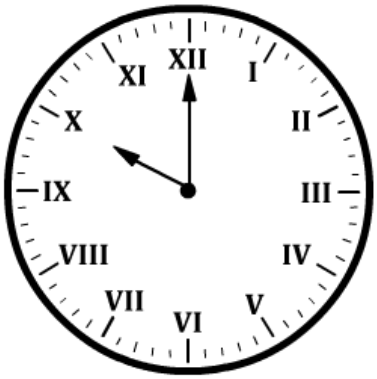

10:00

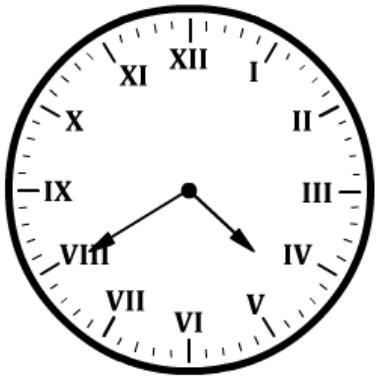

4:40

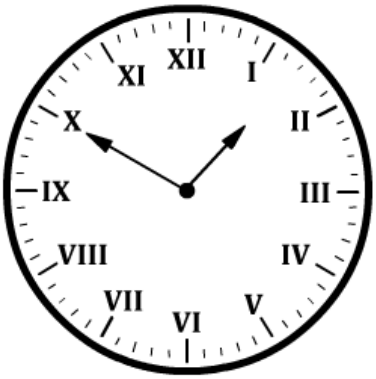

Draw the hand five minutes more than the given time.

1:45

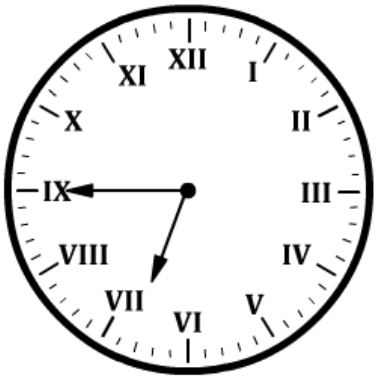

6:40

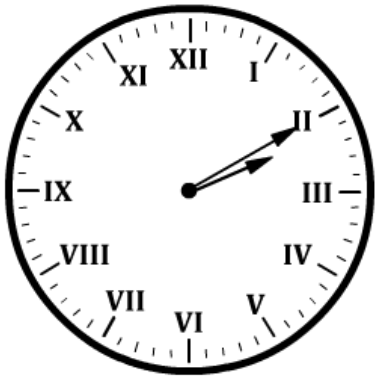

2:05