Name:_____ Date:_____

# Subtraction on Number Line

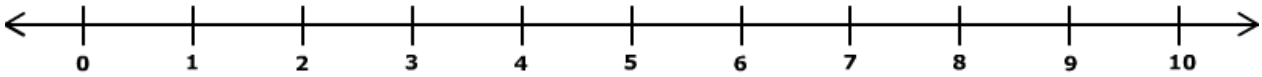

Use the number line to solve the problems.

4 - 3 =

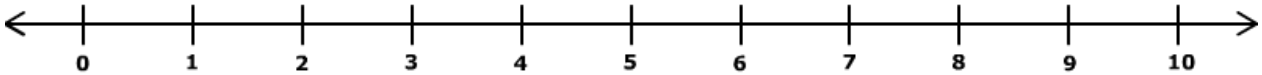


3 - 3 =

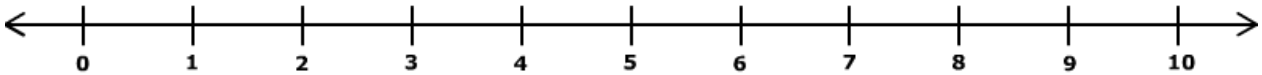


5 - 2 =

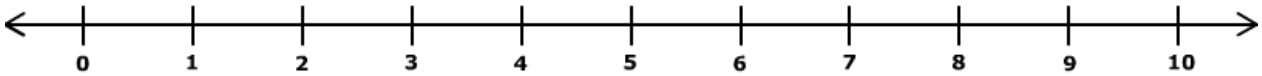


4 - 4 =

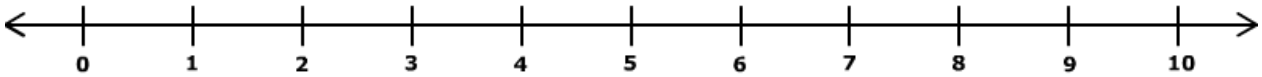


4 - 1 =

Name:_____ Date:_____

# Subtraction on Number Line

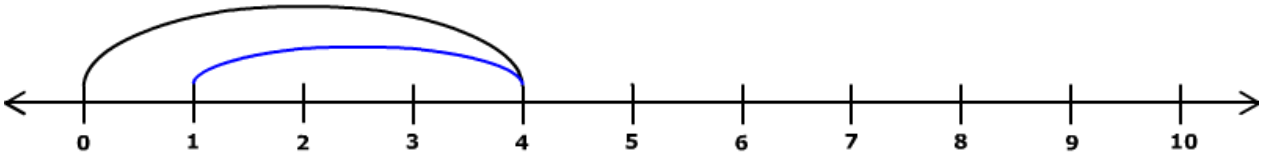

Use the number line to solve the problems.

4 - 3 = 1

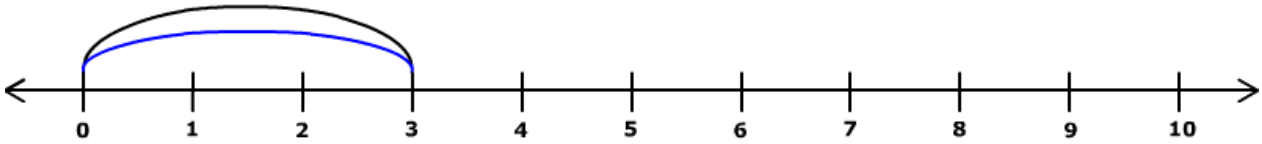


3 - 3 = 0

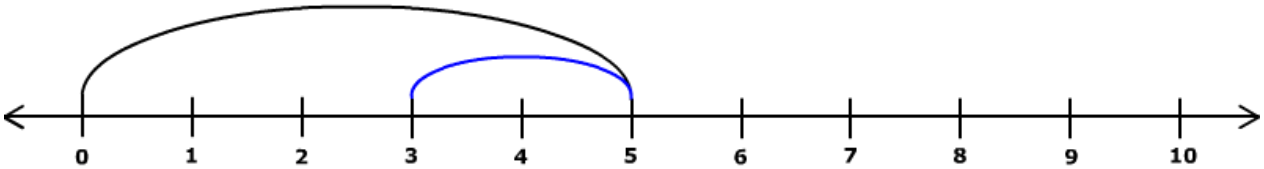


5 - 2 = 3

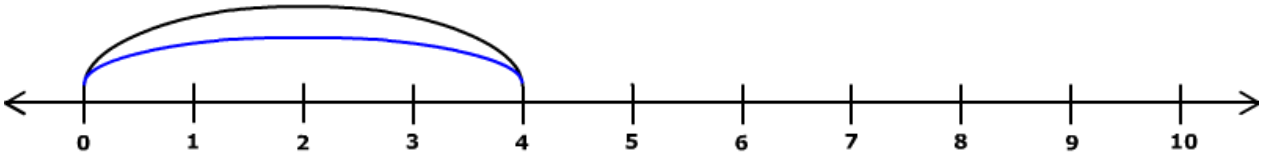


4 - 4 = 0

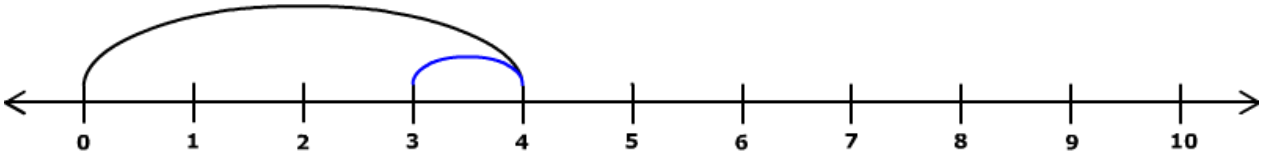


4 - 1 = 3