Name:_____ Date:_____

Subtract and write the answer in the box.

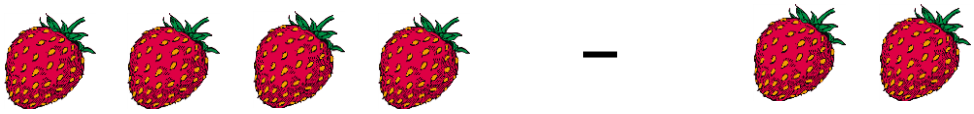

_

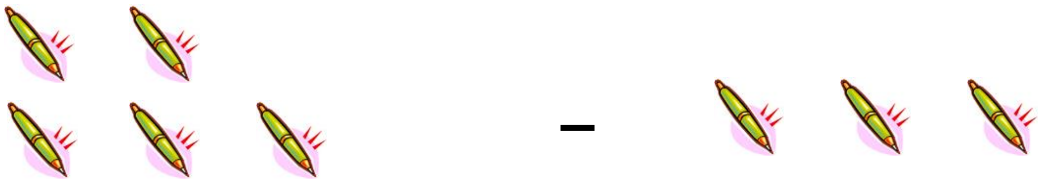

_

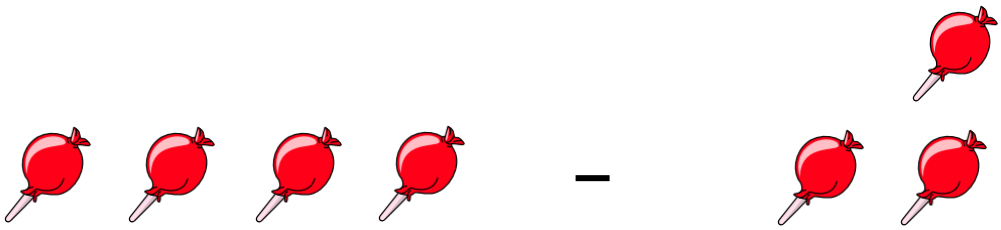

_

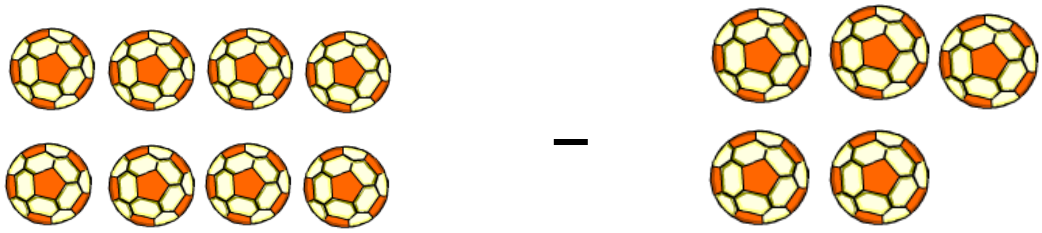

_

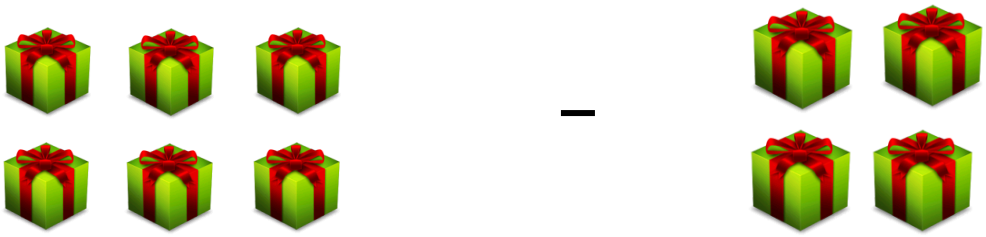

_

Name:_____ Date:_____

Subtract and write the answer in the box.

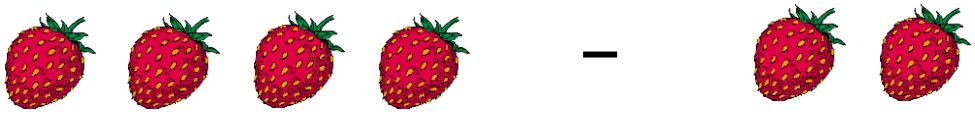

– 2

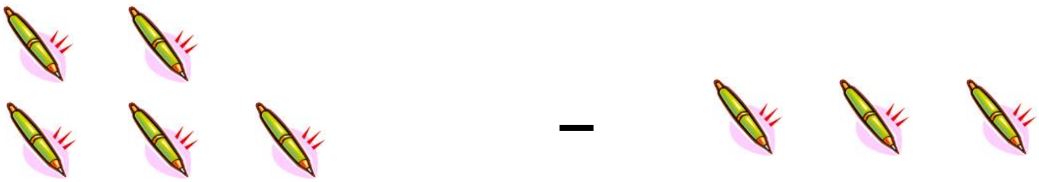

– 2

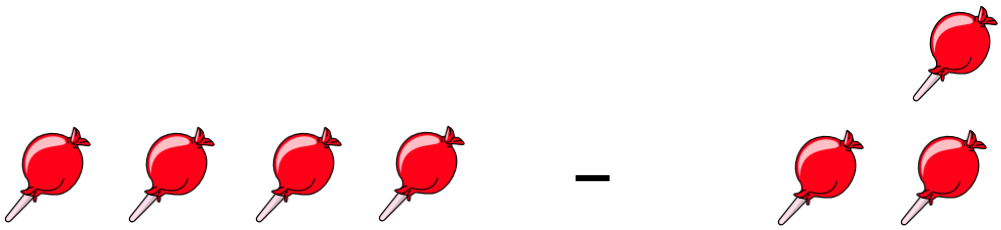

– 1

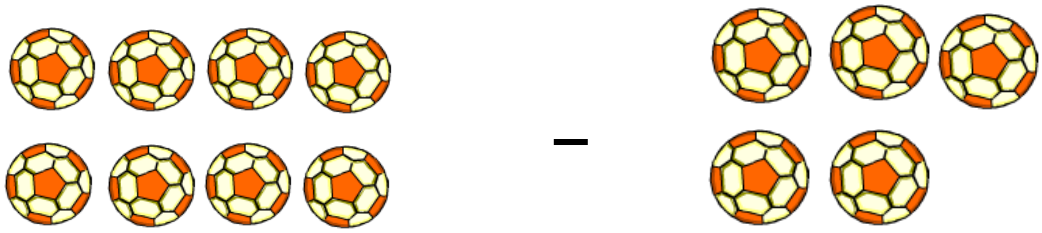

– 3

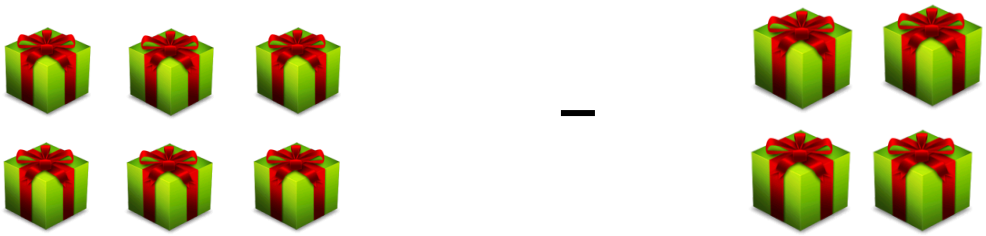

– 2