Name:_____ Date:_____

Subtraction

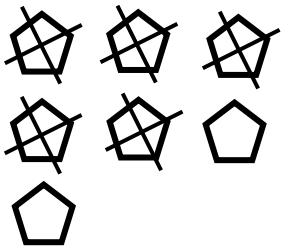

7 – 5 = 2

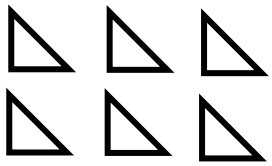

6 – 3 = ____

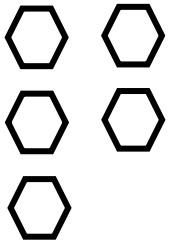

5 – 2 = ____

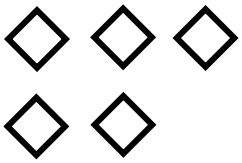

5 – 3 = ____

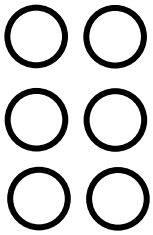

6 – 6 = ____

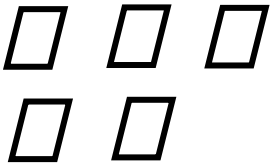

5 – 1 = ____

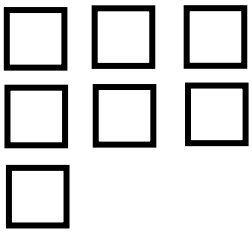

7 – 3 = ____

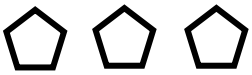

3 – 1 = ____

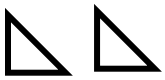

2 – 1 = ____

Name:_____ Date:_____

Subtraction

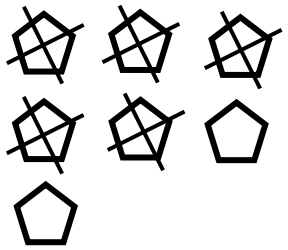

7 – 5 = 2

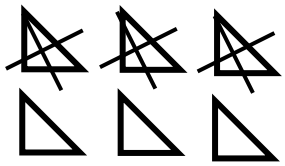

6 – 3 = 3

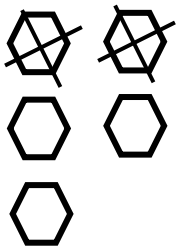

5 – 2 = 3

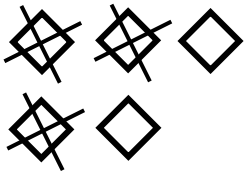

5 – 3 = 2

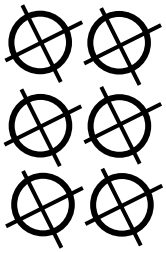

6 – 6 = 0

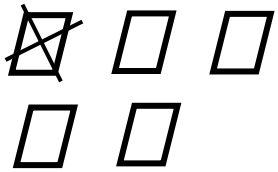

5 – 1 = 4

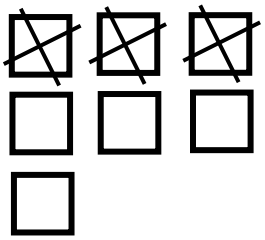

7 – 3 = 4

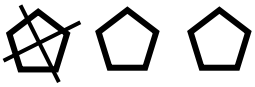

3 – 1 = 2

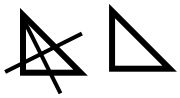

2 – 1 = 1