Temperature

Name:_____ Date:_____

Choose the appropriate thermometer for each problem.

1) Which thermometer represents the temperature 17°?

2) Which thermometer represents the temperature 38°?

3) Which thermometer represents the temperature 19°?

4) Which thermometer represents the temperature 14°?

5) Which thermometer represents the temperature 7°?

6) Which thermometer represents the temperature 22°?

7) Which thermometer represents the temperature 46°?

8) Which thermometer represents the temperature 29°?

a)
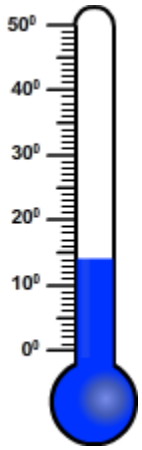

b)
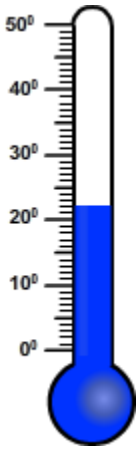

c)
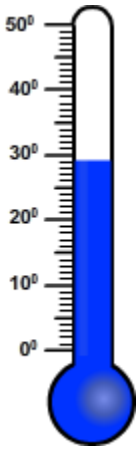

d)
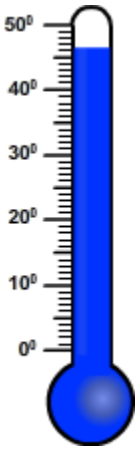

e)
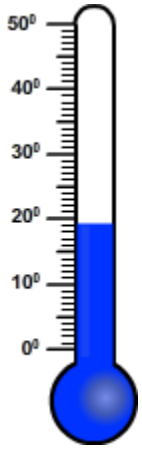

f)
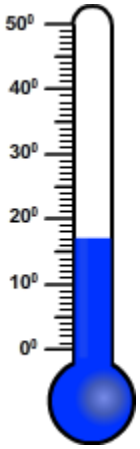

g)
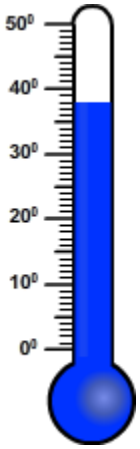

h)
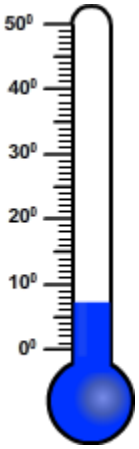

Temperature

Name:_____ Date:_____

Choose the appropriate thermometer for each problem.

1) Which thermometer represents the temperature 17°? f

2) Which thermometer represents the temperature 38°? g

3) Which thermometer represents the temperature 19°? e

4) Which thermometer represents the temperature 14°? a

5) Which thermometer represents the temperature 7°? h

6) Which thermometer represents the temperature 22°? b

7) Which thermometer represents the temperature 46°? d

8) Which thermometer represents the temperature 29°? c

a)
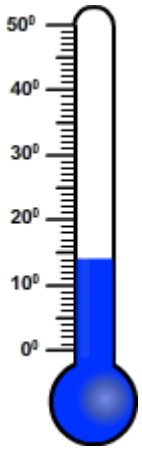

b)
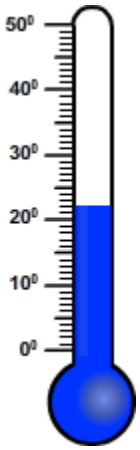

c)
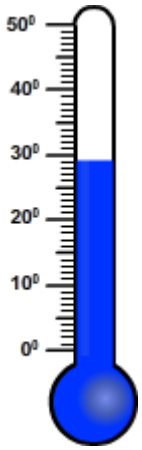

d)
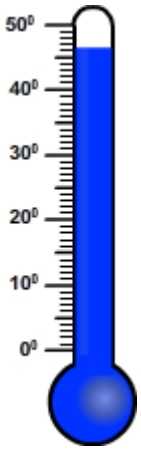

e)
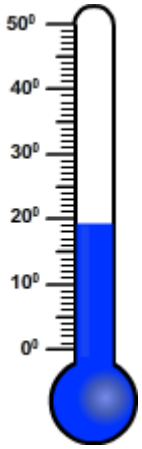

f)
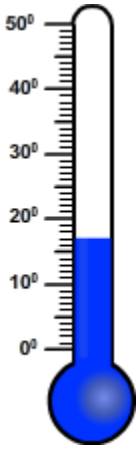

g)
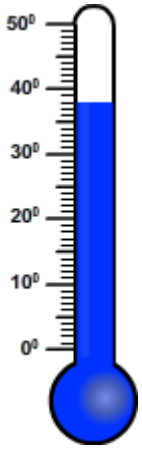

h)
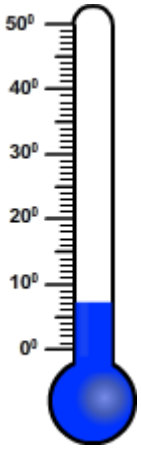