Name:_____ Date:_____

Liquid Measurements

1. 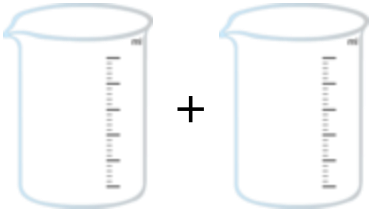
1.5 litres + 500 ml = _____ litres

2. 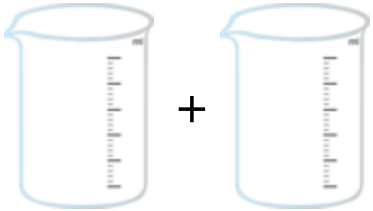
700 ml + 500 ml = _____ litres

3. 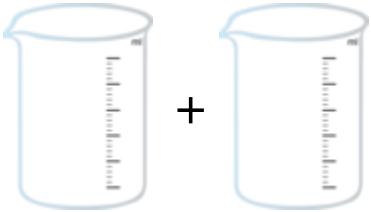
250 ml + 250 ml = _____ ml

4. 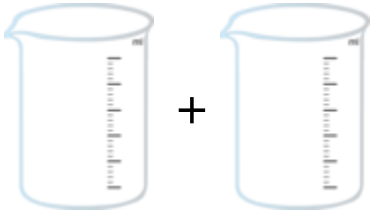
700 ml + 100 ml = _____ ml

5. 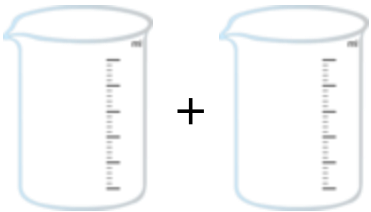
170 ml + 750 ml = _____ ml

6. 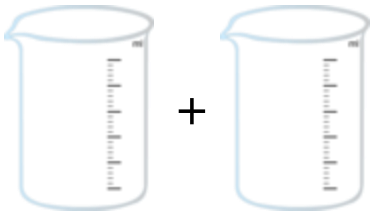
110ml + 30 ml = _____ ml

7. 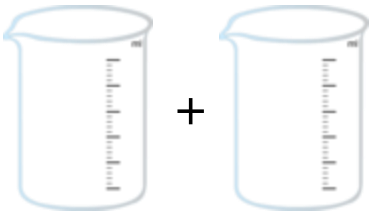
1.2 litres + 400 ml = _____ litres

8. 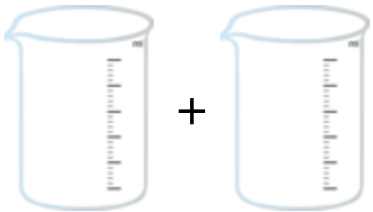
620 ml + 140 ml = _____ ml

9. 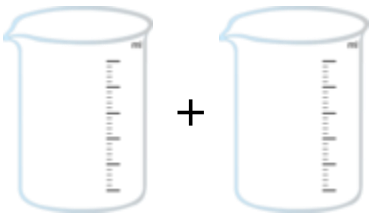
340 ml + 30 ml = _____ ml

10. 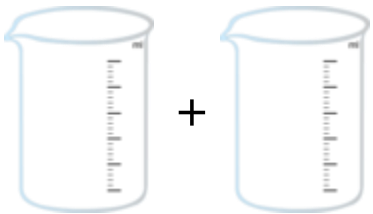
1.7 liters + 220 ml = _____ litres

Name:_____ Date:_____

Liquid Measurements

1. 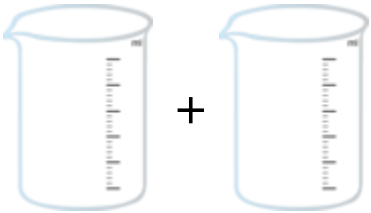
1.5 liters + 500 ml = 2 litres

2. 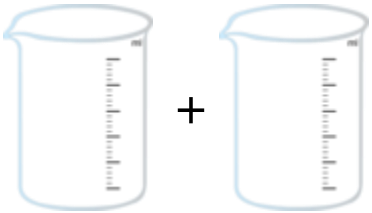
700ml + 500ml = 1.2 litres

3. 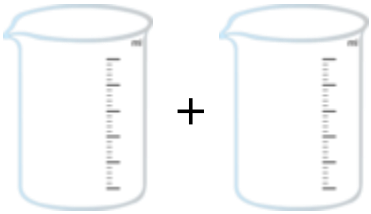
250 ml + 250 ml = 500 ml

4. 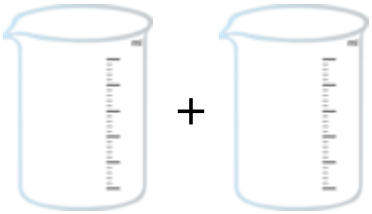
700 ml + 100 ml = 800 ml

5. 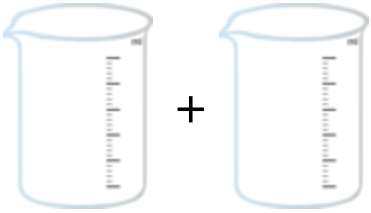
150ml + 750 ml = 900 ml

6. 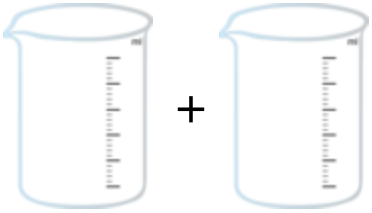
110 ml + 30 ml = 140 ml

7. 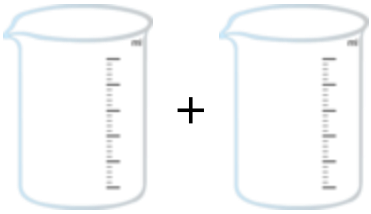
1.2 litres + 400 ml = 1.6 litres

8. 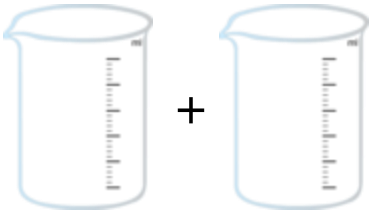
620 ml + 140 ml = 760 ml

9. 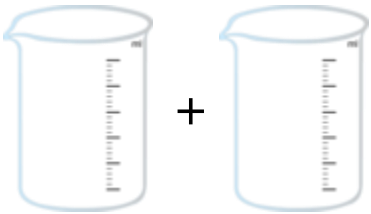
340 ml + 30 ml = 370 ml

10. 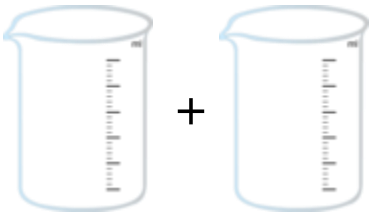
1.7 liters + 220 ml = 1.92 litres