Name:_____ Date:_____

Liquid Measurements

1. 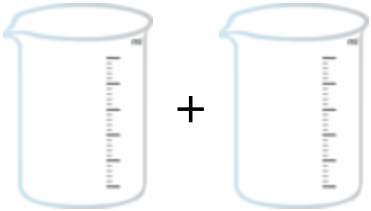
600 ml + 500 ml = _____ litres

2. 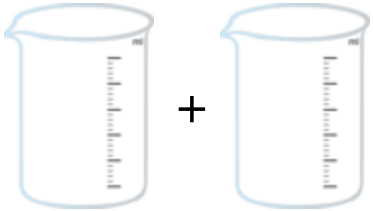
200 ml + 420 ml = _____ ml

3. 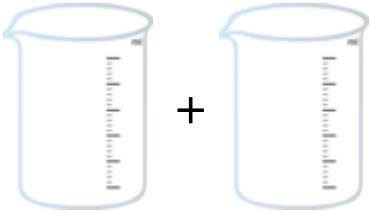
330 ml + 330 ml = _____ ml

4. 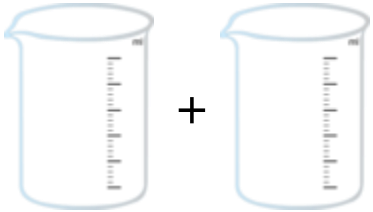
20 ml + 70 ml = _____ ml

5. 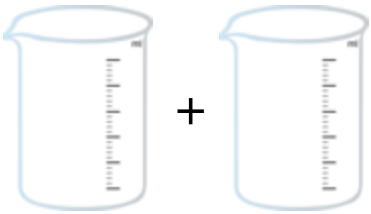
1.4 liitres + 300 ml = _____ litres

6. 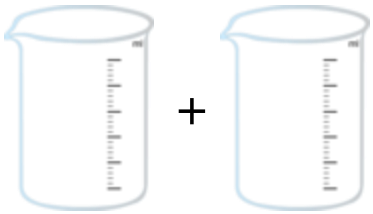
170 ml + 160 ml = _____ ml

7. 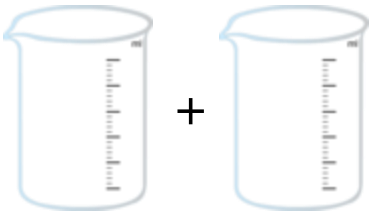
1.3 litres + 700 ml = _____ litres

8. 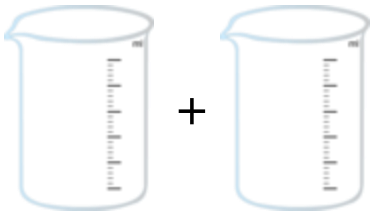
40 ml + 20 ml = _____ litres

9. 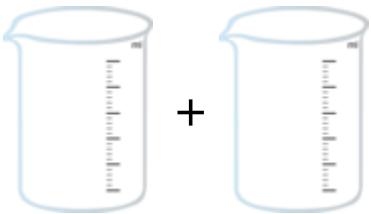
190 ml + 640 ml = _____ ml

10. 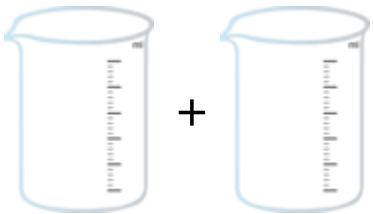
500 ml + 500 ml = _____ litre

Name:_____ Date:_____

Liquid Measurements

1. 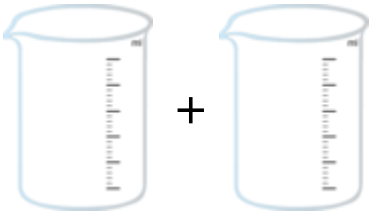
600 ml + 500 ml = 1.1 litres

2. 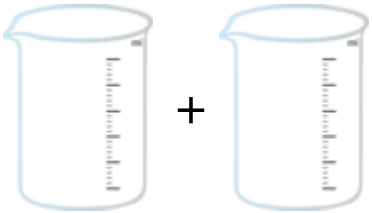
200 ml + 420 ml = 620 ml

3. 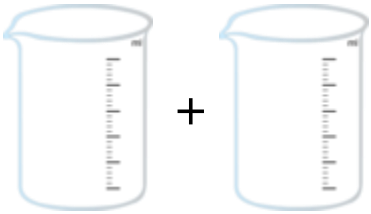
330 ml + 330 ml = 660 ml

4. 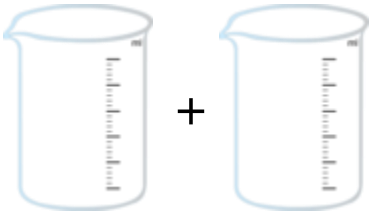
20 ml + 70 ml = 90 ml

5. 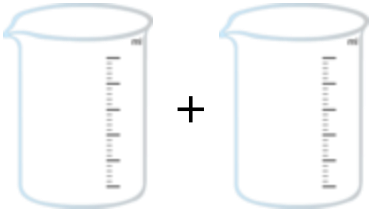
1.4 liitres + 300 ml = 1.7 litres

6. 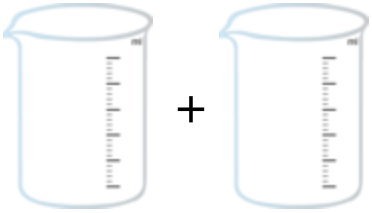
170 ml + 160 ml = 330 ml

7. 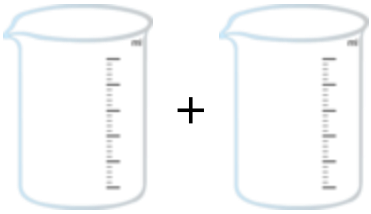
1.3 litres + 700 ml = 2 litres

8. 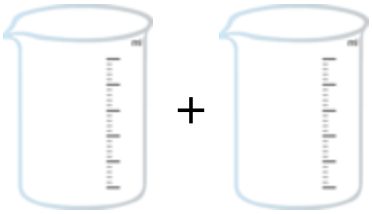
40 ml + 20 ml = 60 ml

9. 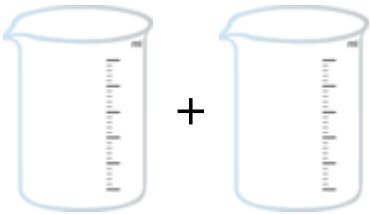
190 ml + 640 ml = 830 ml

10. 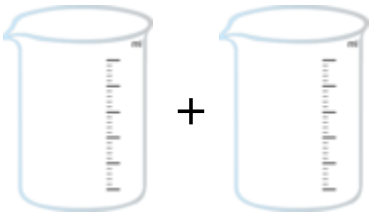
500 ml + 500 ml = 1 litre