Which Holds More?

Name:_____ Date:_____

Circle the set that holds more.

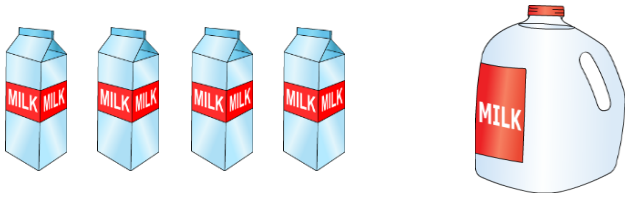

4 quarts = 1 gallon

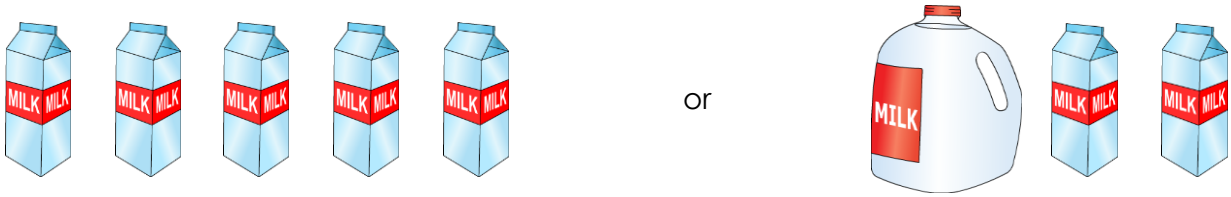

or

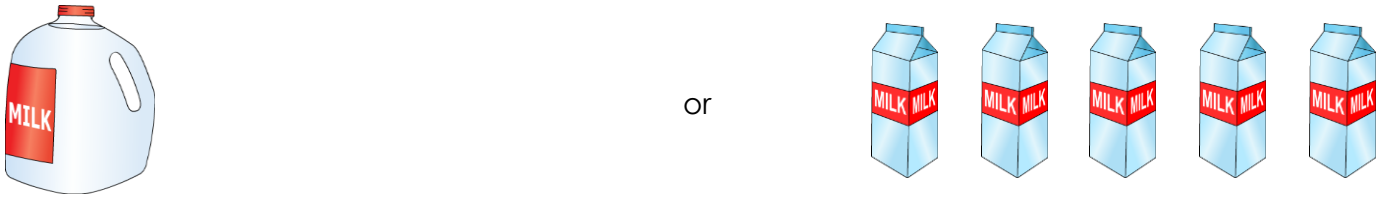

or

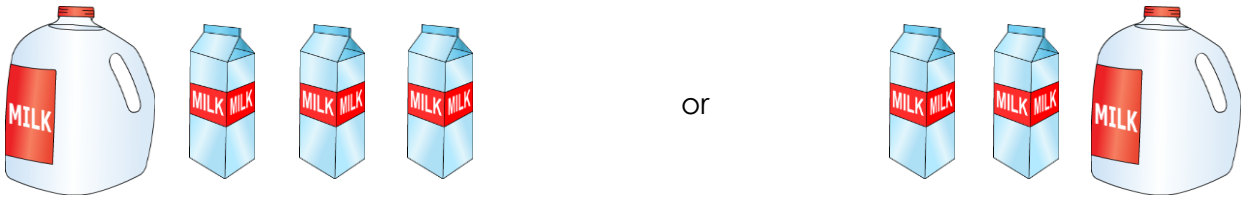

or

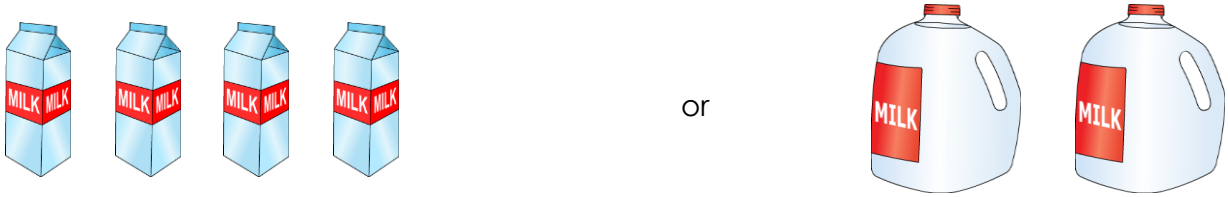

or

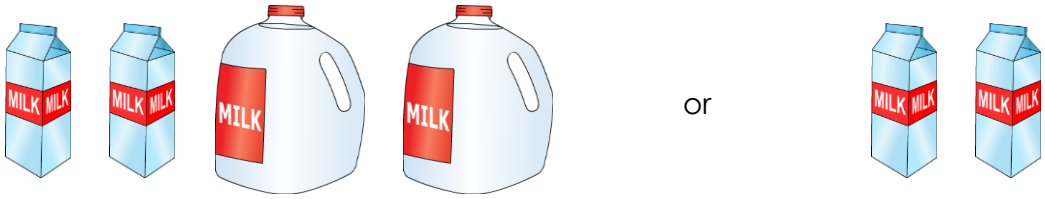

or

Which Holds More?

Name:_____ Date:_____

Circle the set that holds more.

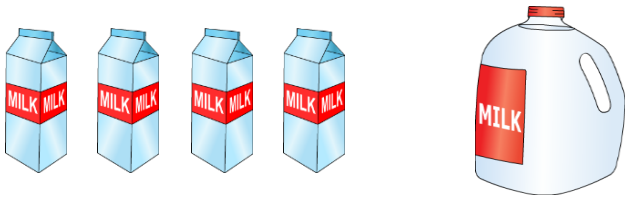

4 quarts = 1 gallon

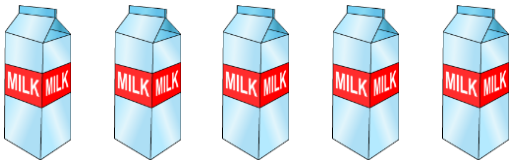

or

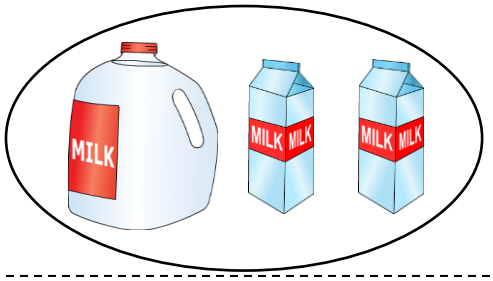

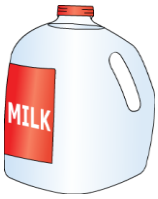

or

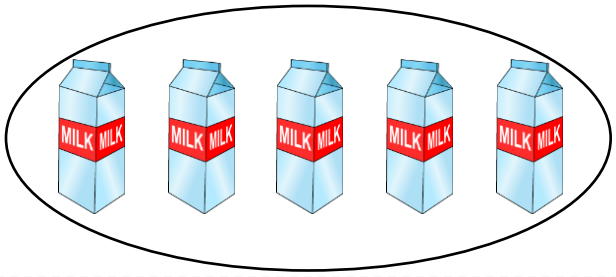

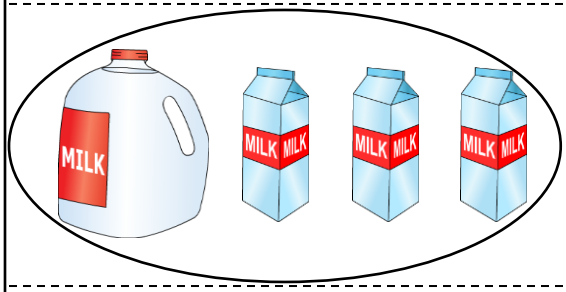

or

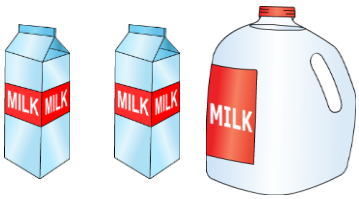

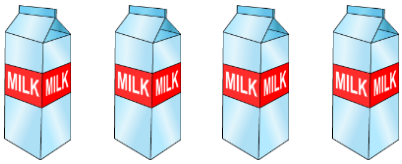

or

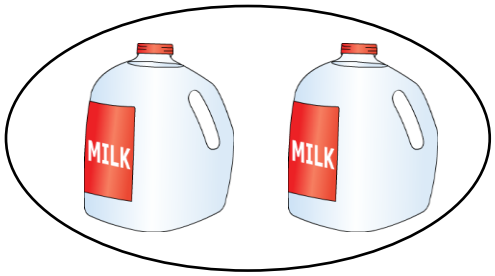

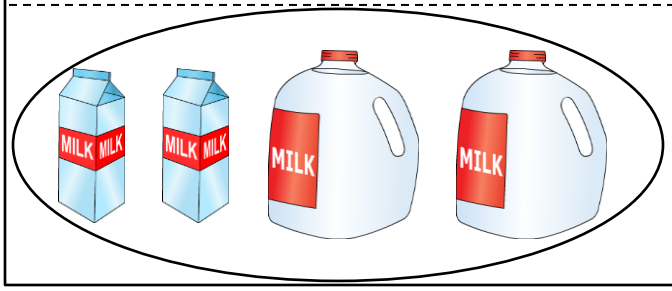

or

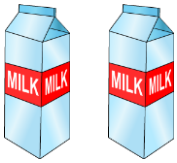