Which Holds More?

Name:_____ Date:_____

Circle the set that holds more.

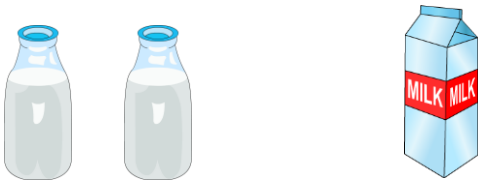

2 pints = 1 quart

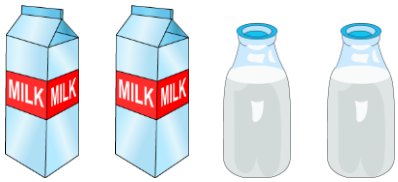

or

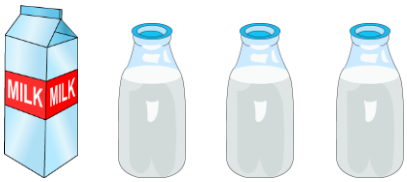

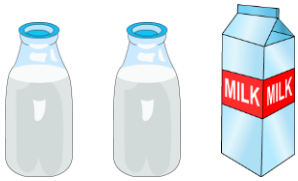

or

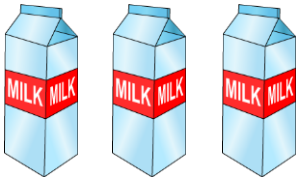

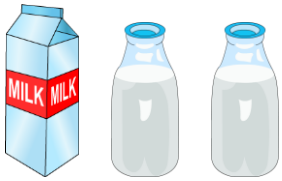

or

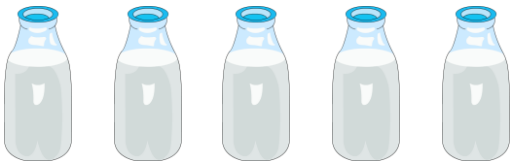

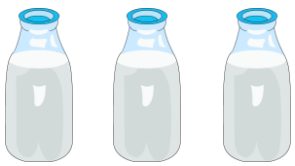

or

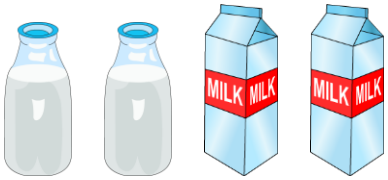

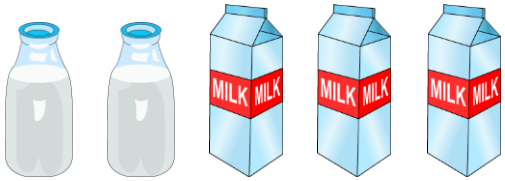

or

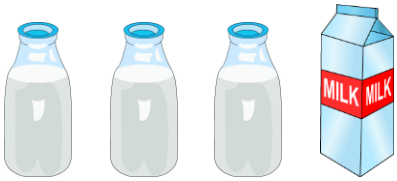

Which Holds More?

Name:_____ Date:_____

Circle the set that holds more.

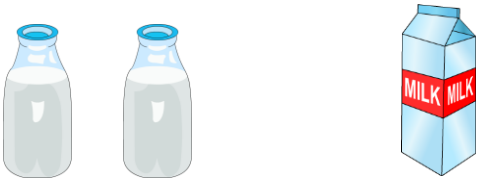

2 pints = 1 quart

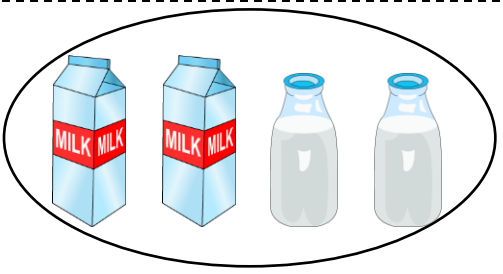

or

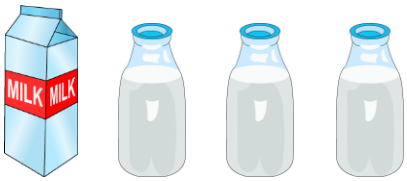

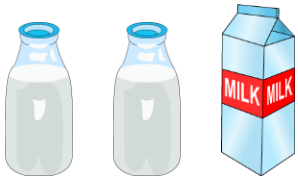

or

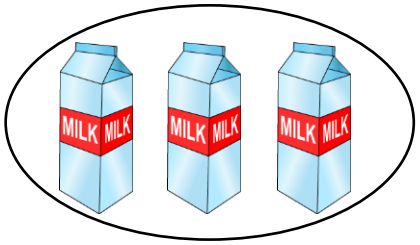

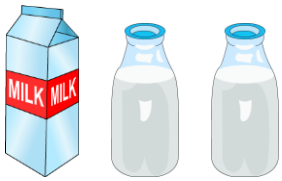

or

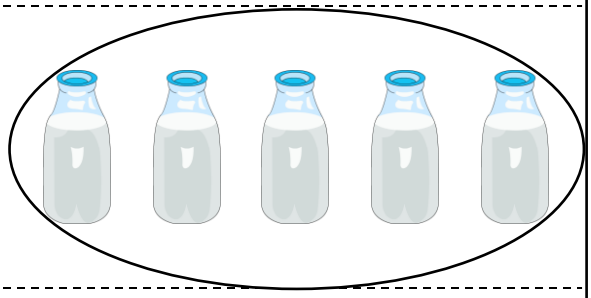

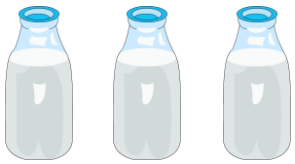

or

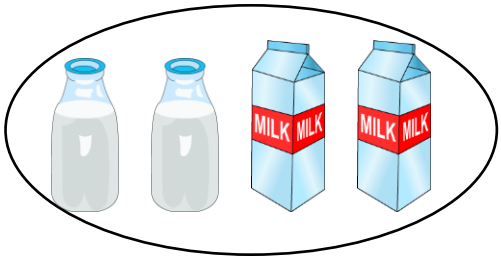

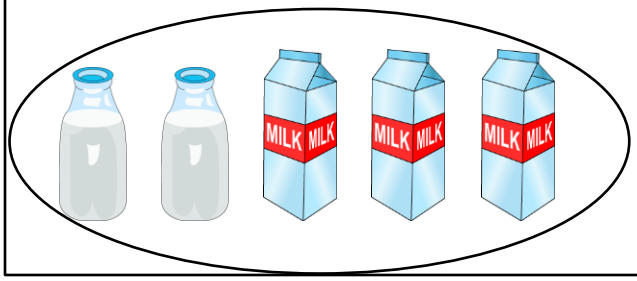

or

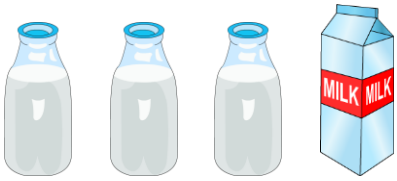