Name:_____ Date:_____

Measure each object and write down its length.

1)	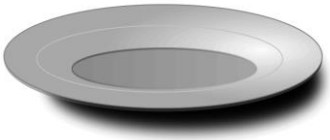	_____ inches
2)	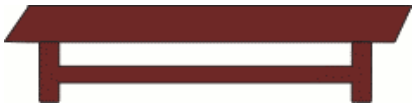	_____ inches
3)	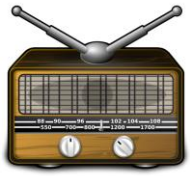	_____ inches
4)	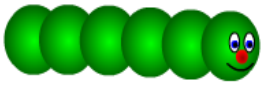	_____ inches
5)	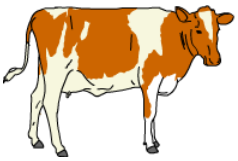	_____ inches

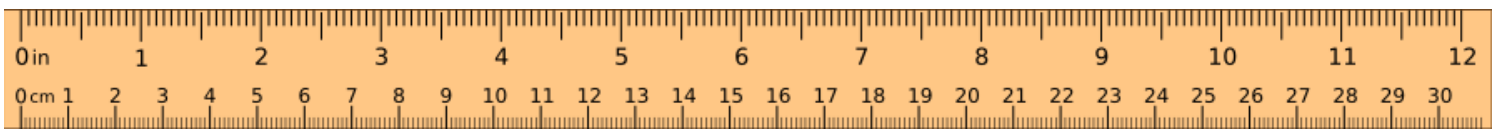

Name:_____ Date:_____

Measure each object and write down its length.

1)	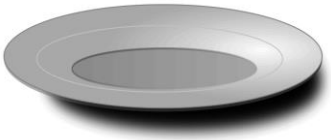	2.6 inches
2)	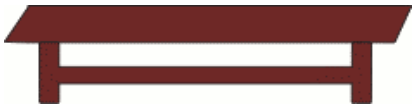	3.4 inches
3)	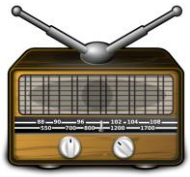	1.5 inches
4)	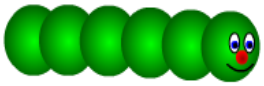	2.2 inches
5)	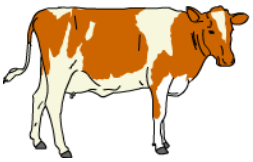	2 inches

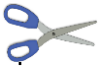

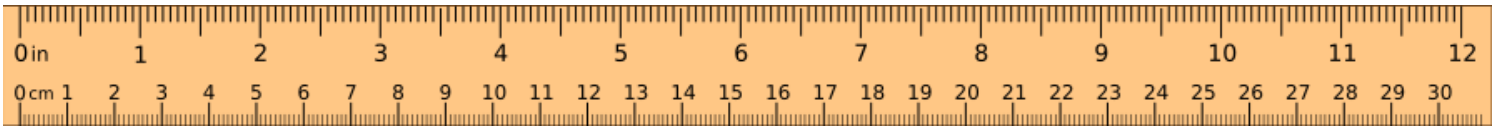