Comparing Weight

Name:_____ Date:_____

Write the >,<,= in the boxes by comparing.

1.

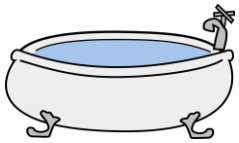

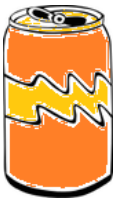

2.

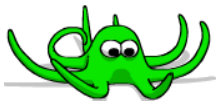

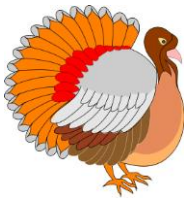

3.

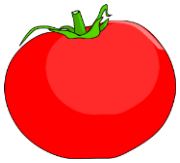

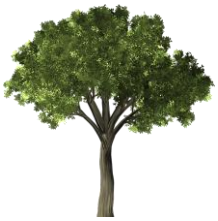

4.

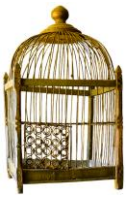

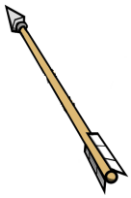

5.

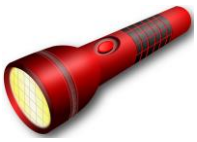

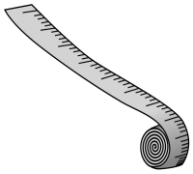

6.

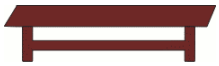

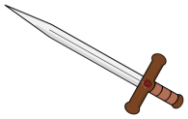

7.

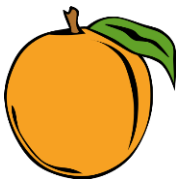

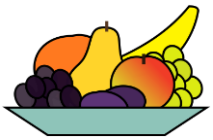

8.

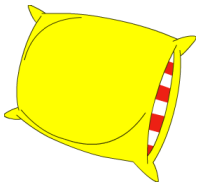

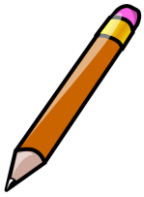

Comparing Weight

Name:_____ Date:_____

Write the >,<,= in the boxes by comparing.

1.

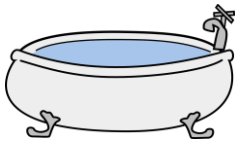

>

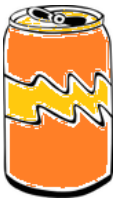

2.

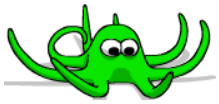

<

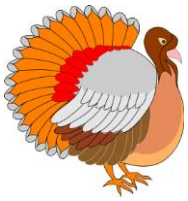

3.

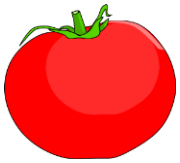

<

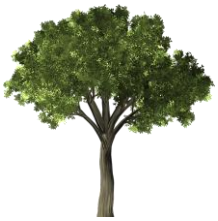

4.

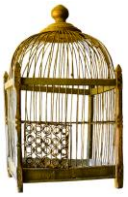

>

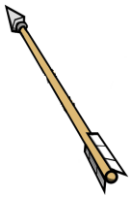

5.

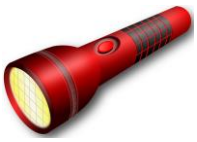

>

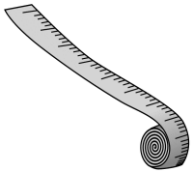

6.

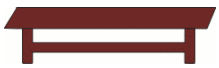

>

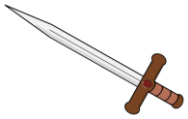

7.

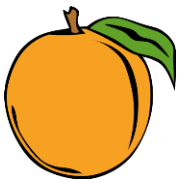

<

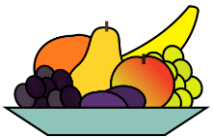

8.

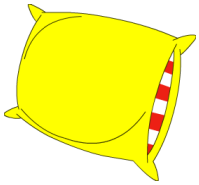

>

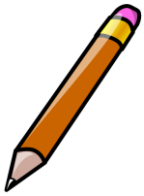