Name:_____ Date:_____

Measuring weight

Write answers in lb

1.	2.	3.	4.	5.	6.
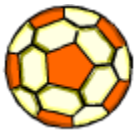	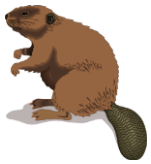	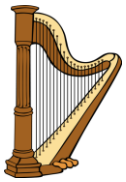	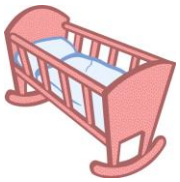	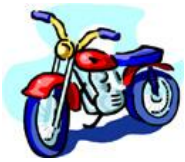	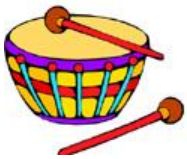
16 lb	44 lb	80 lb	50 lb	400 lb	20 lb

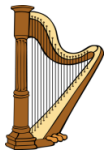 + 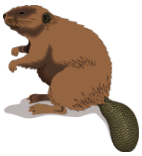	
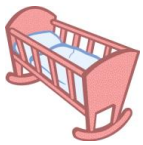 + 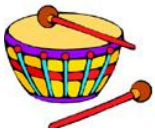	
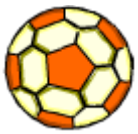 + 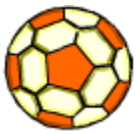	
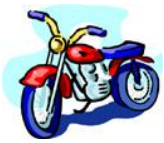 + 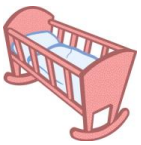	
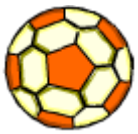 + 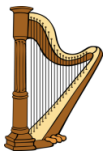	
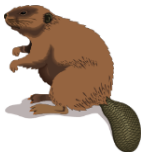 + 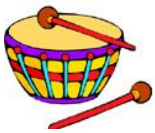	

Name:_____ Date:_____

Measuring weight

Write answers in lb

1.	2.	3.	4.	5.	6.
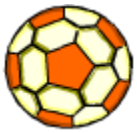	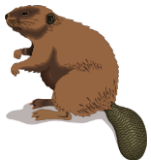	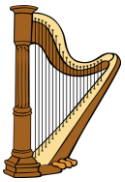	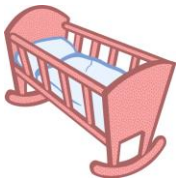	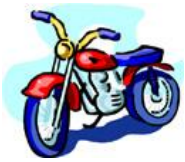	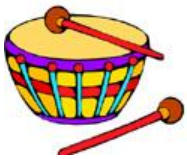
16 lb	44 lb	80 lb	50 lb	400 lb	20 lb

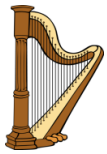	+	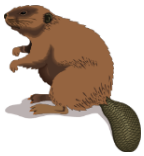	80 lb	+	44 lb	= 124 lb
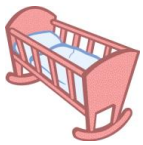	+	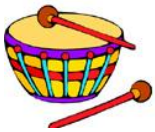	50 lb	+	20 lb	= 70 lb
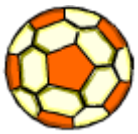	+	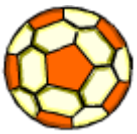	16 lb	+	16 lb	= 32 lb
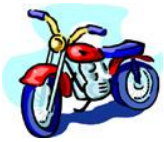	+	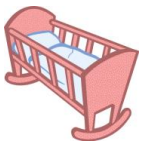	400 lb	+	50 lb	= 450 lb
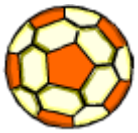	+	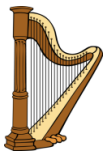	16 lb	+	80 lb	= 96 lb
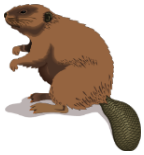	+	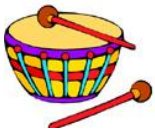	44 lb	+	20 lb	= 64 lb