Name:_____ Date:_____

Elapsed Time

Complete the table by writing the time shown on the clocks and then write the elapsed time.

Start Time	End time	Elapsed Time
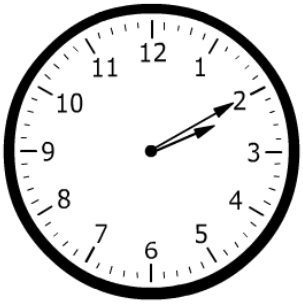 _____	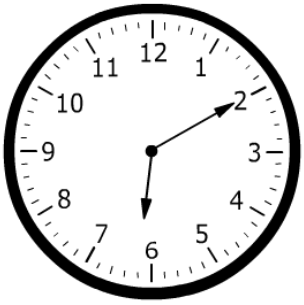 _____	_____ hours and _____ minutes
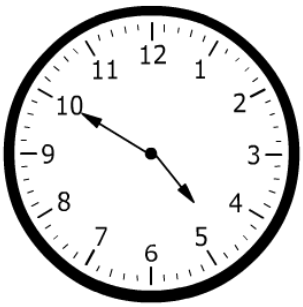 _____	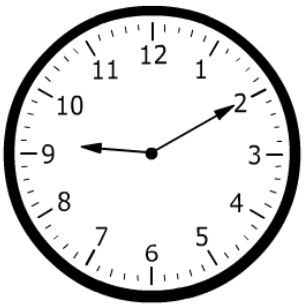 _____	_____ hour and _____ minutes
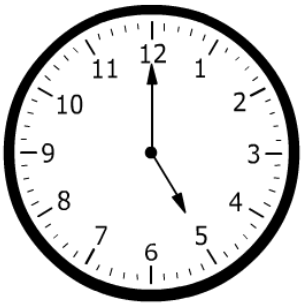 _____	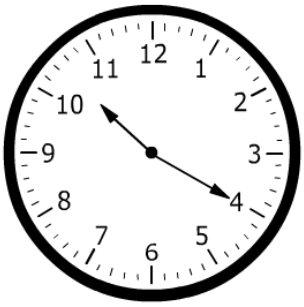 _____	_____ hours and _____ minutes
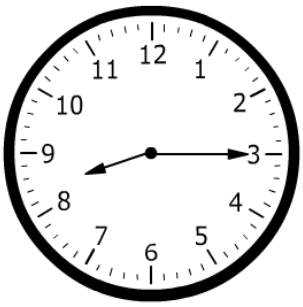 _____	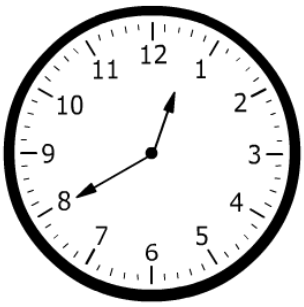 _____	_____ hours and _____ minutes