Name:_____ Date:_____

Minute Hand

Draw the minute hand for each clock. The first one is done for you.

1.

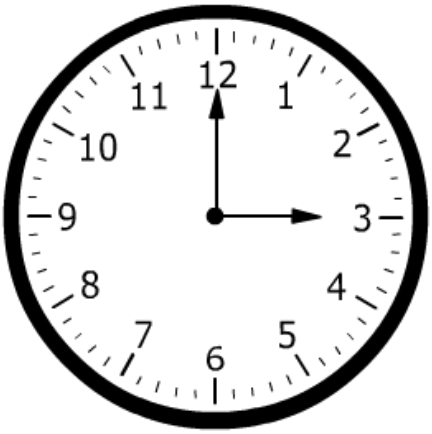

3:00

2.

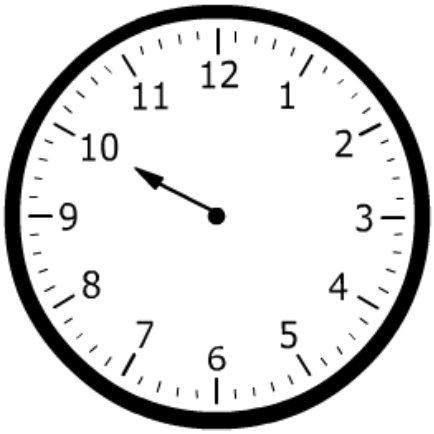

10:00

3.

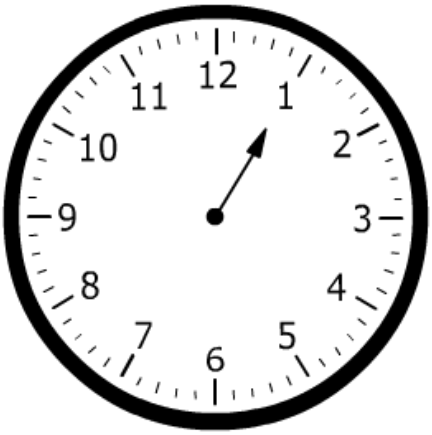

1:00

4.

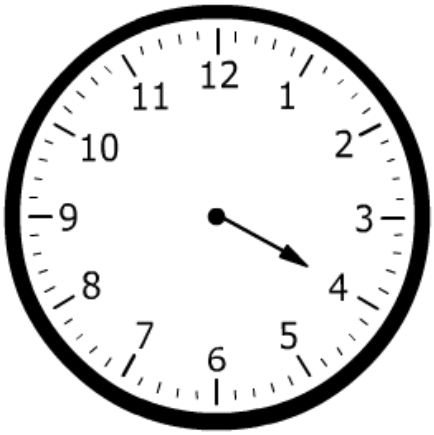

4:00

5.

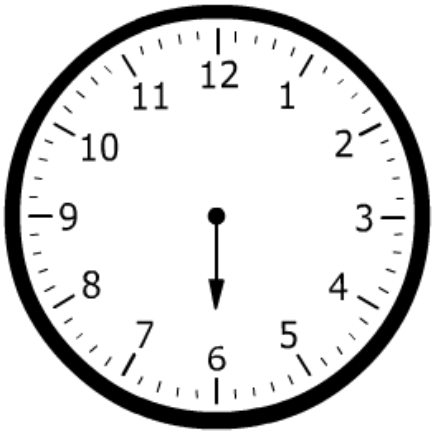

6:00

6.

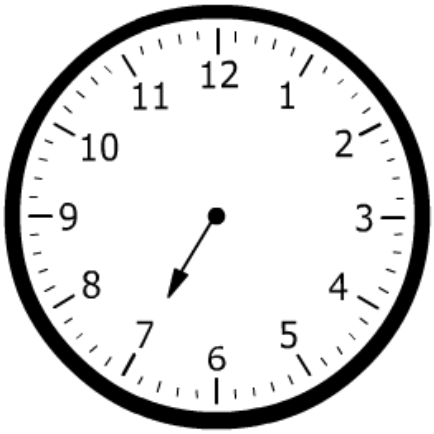

7:00

Name:_____ Date:_____

Minute Hand

Draw the minute hand for each clock. The first one is done for you.

1.

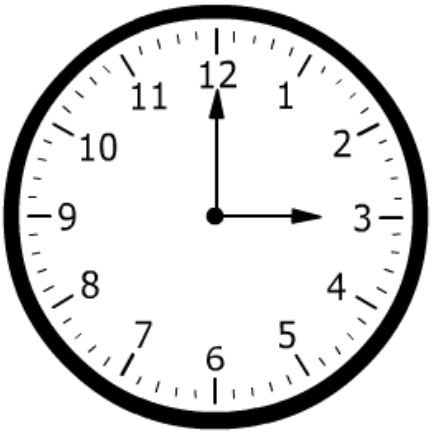

3:00

2.

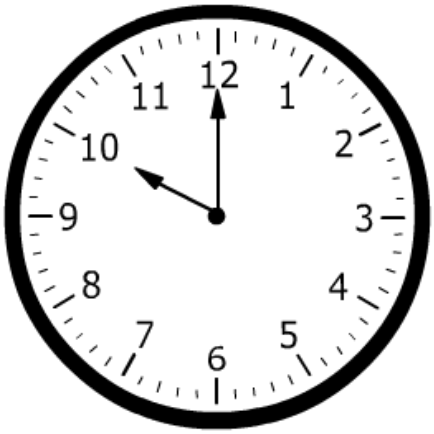

10:00

3.

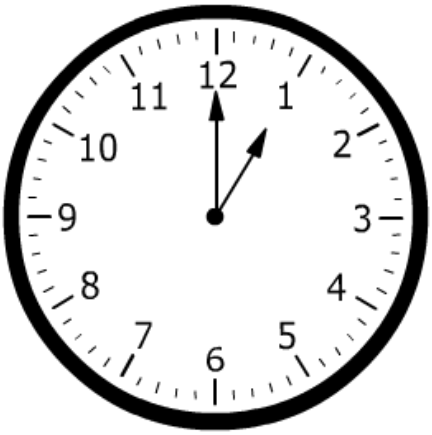

1:00

4.

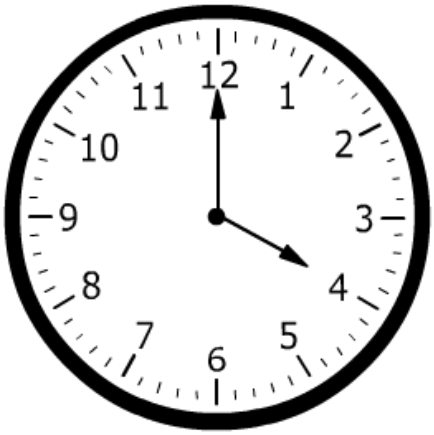

4:00

5.

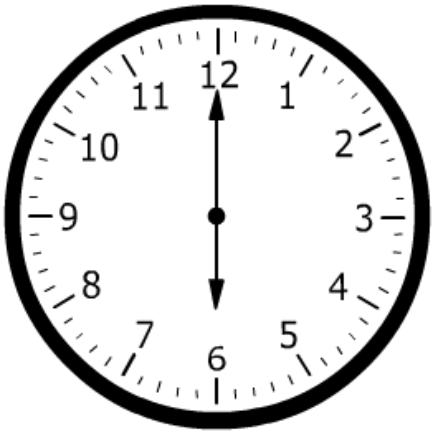

6:00

6.

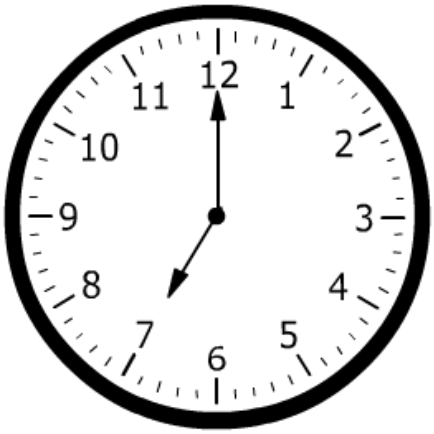

7:00