Name:_____ Date:_____

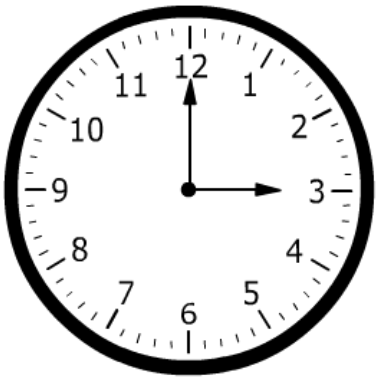

Write the time shown on each clock in two ways.

3:00

3 O' clock.

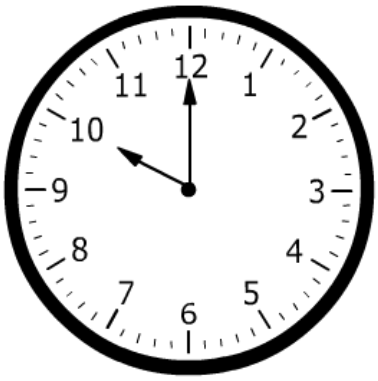

_____ O' clock.

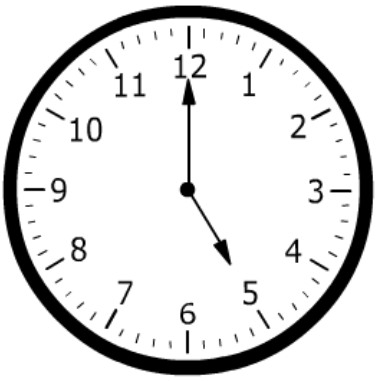

_____ O' clock.

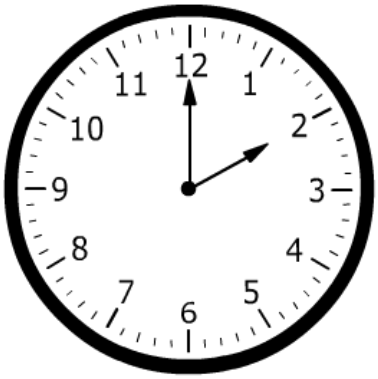

_____ O' clock.

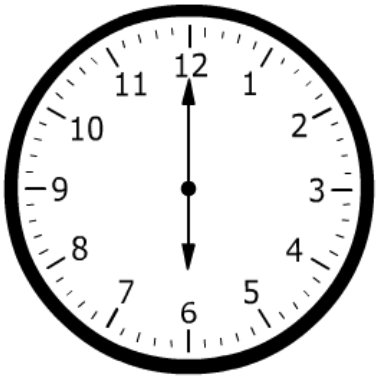

_____ O' clock.

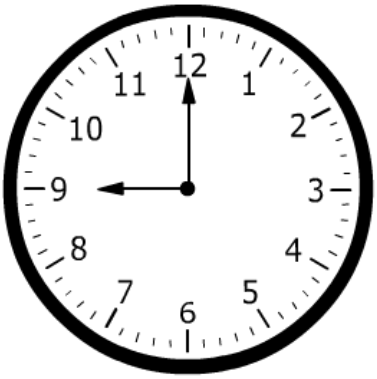

_____ O' clock.

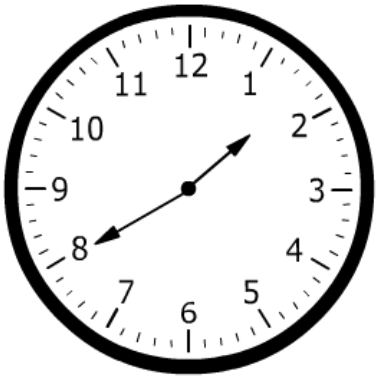

_____ O' clock.

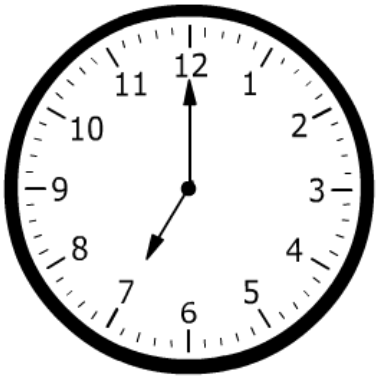

_____ O' clock.

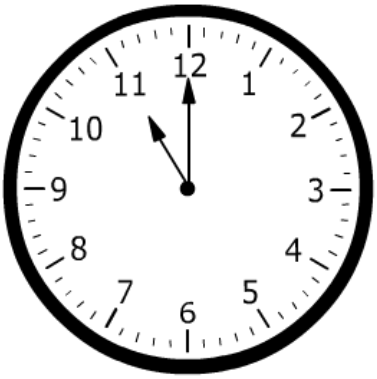

_____ O' clock.

Name:_____ Date:_____

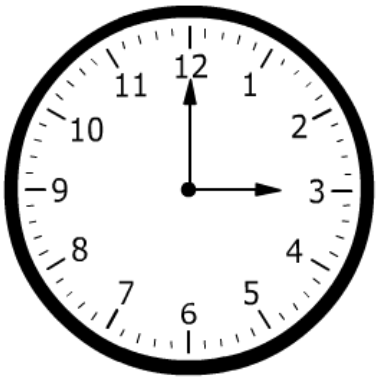

Write the time shown on each clock in two ways.

3:00

3 O' clock.

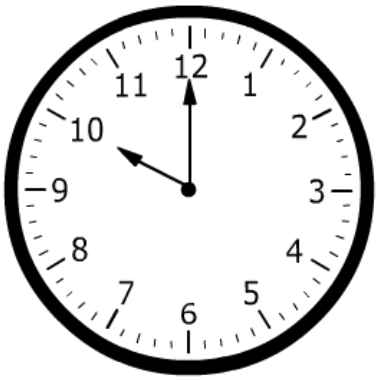

10:00

10 O' clock.

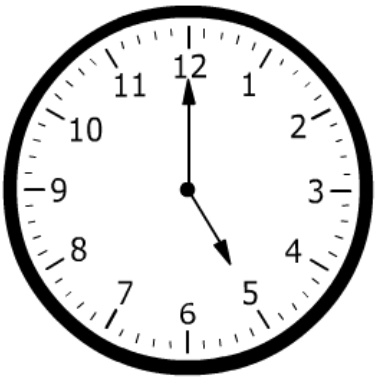

5:00

5 O' clock.

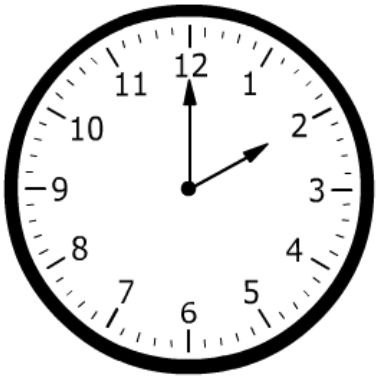

2:00

2 O' clock.

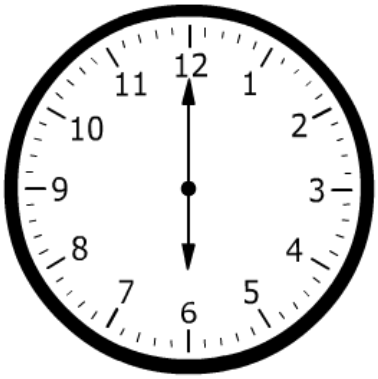

6:00

6 O' clock.

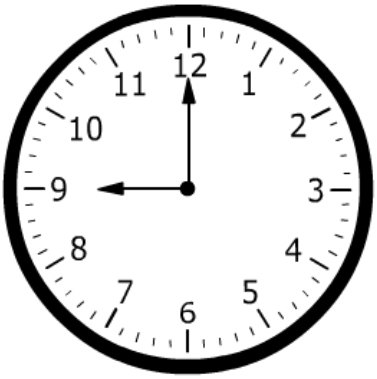

9:00

9 O' clock.

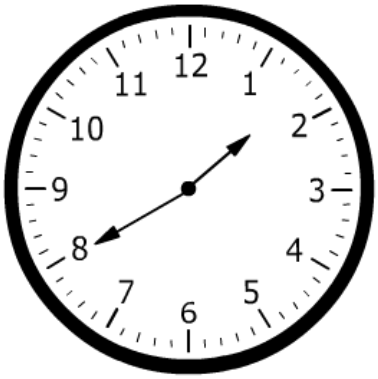

1:00

1 O' clock.

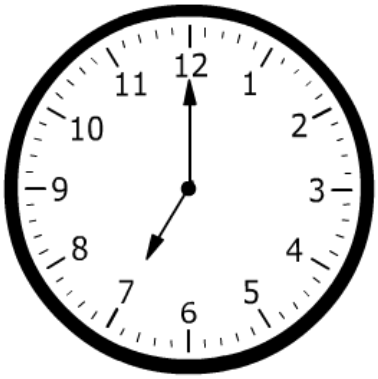

7:00

7 O' clock.

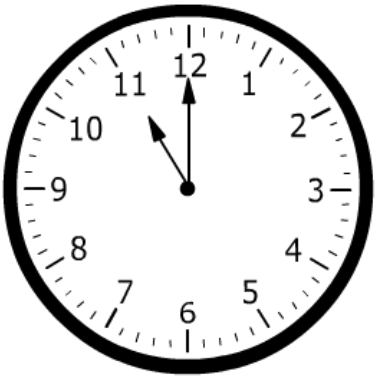

11:00

11 O' clock.